3-6 Green
Remote learning pack
Term 3 Week 6, 2021

Dear families,

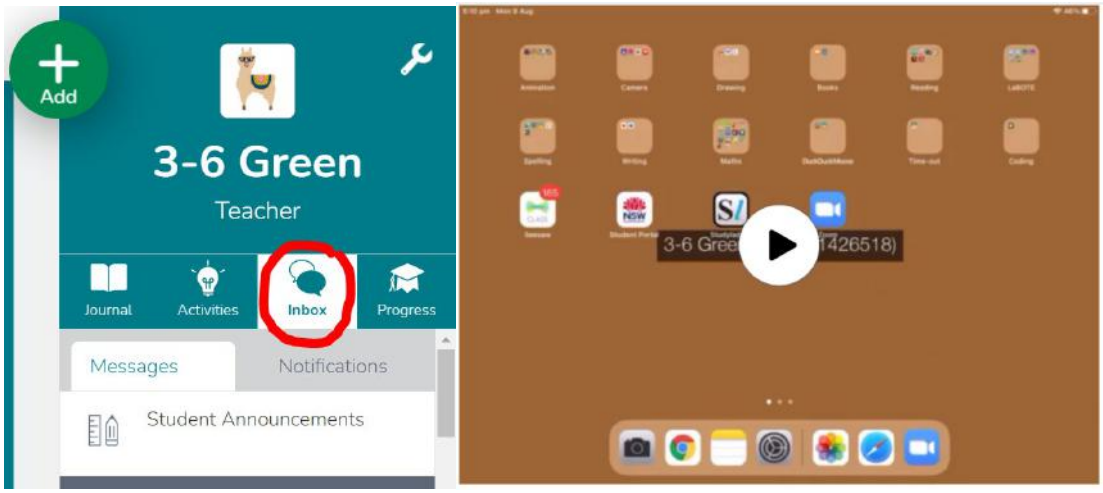

We will be engaging with our teachers and friends in 3–6 Green **once a week** via **Zoom**. The instructions on how to sign into the Zoom app on your child's school iPad have been sent to all students as a video on **Seesaw**. The video can be found in the inbox section of Seesaw.

Your child requires their Department of Education username and password to sign into Zoom. These were included in the week 2 work pack. It is a small laminated card with usernames including Wushka, Mathletics and Literacy Planet.

If you have misplaced your child's logins, please message me on Seesaw or email me on daniella.lamas1@det.nsw.edu.au and I will get back to you with the usernames and passwords.

Kind regards,

Miss Lamas

Our third Zoom meeting is scheduled on

Wednesday 18th August at **11:00am**

Theme: crazy hat

Meeting ID: 669 9284 4274

Passcode: 151856

Mrs Moon and I look forward to seeing you!

Badge Criteria-Remote Learning

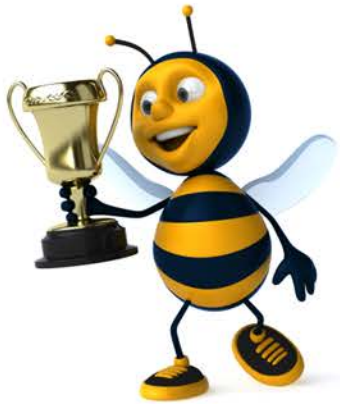

To achieve any badge

- Listen to others when they are speaking
- Be responsible for my belongings and for school property
- Behave in a manner that allows others to learn
- Make positive choices with all adults and all students in all settings
- Be safe in all settings

To achieve Bronze or Silver

- and 'Have a go' and attempt remote learning tasks daily

To achieve Gold

- and Demonstrate a high level of application to most remote learning tasks

REMOTE LEARNING

BADGE REFLECTION

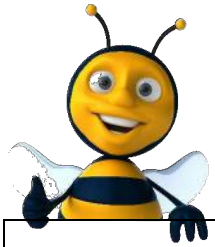

Badge Criteria	Week 4		Week 8	
	student	teacher	student	teacher
Listen to others when they are speaking.				
Be responsible for my own belongings and for school property.				
Behave in a manner that allows others to learn.				
Make positive choices with all adults and all students in all settings.				
Be safe in all settings.				
'Have a go' and attempt remote learning tasks daily. ***(if I am working towards achieving Bronze or Silver)***				
Demonstrate a high level of application to most remote learning tasks. ***(if I am working towards achieving Gold)***				

My PBL goal is to:

3-6 Green remote learning timetable – Term 3, Week 6

TERM 3 WEEK 6	Monday 16th August	Tuesday 17th August	Wednesday 18th August	Thursday 19th August	Friday 20th August
Morning routine 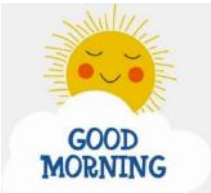 **Remember:** **Links to songs and videos are on the 3-6 Green remote learning page on the school website** **https://lethbridpk-p.schools.nsw.gov.au/**	Good morning 3-6 Green! **- Sing the songs:** * Good Morning Song for Kids * Phonics Song 2 **- What zone are you in today?** Are you in the green, blue, yellow or red zone? **- What is the date today?** Look at the calendar (go to the page with the **August** calendar). What is the day? ____ What is the date? ____ What is the month? ____ What is the year? ____ Say aloud: today is ___ (name of day), the ___ (date) of ___ (month) ___ (year). **- What is the weather today?** Is it sunny, cloudy, rainy, foggy, stormy, hot or cold? - **Sight words practise:** * Oxford Sight Words – Blue Words 51-60 * Oxford Sight Words – Navy Words 61-70	Good morning 3-6 Green! **- Sing the songs:** * Good Morning Song for Kids * Opposites Song **- What zone are you in today?** Are you in the green, blue, yellow or red zone? **- What is the date today?** Look at the calendar (go to the page with the **August** calendar). What is the day? ____ What is the date? ____ What is the month? ____ What is the year? ____ Say aloud: today is ___ (name of day), the ___ (date) of ___ (month) ___ (year). **- What is the weather today?** Is it sunny, cloudy, rainy, foggy, stormy, hot or cold? - **Sight words practise:** * Oxford Sight Words – Blue Words 51-60 * Oxford Sight Words – Navy Words 61-70	Good morning 3-6 Green! **- Sing the songs:** * Good Morning Song for Kids * Phonics Song 2 **- What zone are you in today?** Are you in the green, blue, yellow or red zone? **- What is the date today?** Look at the calendar (go to the page with the **August** calendar). What is the day? ____ What is the date? ____ What is the month? ____ What is the year? ____ Say aloud: today is ___ (name of day), the ___ (date) of ___ (month) ___ (year). **- What is the weather today?** Is it sunny, cloudy, rainy, foggy, stormy, hot or cold? - **Sight words practise:** * Oxford Sight Words – Blue Words 51-60 * Oxford Sight Words – Navy Words 61-70	Good morning 3-6 Green! **- Sing the songs:** * Good Morning Song for Kids * Opposites Song **- What zone are you in today?** Are you in the green, blue, yellow or red zone? **- What is the date today?** Look at the calendar (go to the page with the **August** calendar). What is the day? ____ What is the date? ____ What is the month? ____ What is the year? ____ Say aloud: today is ___ (name of day), the ___ (date) of ___ (month) ___ (year). **- What is the weather today?** Is it sunny, cloudy, rainy, foggy, stormy, hot or cold? - **Sight words practise:** * Oxford Sight Words – Blue Words 51-60 * Oxford Sight Words – Navy Words 61-70	Good morning 3-6 Green! **- Sing the songs:** * Good Morning Song for Kids * Phonics Song 2 **- What zone are you in today?** Are you in the green, blue, yellow or red zone? **- What is the date today?** Look at the calendar (go to the page with the **August** calendar). What is the day? ____ What is the date? ____ What is the month? ____ What is the year? ____ Say aloud: today is ___ (name of day), the ___ (date) of ___ (month) ___ (year). **- What is the weather today?** Is it sunny, cloudy, rainy, foggy, stormy, hot or cold? - **Sight words practise:** * Oxford Sight Words – Blue Words 51-60 * Oxford Sight Words – Navy Words 61-70
English – reading 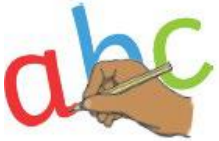	**Wushka:** Click the Wushka app on your iPad or sign into the Wushka website on your device. Go to **https://wushka.com.au** Choose and read **ONE (1)** of the books assigned to you. wushka	**EpicBooks:** Sign into the EpicBooks website on your device. Go to **www.getepic.com/students** The class code to sign in is **ric1039**. Read your choice of book for 10 minutes. epic!	**Wushka:** Sign into the Wushka website on your device or click the Wushka app on your iPad. Go to **https://wushka.com.au** Choose **ONE (1)** of the books allocated to you. wushka	**EpicBooks:** Sign into the EpicBooks website on your device. Go to **www.getepic.com/students** The class code to sign in is **ric1039**. Read your choice of book for 10 minutes. epic!	**Wushka:** Sign into the Wushka website on your device or click the Wushka app on your iPad. Go to **https://wushka.com.au** Choose **ONE (1)** of the books allocated to you. wushka

English – spelling	Spelling words:	Boggle:	Spelling words:	Boggle:	Spelling words:
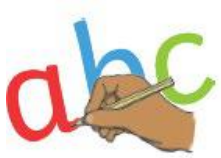	Go to the page called **spelling.** Find the **word sort** with your name on it. Find the **spelling list** with your name on it. Go to the **school website** and find your **word work video** from Mrs Moon: * Word work – Hunter * Word work – Sarah * Word work – April * Word work – Alex, Caitlynn, Stanley, Mia, Ben, Kaelum and Ethan * Word work – Jonathan, Shayleigh and Daniel * Word work – Chloe * Word work – TJ and Scott Listen to Mrs Moon read the words. Watch Mrs Moon cut up her words and sort them. **Your turn –** 1) Cut up your words 2) Say your words 3) Sort your words like Mrs Moon and take a photo for Seesaw	Go to the page called **BOGGLE – Tuesday.** How many words can you make? Write them. Take a and post it on Seesaw. C O T D T L E O U G U R A S R P	Get your **word sort** from your pack. Get your **spelling list**. Go to the **school website** and find your **word work video** from Mrs Moon: * Word work – Hunter * Word work – Sarah * Word work – April * Word work – Alex, Caitlynn, Stanley, Mia, Ben, Kaelum and Ethan * Word work – Jonathan, Shayleigh and Daniel * Word work – Chloe * Word work – TJ and Scott Listen to Mrs Moon read the words. Watch Mrs Moon cut up her words and sort them. **Your turn –** 1) Sort your words and take a photo 2) Write your words on Seesaw – Glow Spelling 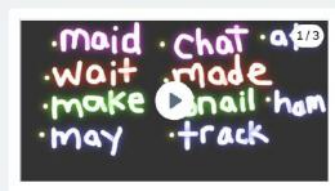 3) Read your words	Go to the page called **BOGGLE – Thursday.** How many words can you make? Write them. Take a and post it on Seesaw. T B F O L Y H I V E N N A O O T	Get your **word sort** from your pack. Get your **spelling list**. Go to the **school website** and find your **word work video** from Mrs Moon: * Word work – Hunter * Word work – Sarah * Word work – April * Word work – Alex, Caitlynn, Stanley, Mia, Ben, Kaelum and Ethan * Word work – Jonathan, Shayleigh and Daniel * Word work – Chloe * Word work – TJ and Scott Listen to Mrs Moon read the words. Watch Mrs Moon cut up her words and sort them. **Your turn –** 1) Sort your words and take a photo 2) Write your words on Seesaw – Rainbow Spelling 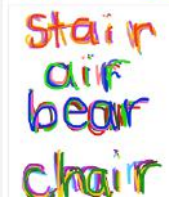 3) Read your words

English – handwriting 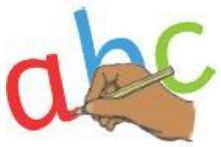	**Letters V and W:** Go to the **school website**. Find the video called **handwriting - letters V and W**. Watch Miss Lamas trace and write the letters. Go to the **V and W handwriting** page. Practise tracing and writing the letters. Then move onto the sentence and numbers. Remember to sit straight, keep your flat feet on the floor and take a break when your hand is feeling tired. Take a and post it on Seesaw. 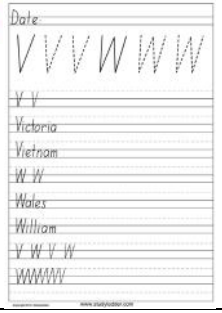	**Letters O and Q:** Go to the **school website**. Find the video called **handwriting – letters O and Q**. Watch Miss Lamas trace and write the letters. Go to the **O and Q handwriting** page. Practise tracing and writing the letters. Then move onto the words. Remember to sit straight, keep your flat feet on the floor and take a break when your hand is feeling tired. Take a and post it on Seesaw. 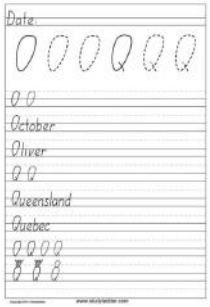	**Letters X and Y:** Go to the **school website**. Find the video called **handwriting – letters X and Y**. Watch Miss Lamas trace and write the letters. Go to the **X and Y handwriting** page. Practise tracing and writing the letters. Then move onto the words. Remember to sit straight, keep your flat feet on the floor and take a break when your hand is feeling tired. Take a and post it on Seesaw. 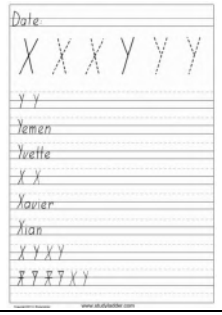	**Letters U and K:** Go to the **school website**. Find the video called **handwriting - letters U and K**. Watch Miss Lamas trace and write the letters. Go to the **U and K handwriting** page. Practise tracing and writing the letters. Then move onto the words. Remember to sit straight, keep your flat feet on the floor and take a break when your hand is feeling tired. Take a and post it on Seesaw. 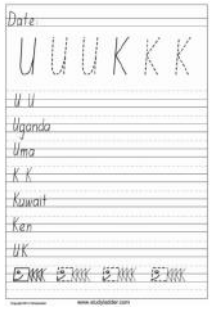	**Letters L and K:** Go to the **school website**. Find the video called **handwriting – letters L and K**. Watch Miss Lamas trace and write the letters. Go to the **L and K handwriting** page. Practise tracing and writing the letters. Then move onto the words. Remember to sit straight, keep your flat feet on the floor and take a break when your ha feeling tired. Take a and post it on Seesaw. 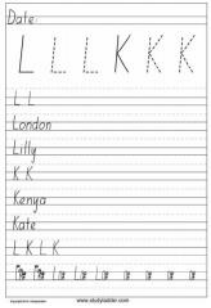
Brain break 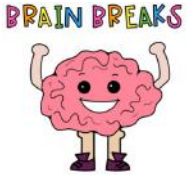	Go to the **school website**. Choose **TWO (2)** Go Noodle videos to get your heart pumping! GoNoodle	Go to the **school website**. Choose **TWO (2)** Go Noodle videos to get your heart pumping! GoNoodle	Go to the **school website**. Choose **TWO (2)** Go Noodle videos to get your heart pumping! GoNoodle	Go to the **school website**. Choose **TWO (2)** Go Noodle videos to get your heart pumping! GoNoodle	Go to the **school website**. Choose **TWO (2)** Go Noodle videos to get your heart pumping! GoNoodle
English – writing 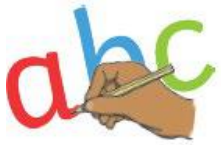	**Roll a silly sentence:** Go to the **school website**. Watch the video called **roll a silly sentence**. Watch how Mrs Moon builds her sentence.	**Independent writing:** Go to the **school website**. Watch the video called **how to use voice to text**.	**Roll a silly sentence:** Go to the **school website**. Watch the video called **roll a silly sentence**. Watch how Mrs Moon builds her sentence.	**Independent writing:** Go to the **school website**. Watch the video called **how to use voice to text**.	**Roll a silly sentence:** Go to the **school website**. Watch the video called **roll a silly sentence**. Watch how Mrs Moon builds her sentence.

	Go to the page called **Roll a Silly Sentence**. Roll the dice in your pack and use the numbers to help you build your sentence. Write 5 sentences on the lined paper. E.g. I rolled the numbers 1, 6, 6 and 3. My sentence is: The snake drank a milkshake in the rain yesterday. Take a and post it on Seesaw. 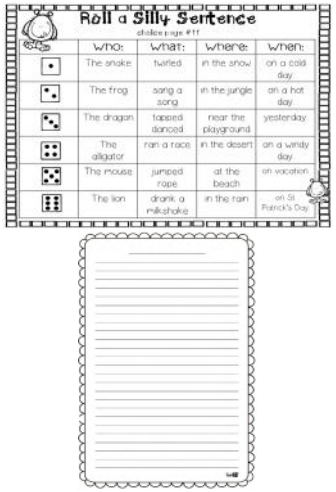 Roll a Silly Sentence shake a page #11 who: what: where: when: The snake twirled in the snow on a cold day The frog sang a song in the jungle on a hot day The dragon tapped danced near the playground yesterday The alligator ran a race in the desert on a windy day The mouse jumped rope at the beach on vacation The lion drank a milkshake in the rain on St Patrick's Day	1) Use **voice to text** on your iPad to record your sentence. 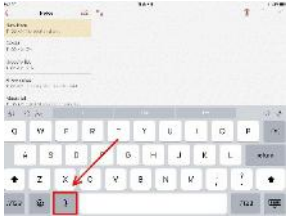 2) Copy your sentence and write it on the lined paper. 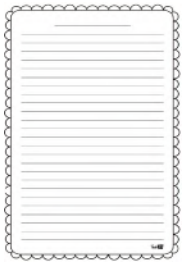 Hunter, Sarah, April, Alex: **What is your favourite movie? Why?** Record and write **2 sentences.** Chloe, Stanley, Mia, Ethan, Ben, Kaelum, Shayleigh, Scott and Caitlynn: **What is your favourite movie? Why?** Record and write **3 sentences.** TJ, Jonathan and Daniel: **What is your favourite movie? Describe it.** Record and write **4 sentences.** Use joining words like 'and' and 'because'. Go to the **school website**. Watch the video called **self-assessing my writing**. Check your work just like Miss	Go to the page called **Roll a Silly Sentence**. Roll the dice in your pack and use the numbers to help you build your sentence. Write 5 sentences on the lined paper. E.g. I rolled the numbers 1, 6, 6 and 3. My sentence is: The snake drank a milkshake in the rain yesterday. Take a and post it on Seesaw. 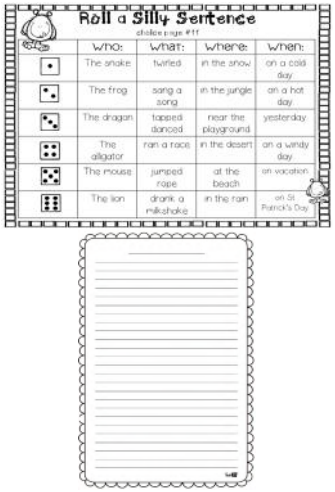 Roll a Silly Sentence shake a page #11 who: what: where: when: The snake twirled in the snow on a cold day The frog sang a song in the jungle on a hot day The dragon tapped danced near the playground yesterday The alligator ran a race in the desert on a windy day The mouse jumped rope at the beach on vacation The lion drank a milkshake in the rain on St Patrick's Day	1) Go to the page called **writing – Thursday**. 2) Look at the picture. What can you see? What is happening? Think about who, what, when and where to describe the picture. 3) Use **voice to text** on your iPad to record your sentence. 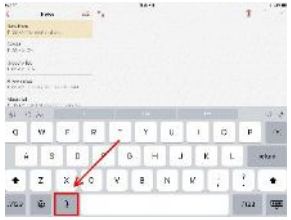 4) Copy your sentence and write it on the lines. 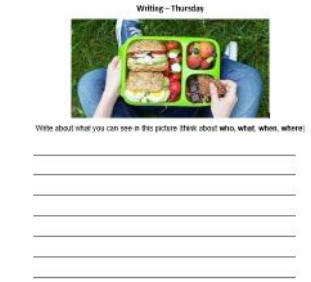 Writing – Thursday Write about what you can see in this picture think about who, what, when, where: Hunter, Sarah, April, Alex: Record and write **2 sentences.** Chloe, Stanley, Mia, Ethan, Ben, Kaelum, Shayleigh, Scott and Caitlynn: Record and write **3 sentences.** TJ, Jonathan and Daniel: Record and write **4 sentences.** Go to the **school website**. Watch the video called **self-assessing my writing**. Check your work just like Miss	Go to the page called **Roll a Silly Sentence**. Roll the dice in your pack and use the numbers to help you build your sentence. Write 5 sentences on the lined paper. E.g. I rolled the numbers 1, 6, 6 and 3. My sentence is: The snake drank a milkshake in the rain yesterday. Take a and post it on Seesaw. 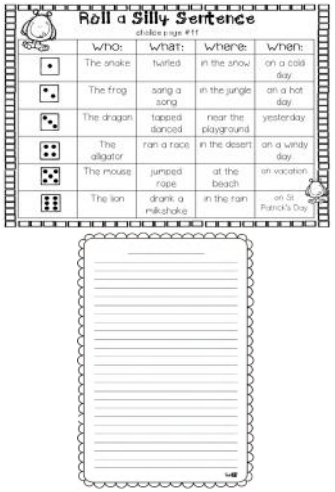 Roll a Silly Sentence shake a page #11 who: what: where: when: The snake twirled in the snow on a cold day The frog sang a song in the jungle on a hot day The dragon tapped danced near the playground yesterday The alligator ran a race in the desert on a windy day The mouse jumped rope at the beach on vacation The lion drank a milkshake in the rain on St Patrick's Day

		Lamas. Do you have a capital letter, finger space and full stop? Take a and post it on Seesaw.		Lamas. Do you have a capital letter, finger space and full stop? Take a and post it on Seesaw.	
English – sight words 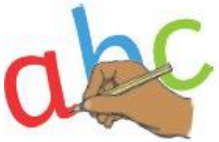	**Sight words:** Go to the page called **sight words.** Find your **sight word list**. Go to the **school website** and find your **sight words video** from Mrs Moon. Listen to Mrs Moon reading the words and say them with her. Listen to Mrs Moon saying her word in a sentence. **Build it, write it, say it** 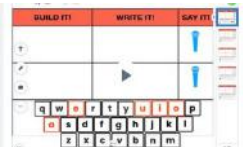 1) Build your words with the letters 2) Write your words 3) Read your words	**Online sight word game:** Click on your **sight word game** link in Seesaw. Hunter, Sarah, April, Chloe, Stanley, Mia, Ethan, Ben, Caitlynn, Kaelum and Shayleigh: **Balloon pop** 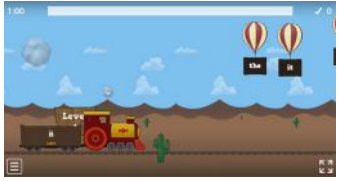 Scott, Alex, TJ, Jonathan and Daniel: **Memory** 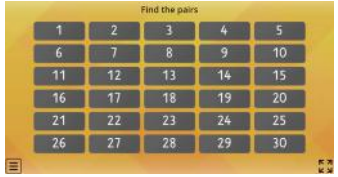	**Sight words:** Go to the page called **sight words.** Find your **sight word list**. Go to the **school website** and find your **sight words video** from Mrs Moon. Listen to Mrs Moon reading the words and say them with her. Listen to Mrs Moon saying her word in a sentence. **Sight words** 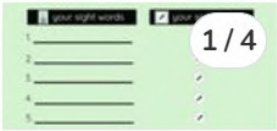 1) Write your words on Seesaw 2) Read your words 3) Ask an adult to help you write your words in a sentence 4) Read your sentences	**Online sight word game:** Click on your **sight word game** link in Seesaw. Hunter, Sarah, April, Chloe, Stanley, Mia, Ethan, Ben, Caitlynn. Kaelum and Shayleigh: **Memory Match** 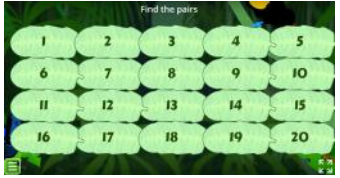 Scott, Alex, TJ, Jonathan and Daniel: **Missing word** 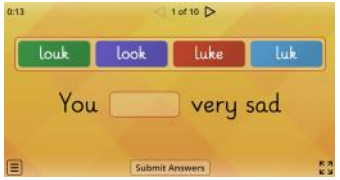	**Sight words:** Go to the page called **sight words.** Find your **sight word list**. Go to the **school website** and find your **sight words video** from Mrs Moon. Listen to Mrs Moon reading the words and say them with her. Listen to Mrs Moon saying her word in a sentence. **Read it, build it, write it** 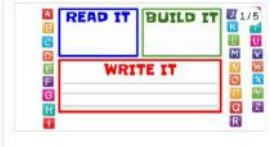 1) Build your words with the letters 2) Write your words 3) Read your words
Crunch and Sip 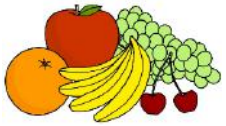	Eat fruit or vegetables. Drink a cup of water. Go to Seesaw and find your BTN activity. Listen to the news story.	Eat fruit or vegetables. Drink a cup of water. Listen to Mrs Moon read a story on Seesaw.	Eat fruit or vegetables. Drink a cup of water. Go to Seesaw and find your BTN activity. Listen to the news story.	Eat fruit or vegetables. Drink a cup of water. Listen to Mrs Moon read a story on Seesaw.	Eat fruit or vegetables. Drink a cup of water. Go to Seesaw and find your BTN activity. Listen to the news story.

Mathematics - number					
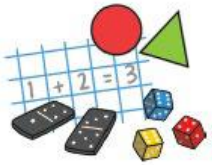	Go to the **school website**. Choose **ONE (1) Numberock video** to sing along to: **Number lines song** or **Symmetry song** 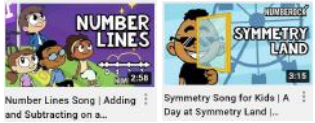 Go to the **school website**. Watch the video called **around the world**. Watch Miss Lamas use the dots on her dice to count on. Grab your **two dice** from your pack. Roll the dice. Count on from the face with the most amount of dots. How many dots are there altogether? E.g. I rolled 6 dots and 4 dots. I hold up 4 fingers and count on from 6... 7, 8, 9, 10. I have 10 dots altogether. Practise adding on your own or play with someone to practise adding with speed.	**Number warm up:** Log onto **Mathletics** and play Live Mathletics. Practise your friends of ten by racing other people. **Play for 10 minutes.** 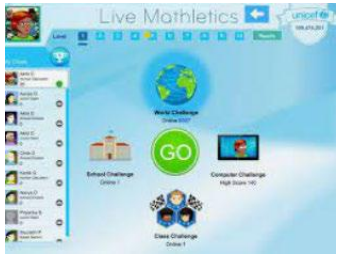 **Whole number:** Hunter, April, Mia, Ethan, Shayleigh, Caitlynn, Sarah, Alex, Stanley: Go to the worksheet called **teen numbers match up.** Match the numbers, base 10 and ten frames. Colour them the same colour. 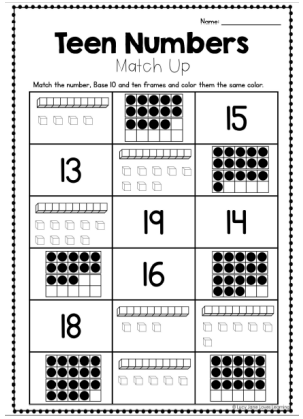 Take a and post it on Seesaw.	Go to the **school website**. Choose **ONE (1) Numberock video** to sing along to: **Multiples of 6 song** or **Number lines song** 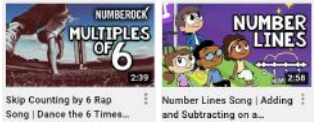 Go to the **school website**. Watch the video called **rolling the smallest number**. Watch Miss Lamas play the game before you play with someone. Grab your **two dice** from your pack. Choose someone to play with. Roll the dice and arrange the numbers to make the smallest number possible. Record your number on the paper called **rolling the smallest number game**. It is your partner's turn now. Who made the smallest number? Circle it. That player gets a point. 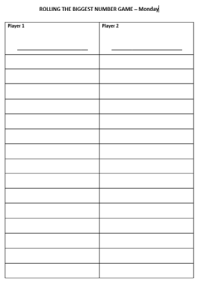 Take a and post it on Seesaw.	**Number warm up:** Log onto **Mathletics** and play Live Mathletics. Practise your friends of ten by racing other people. **Play for 10 minutes.** 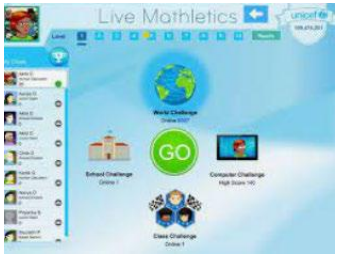 **Whole number:** Hunter, April, Mia, Ethan, Shayleigh, Caitlynn, Sarah, Alex, Stanley: Go to the worksheet called **numbers to 50 – numbers and words.** Play with someone and match the numbers to the words. 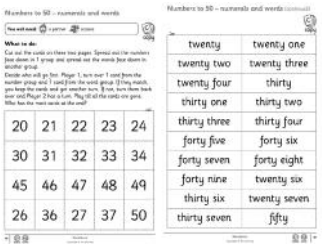 Take a and post it on Seesaw.	Go to the **school website**. Choose **ONE (1) Numberock video** to sing along to: **Symmetry song** or **Multiples of 6 song** 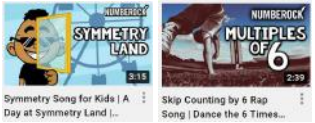 Go to the **school website**. Watch the video called **rolling the biggest number**. Watch Miss Lamas play the game before you play with someone. Grab your **two dice** from your pack. Choose someone to play with. Roll the dice and arrange the numbers to make the smallest number possible. Record your number on the paper called **rolling the biggest number game**. It is your partner's turn now. Who made the smallest number? Circle it. That player gets a point. 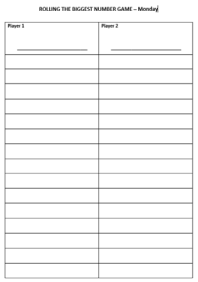 Take a and post it on Seesaw.

		Whole number: Daniel, Chloe, Ben, Kaelum, Scott, TJ, Jonathan: Go to the worksheet called **compare numbers (1000).** Write the numbers in numerical form to match its written form. 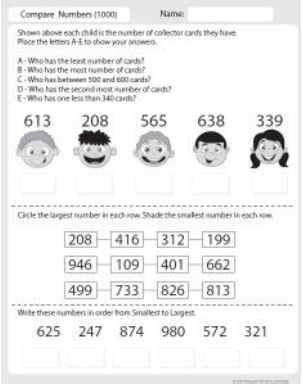 Compare Numbers (1000) Name: Shown above each child is the number of collector cards they have. Place the letters A-E to show your answers. A - Who has the least number of cards? B - Who has the most number of cards? C - Who has between 500 and 600 cards? D - Who has the second most number of cards? E - Who has one less than 340 cards? 613 208 565 638 339 Circle the largest number in each row. Shade the smallest number in each row. 208 416 312 199 946 109 401 662 499 733 826 813 Write these numbers in order from Smallest to Largest. 625 247 874 980 572 321 Take a and post it on Seesaw.		**Whole number:** Daniel, Chloe, Ben, Kaelum, Scott, TJ, Jonathan: Go to the worksheet called **looking at whole numbers – ordering numbers.** Practise ordering your numbers. 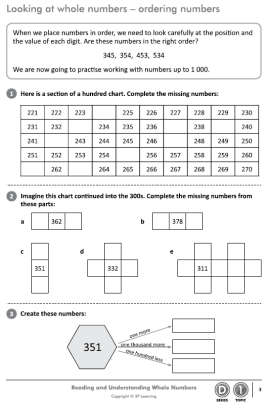 Looking at whole numbers – ordering numbers When we place numbers in order, we need to look carefully at the position and the value of each digit. Are these numbers in the right order? 345, 354, 453, 534 We are now going to practise working with numbers up to 1 000. 1 Here is a section of a hundred chart. Complete the missing numbers: 221 222 223 225 226 227 228 229 230 231 232 234 235 236 238 240 241 243 244 245 246 248 249 250 251 252 253 254 256 257 258 259 260 262 264 265 266 267 268 269 270 2 Imagine this chart continued into the 300s. Complete the missing numbers from these parts: a 362 b 378 c 351 d 332 e 311 3 Create these numbers: 351 one more one thousand more one hundred less Reading and Understanding Whole Numbers Copyright © JP Learning Take a and post it on Seesaw.	
Brain break 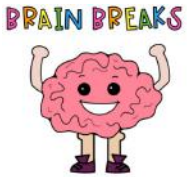 	Go to the **school website**. Choose **TWO (2)** Go Noodle videos to get your heart pumping! GoNoodle	Go to the **school website**. Choose **TWO (2)** Go Noodle videos to get your heart pumping! GoNoodle	Go to the **school website**. Choose **TWO (2)** Go Noodle videos to get your heart pumping! GoNoodle	Go to the **school website**. Choose **TWO (2)** Go Noodle videos to get your heart pumping! GoNoodle	Go to the **school website**. Choose **TWO (2)** Go Noodle videos to get your heart pumping! GoNoodle
Mathematics – Measurement 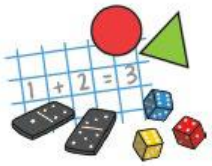 	**Length:** **Object hunt – bigger than 30cm:** Go on a hunt around your house and search for objects that are **bigger than 30cm**. These objects need to be bigger than your ruler.	**Position:** Go to the **school website.** Watch the video called **making my own map**. Watch Miss Lamas draw a map of her house with a ruler. Listen to Miss Lamas explain	**Length:** Go to the **school website.** Watch the video called **centimetres**. Watch Miss Lamas explain what a centimetre is and how	**Position:** Go to the page called **build a town.** Build your own town for other people to live in. Be creative! Complete the worksheets.	**Length:** **Object hunt – smaller than 30cm:** Go on a hunt around your house and search for objects that are **smaller than 30cm**. These objects need to be smaller than your ruler.

	Check that the object is bigger by placing it next to the ruler. Find 7 objects that are bigger than 30cm. Take and post them on Seesaw.	the direction she takes to travel from her bedroom to the kitchen. **Map making:** Go to the page called **map of my house.** 1) Draw a map of your house 2) Label each room 3) Take a and post your map on 4) Using the microphone on Seesaw, tell Miss Lamas the direction you need to travel to go from your bedroom to your kitchen	she uses a ruler to measure objects. Hunter, April, Mia, Ethan, Shayleigh, Caitlynn, Sarah, Alex, Ben, Kaelum, Stanley: Go to the page called **balloon.** Measure the lines with a ruler and record them. Complete the worksheet. 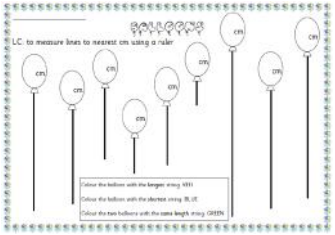 Take a and post it on Seesaw. Daniel, Chloe, Scott, TJ, Jonathan: Go to the page called **line segment – ruler.** Complete the worksheet. Go to the page called **measuring bars.** Complete the worksheet. 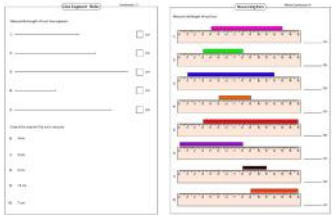 Take a and post it on Seesaw.	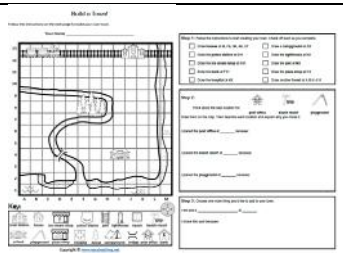 Take a and post it on Seesaw.	Check that the object is smaller by placing it next to the ruler. Find 7 objects that are smaller than 30cm. Take and post them on Seesaw.

Geography with Ms Dalton 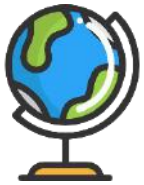	N/A	N/A	Go to the page called **lesson 2: animal habitats.** Go to the **school website**. Watch Ms Dalton's video. Click on the links on Seesaw to help you with your internet research. 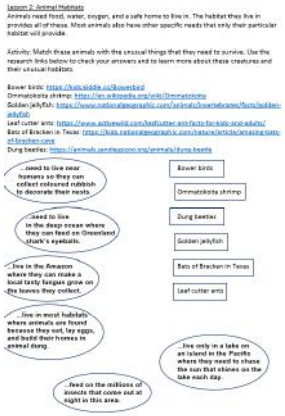 Complete the worksheet. Take a and post it on Seesaw.	N/A	N/A
Mindfulness 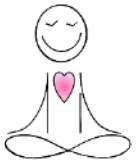	**Extras**: colouring in activities and dot-to-dot activities. Attached to back of your work pack are calm, mindfulness activities you may wish to do as a break or once you have finished your work. These are an option. 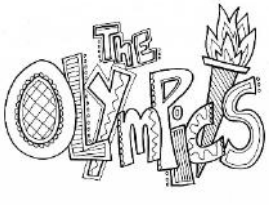 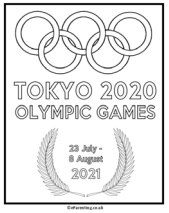 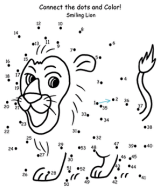 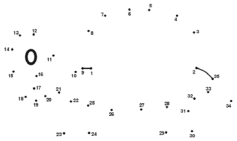				

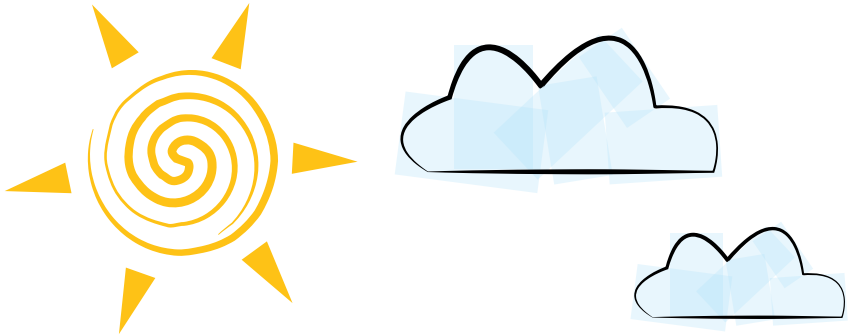

August

2021

SUNDAY	MONDAY	TUESDAY	WEDNESDAY	THURSDAY	FRIDAY	SATURDAY
1 Weekend	2 Hunter's birthday	3	4	5	6	7 Weekend
8 Weekend	9	10	11	12	13	14 Weekend
15 Weekend	16	17	18	19	20	21 Weekend
22 Weekend	23	24	25	26	27 Miss Lamas' birthday	28 Weekend
29 Weekend	30	31	1	2	3	4

iMOM | © 2021 by Family First. All Rights Reserved.

Spelling - Hunter

SORT 6 *AT* Word Families

cat	mat	hat
rat	bat	fat
sat	pat	bat
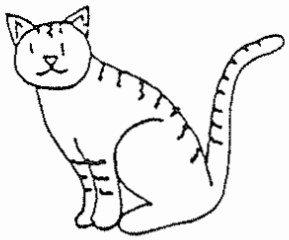	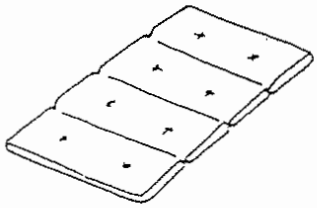	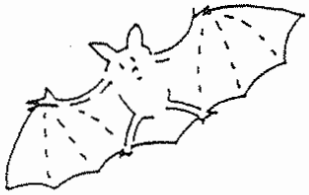
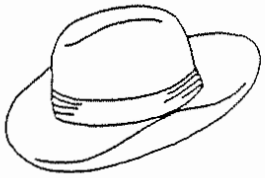	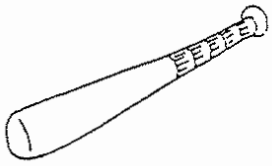	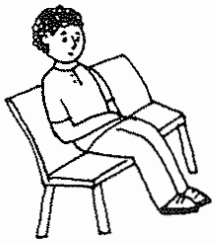
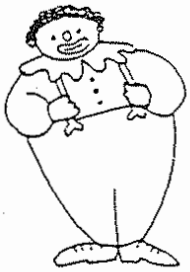	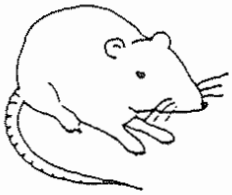	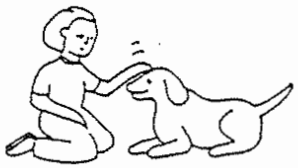

Words Their Way: Word Sorts for Letter Name-Alphabetic Spellers ©2004 by Prentice Hall, Inc.

Spelling - Sarah

SORT 11 *UG, UT* and *UN* Word Families

run	cut	mug	jug
tug	sun	hut	rug
nut	bun	shut	bug
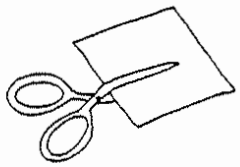	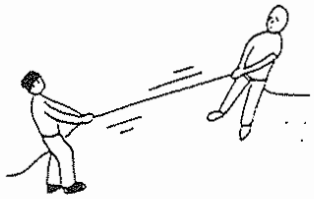	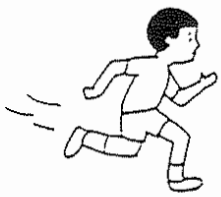	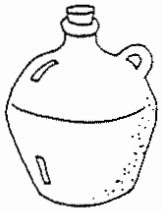
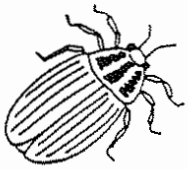	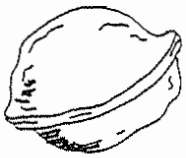	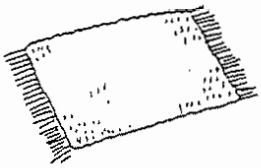	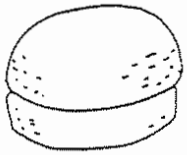
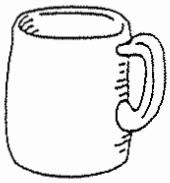	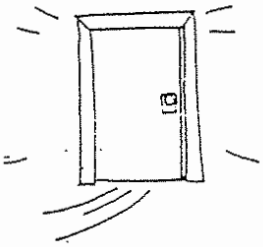	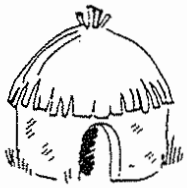	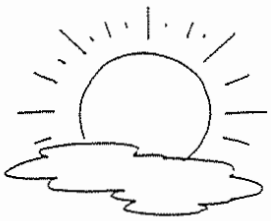

Words Their Way: Word Sorts for Letter Name-Alphabetic Spellers ©2004 by Prentice Hall, Inc.

Spelling - April

SORT 12 *IG, IP,* and *ILL* Word Families

pig	pill	wig
lip	mill	hill
dig	zip	rip
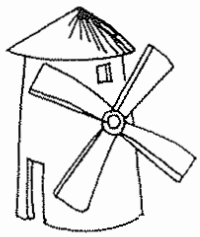	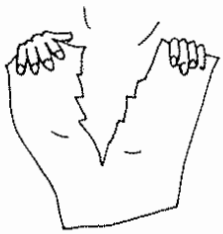	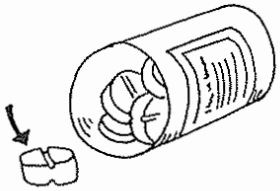
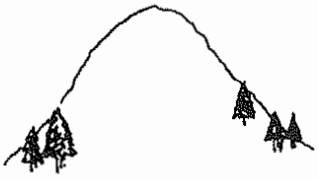	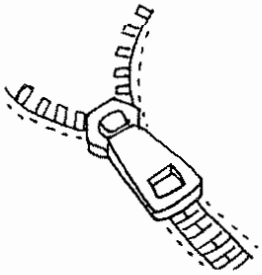	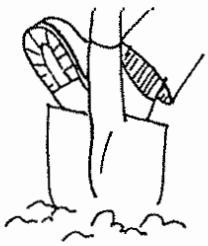
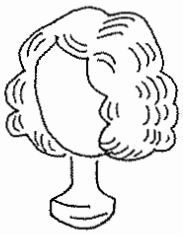	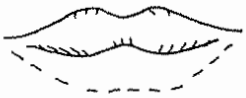	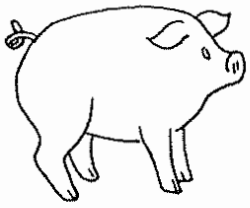

Words Their Way: Word Sorts for Letter Name-Alphabetic Spellers ©2004 by Prentice Hall, Inc.

Spelling - Alex, Caitlynn, Stanley, Mia, Ben, Kaelum, Ethan

SORT 15 *H, SH,* and *CH* Digraphs

h	sh	ch

Words Their Way: Word Sorts for Letter Name-Alphabetic Spellers ©2004 by Prentice Hall, Inc.

Spelling - Jonathan, Shayleigh and Daniel

SORT 18 *S, T,* and *ST* Blend

s	t	st

Words Their Way: Word Sorts for Letter Name-Alphabetic Spellers ©2004 by Prentice Hall, Inc.

Spelling - Chloe

SORT 20 *SC, SN,* and *SW* Blends

sc	sn	sw

Words Their Way: Word Sorts for Letter Name-Alphabetic Spellers ©2004 by Prentice Hall, Inc.

Spelling - TJ and Scott

SORT 25 *PR, TR,* and *DR* Blends

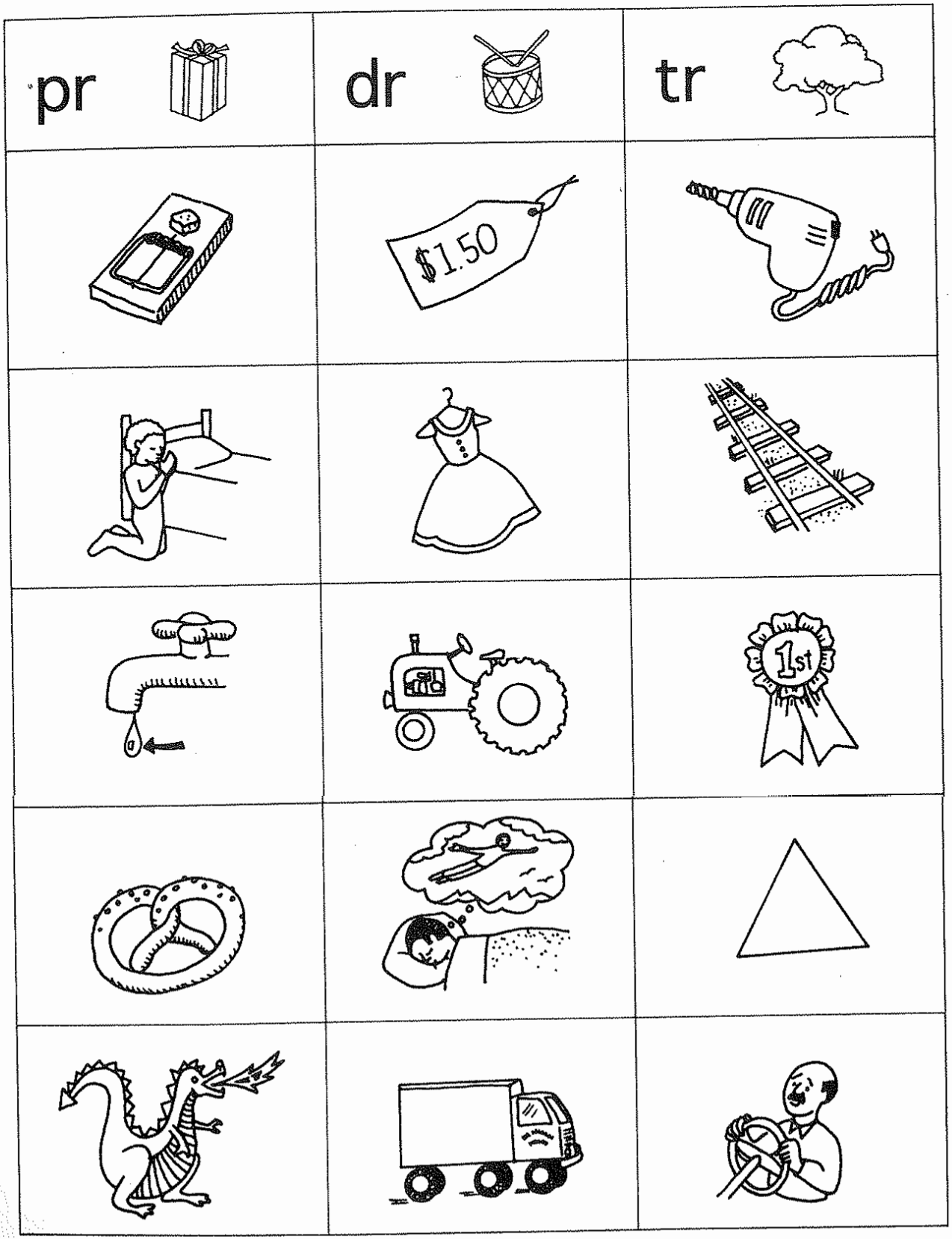

Words Their Way: Word Sorts for Letter Name-Alphabetic Spellers ©2004 by Prentice Hall, Inc.

Spelling list – Hunter

at
Cat
Mat
Hat
Rat
Bat
Fat
Sat
Pat
Bat

Spelling list – Sarah

ut	ug	Un
Cut	Mug	Run
Hut	Jug	Sun
Nut	Tug	Bun
Shut	Rug	
	Bug	

Spelling list – April

ip	ig	ill
Lip	Pig	Pill
Zip	Wig	Mill
Rip	Dig	Hill

Spelling list – Alex, Caitlynn, Stanley, Mia, Ben, Kaeulm, Ethan

h	sh	ch
Hat	Shed	Cheese
Hose	Shop	Chain
Ham	Sheep	Chop
House	Shave	Chest
	Shower	Chimney
		Cherry

Spelling list – Jonathan, Shayleigh, Daniel

s	t	st
Six	Tie	Stem
Sink	Tyre	Stop
Scissors	Top	Stump
		Star
		Stamp
		Stick
		Sting
		Stir
		Stool

Spelling list – Chloe

sc	sn	sw
School	Snake	Swan
Scout	Snap	Switch
Scarecrow	Snowman	Sweet
Scarf	Snow	Sweep
Score		Swim
Scale		

Spelling list – TJ, Scott

pr	dr	tr
Price	Drill	Trap
Pray	Dress	Tracks
Prize	Drip	Tractor
Pretzel	Dream	Triangle
	Dragon	Truck
	Drive	

BOGGLE – Tuesday

C	O	T	D
T	L	E	O
U	G	U	R
A	S	R	P

_____ _____ _____

_____ _____ _____

_____ _____ _____

_____ _____ _____

_____ _____ _____

_____ _____ _____

_____ _____ _____

_____ _____ _____

BOGGLE – Thursday

T	B	F	O
L	Y	H	I
V	E	N	N
A	O	O	T

_____ _____ _____

_____ _____ _____

_____ _____ _____

_____ _____ _____

_____ _____ _____

_____ _____ _____

_____ _____ _____

_____ _____ _____

Date:

V v v W w w

V v

Victoria

Vietnam

W w

Wales

William

V W v w

WWWWW

Copyright 2013 © Studyladder

Date:

O O O Q Q Q

O O

October

Oliver

Q Q

Queensland

Quebec

O Q O Q

Q Q Q

Copyright 2013 © Studyladder

Date:

X x x Y y y

y y

Yemen

Yvette

X x

Xavier

Xian

X Y x y

X Y x y x y

Copyright 2013 © Studyladder

Date:

U u u K K K

U u

Uganda

Uma

K K

Kuwait

Ken

UK

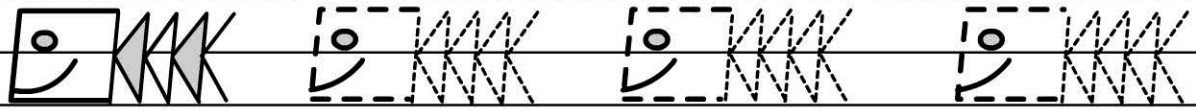

Copyright 2013 © Studyladder

Date:

L L L K K K

L L

London

Lilly

K K

Kenya

Kate

L K L K

Copyright 2013 © Studyladder

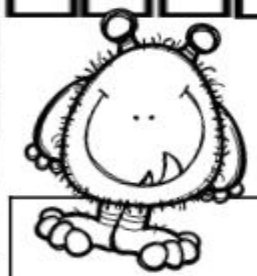

Roll a Silly Sentence

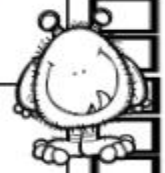

choice page #11

	Who:	What:	Where:	When:
⚀	The snake	twirled	in the snow	on a cold day.
⚁	The frog	sang a song	in the jungle	on a hot day.
⚂	The dragon	tapped danced	near the playground	yesterday.
⚃	The alligator	ran a race	in the desert	on a windy day.
⚄	The mouse	jumped rope	at the beach	on vacation.
⚅	The lion	drank a milkshake	in the rain	on St. Patrick's Day.

Teach THIS

Teach THIS

Writing – Thursday

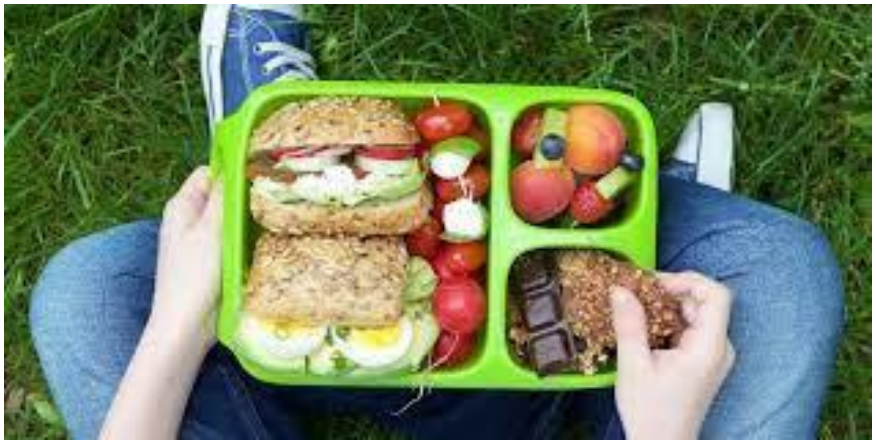

Write about what you can see in this picture (think about **who, what**, **when**, **where**)

_____

_____

_____

_____

_____

_____

_____

_____

_____

_____

_____

Sight Words

Daniel - sight words
Week 6 and 7

places
connection
statistics
immigrant
nation

Shayleigh - sight words
Week 6 and 7

played
found
down
were
ran

Ethan - sight words
Week 6 and 7

of
on
that
got
were

April - sight words
Week 6 and 7

out
have
then
with
for

Kaelum - sight words
Week 6 and 7

back
going
because
out
said

Hunter - sight words
Week 6 and 7

there
and
he
she
is

Mia - sight words
Week 6 and 7

out
are
for
time
back

Chloe - sight words
Week 6 and 7

that
found
know
said
shouted

Ben - sight words
Week 6 and 7

do
ran
from
can
played

Stanley - sight words
Week 6 and 7

went
with
because
all
are

Scott - sight words
Week 6 and 7

found
really
know
other
lived

Sarah - sight words
Week 6 and 7

were
for
day
with
me

TJ - sight words
Week 6 and 7

felt
cousin
excited
arrived
happily

Caitlynn - sight words
Week 6 and 7

didn't
if
found
I'm
started

Jonathan - sight words
Week 6 and 7

island
mountain
Torres Strait
subtract
sum

Alex - sight words
Week 6 and 7

I'm
it's
later
don't
ok

Name: _____

Teen Numbers

Match Up

Match the number, Base 10 and ten frames and color them the same color.

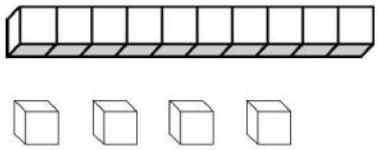	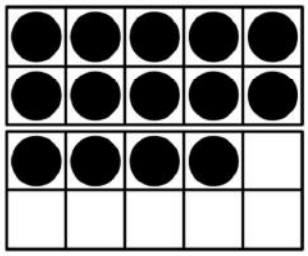	15
13	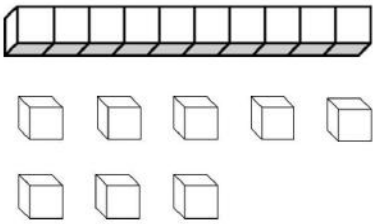	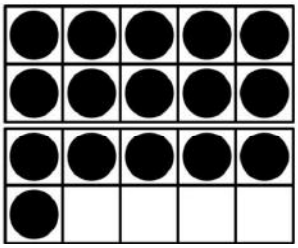
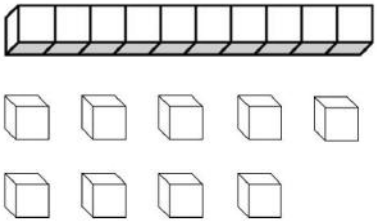	19	14
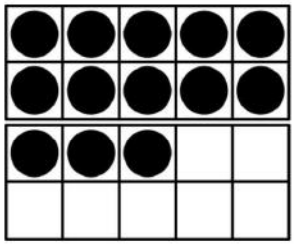	16	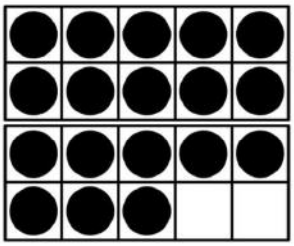
18	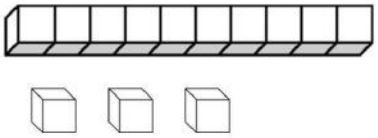	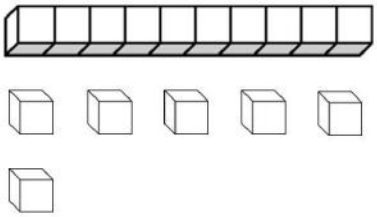
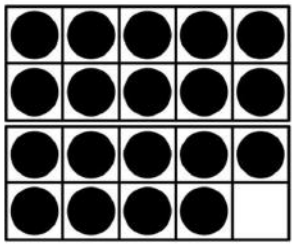	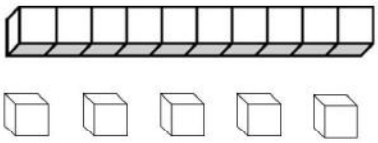	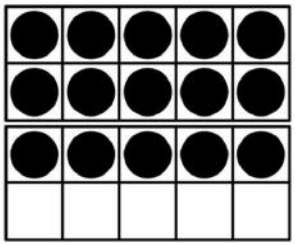

© Lucy Jane Loves Learning

Compare Numbers (1000)

Name:

Shown above each child is the number of collector cards they have.
Place the letters A-E to show your answers.

A - Who has the least number of cards?
B - Who has the most number of cards?
C - Who has between 500 and 600 cards?
D - Who has the second most number of cards?
E - Who has one less than 340 cards?

613	208	565	638	339
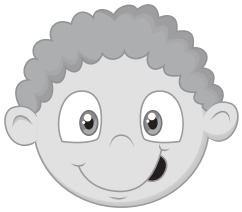	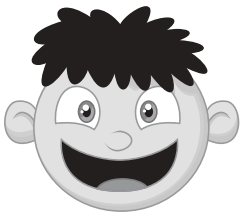	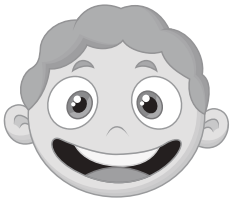	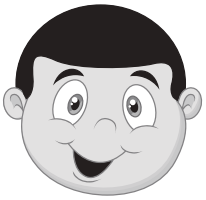	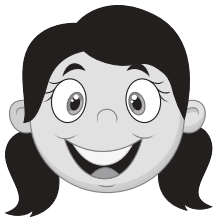

Circle the largest number in each row. Shade the smallest number in each row.

208	416	312	199
946	109	401	662
499	733	826	813

Write these numbers in order from Smallest to Largest.

625	247	874	980	572	321

COPYRIGHT STUDYLADDER

ROLLING THE SMALLEST NUMBER GAME

Player 1 _____	**Player 2** _____

Numbers to 50 – numerals and words

You will need: a partner scissors

copy

What to do:

Cut out the cards on these two pages. Spread out the numbers face down in 1 group and spread out the words face down in another group.

Decide who will go first. Player 1, turn over 1 card from the number group and 1 card from the word group. If they match, you keep the cards and get another turn. If not, turn them back over and Player 2 has a turn. Play till all the cards are gone. Who has the most cards at the end?

20	21	22	23	24
30	31	32	33	34
45	46	47	48	49
26	36	27	37	50

Copyright © 3P Learning

C
copy

twenty	twenty one
twenty two	twenty three
twenty four	thirty
thirty one	thirty two
thirty three	thirty four
forty five	forty six
forty seven	forty eight
forty nine	twenty six
thirty six	twenty seven
thirty seven	fifty

Copyright © 3P Learning

Looking at whole numbers – ordering numbers

When we place numbers in order, we need to look carefully at the position and the value of each digit. Are these numbers in the right order?

345, 354, 453, 534

We are now going to practise working with numbers up to 1 000.

1 **Here is a section of a hundred chart. Complete the missing numbers:**

221	222	223		225	226	227	228	229	230
231	232		234	235	236		238		240
241		243	244	245	246		248	249	250
251	252	253	254		256	257	258	259	260
	262		264	265	266	267	268	269	270

2 **Imagine this chart continued into the 300s. Complete the missing numbers from these parts:**

a

	362	

b

	378	

c

351

d

	332	

e

	311			

3

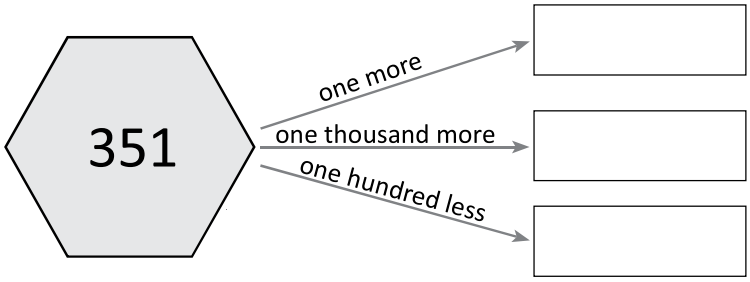

Create these numbers:

Copyright © 3P Learning

ROLLING THE BIGGEST NUMBER GAME

Player 1 _____	**Player 2** _____

Map of my house

_____

BALLOONS

LC: to measure lines to nearest cm using a ruler

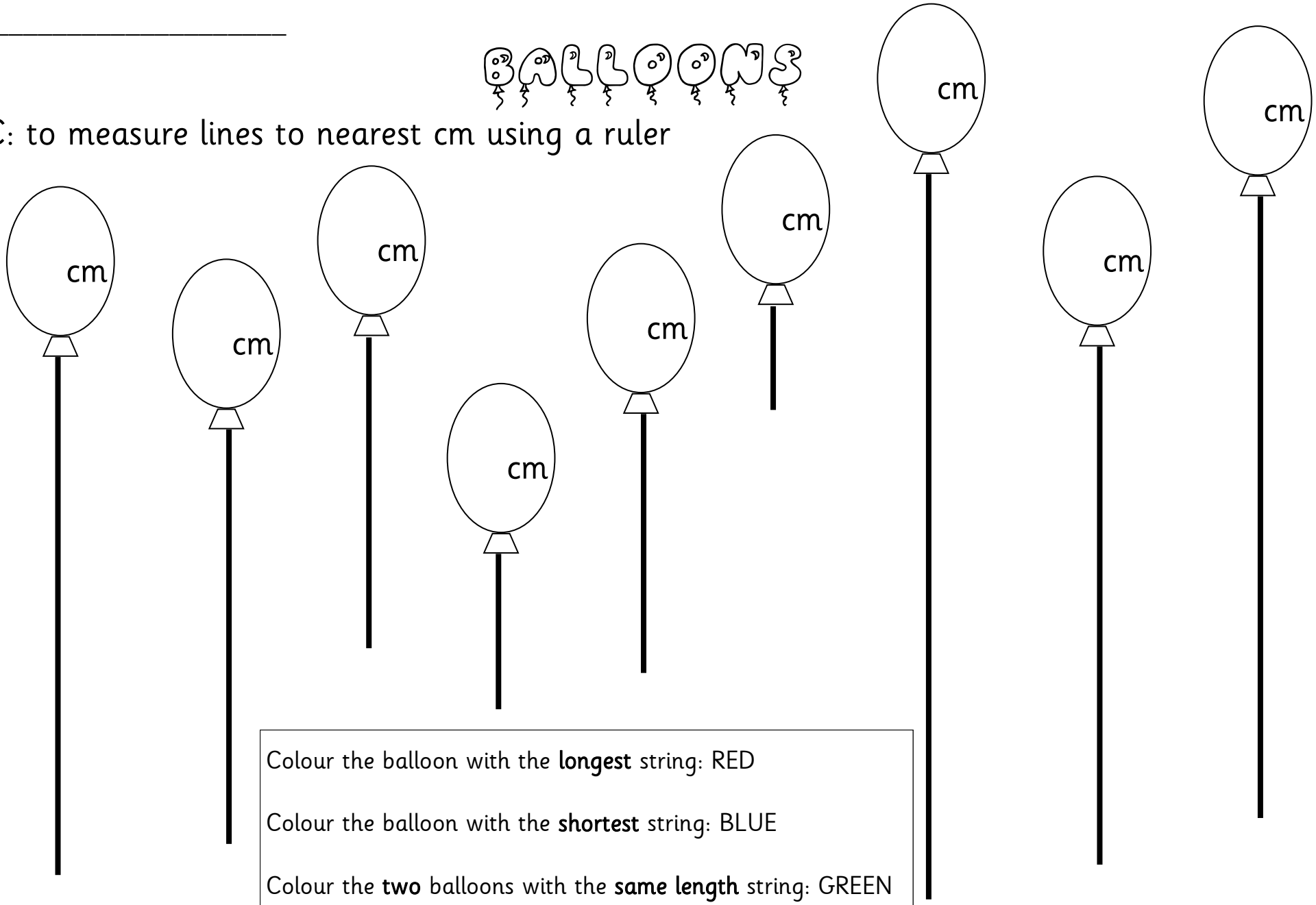

Colour the balloon with the **longest** string: RED

Colour the balloon with the **shortest** string: BLUE

Colour the **two** balloons with the **same length** string: GREEN

Name :_____ Score :_____

Line Segment - Ruler

Centimeter: S1

Measure the length of each line segment.

1) ☐ cm

2) ☐ cm

3) ☐ cm

4) ☐ cm

5) ☐ cm

Draw a line segment for each measure.

6) 4 cm

7) 9 cm

8) 6 cm

9) 13 cm

10) 7 cm

Name :_____ Score :_____

Measuring Bars

Whole Centimeter: S1

Measure the length of each bar.

1) 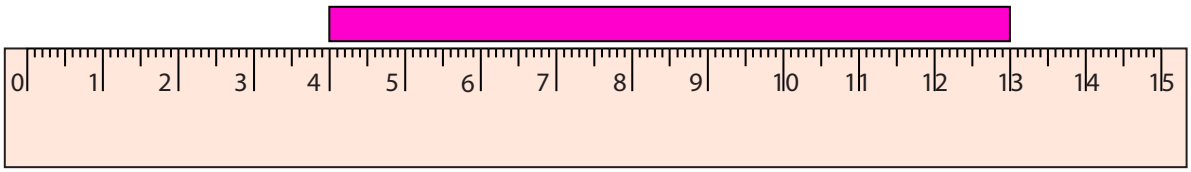

_____ cm

2) 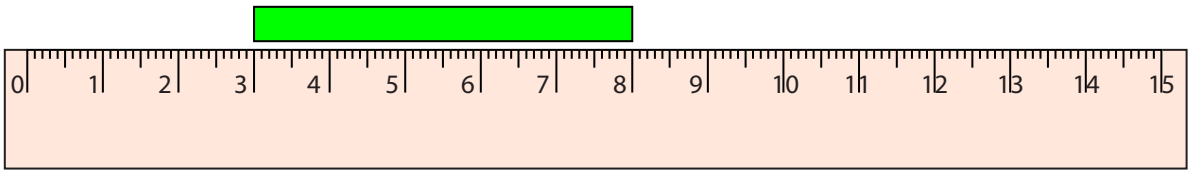

_____ cm

3) 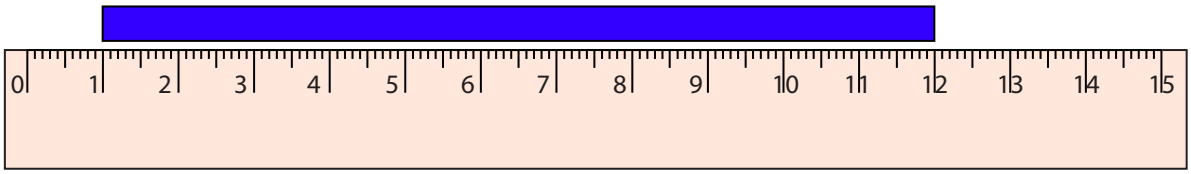

_____ cm

4) 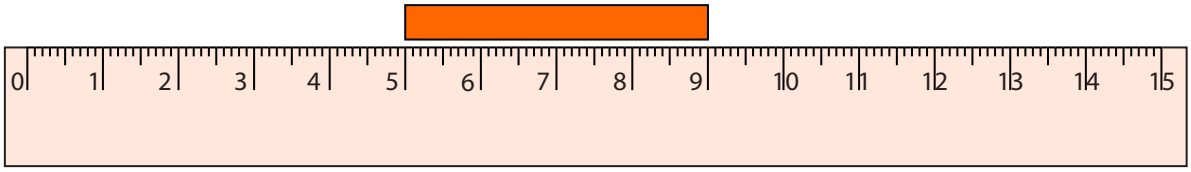

_____ cm

5) 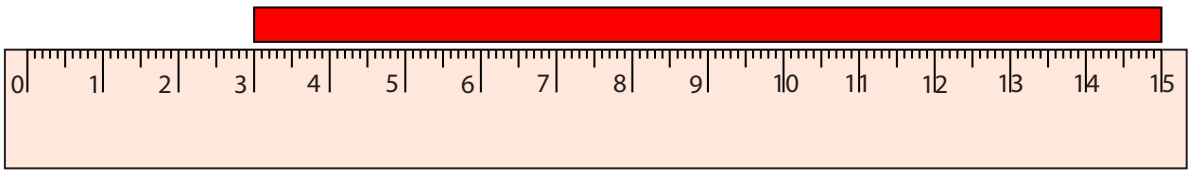

_____ cm

6) 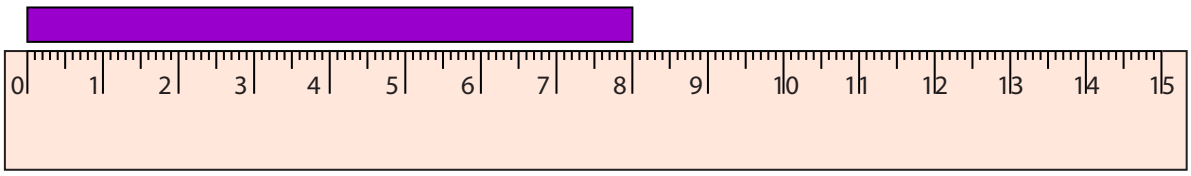

_____ cm

7) 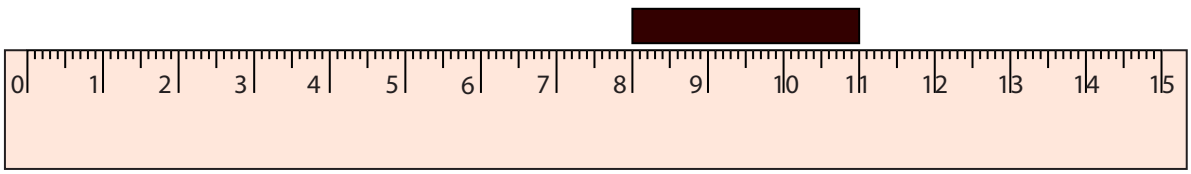

_____ cm

8) 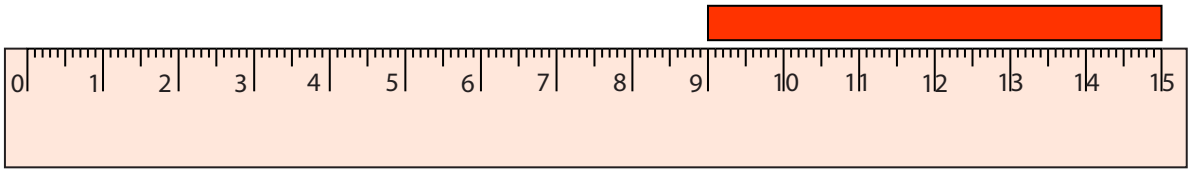

_____ cm

Build a Town!

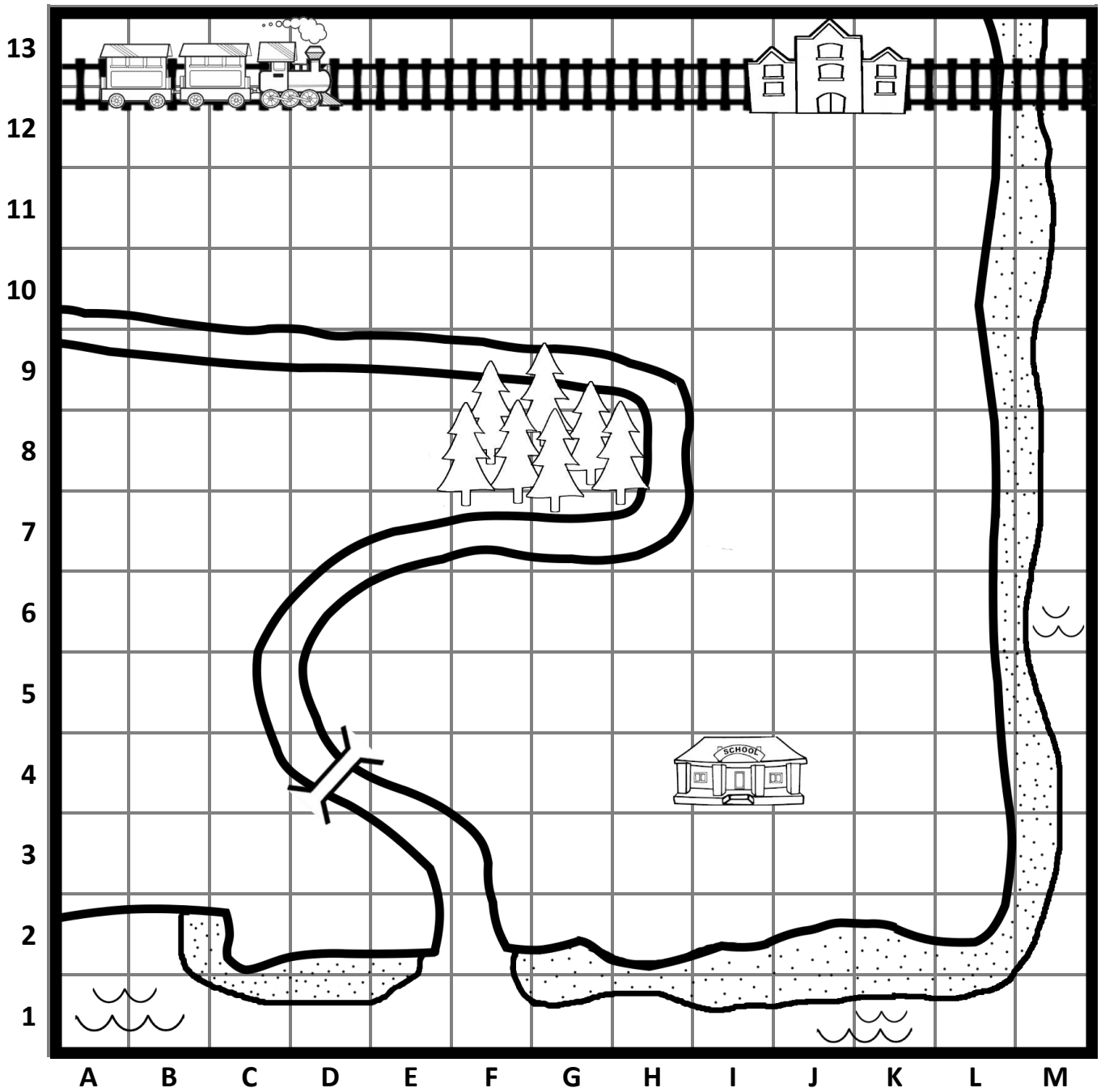

Follow the instructions on the next page to build your own town.

Town Name: _____

Key:

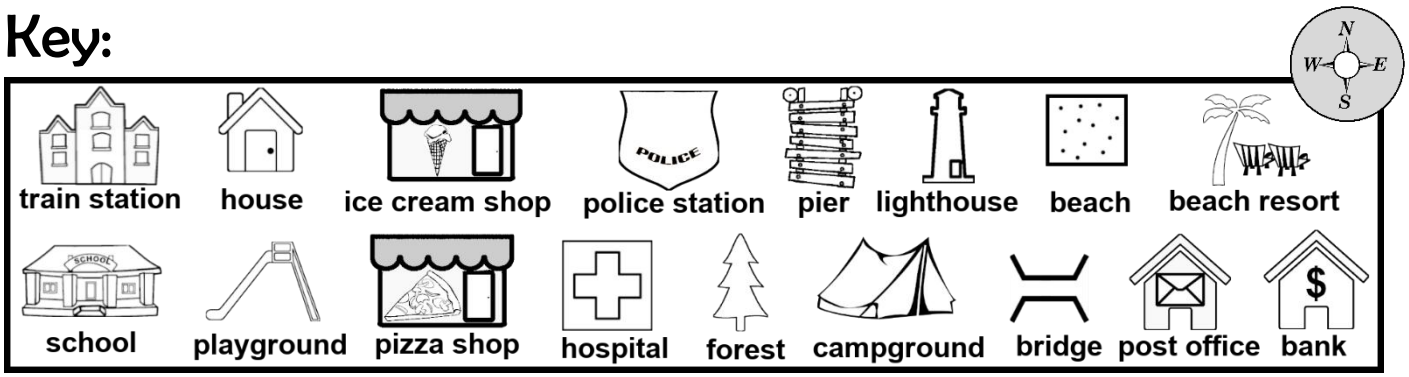

Copyright © www.easyteaching.net

Step 1: Follow the instructions to start creating your town. Check off each as you complete.

- ☐ Draw **houses** at **I8**, **F6**, **H6**, **A8**, **C7**
- ☐ Draw the **police station** at **D11**
- ☐ Draw the **ice cream shop** at **H11**
- ☐ Draw the **bank** at **F11**
- ☐ Draw the **hospital** at **K6**
- ☐ Draw a **campground** at **E8**
- ☐ Draw the **lighthouse** at **H2**
- ☐ Draw the **pier** at **M3**
- ☐ Draw the **pizza shop** at **I11**
- ☐ Draw another **forest** at **A10** & **A11**

Step 2:

Think about the best location for:

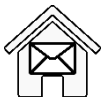

post office

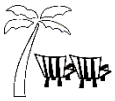

beach resort

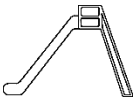

playground

Draw them on the map. Then describe each location and explain why you chose it.

I placed the **post office** at _____ because:

I placed the **beach resort** at _____ because:

I placed the **playground** at _____ because:

Step 3: Choose one more thing you'd like to add to your town.

I will add a _____ at _____.

I chose this spot because:

Copyright © www.easyteaching.net

Lesson 2: Animal Habitats

Animals need food, water, oxygen, and a safe home to live in. The habitat they live in provides all of these. Most animals also have other specific needs that only their particular habitat will provide.

Activity: Match these animals with the unusual things that they need to survive. Use the research links below to check your answers and to learn more about these creatures and their unusual habitats.

Bower birds: https://kids.kiddle.co/Bowerbird
Ommatokoita shrimp: https://en.wikipedia.org/wiki/Ommatokoita
Golden jellyfish: https://www.nationalgeographic.com/animals/invertebrates/facts/golden-jellyfish
Leaf cutter ants: https://www.activewild.com/leafcutter-ant-facts-for-kids-and-adults/
Bats of Bracken in Texas: https://kids.nationalgeographic.com/nature/article/amazing-bats-of-bracken-cave
Dung beetles: https://animals.sandiegozoo.org/animals/dung-beetle

...need to live near humans so they can collect coloured rubbish to decorate their nests.

...need to live in the deep ocean where they can feed on Greenland shark's eyeballs.

...live in the Amazon where they can make a local tasty fungus grow on the leaves they collect.

...live in most habitats where animals are found because they eat, lay eggs, and build their homes in animal dung.

...feed on the millions of insects that come out at night in this area.

...live only in a lake on an island in the Pacific where they need to chase the sun that shines on the lake each day.

Bower birds

Ommatokoita shrimp

Dung beetles

Golden jellyfish

Bats of Bracken in Texas

Leaf cutter ants

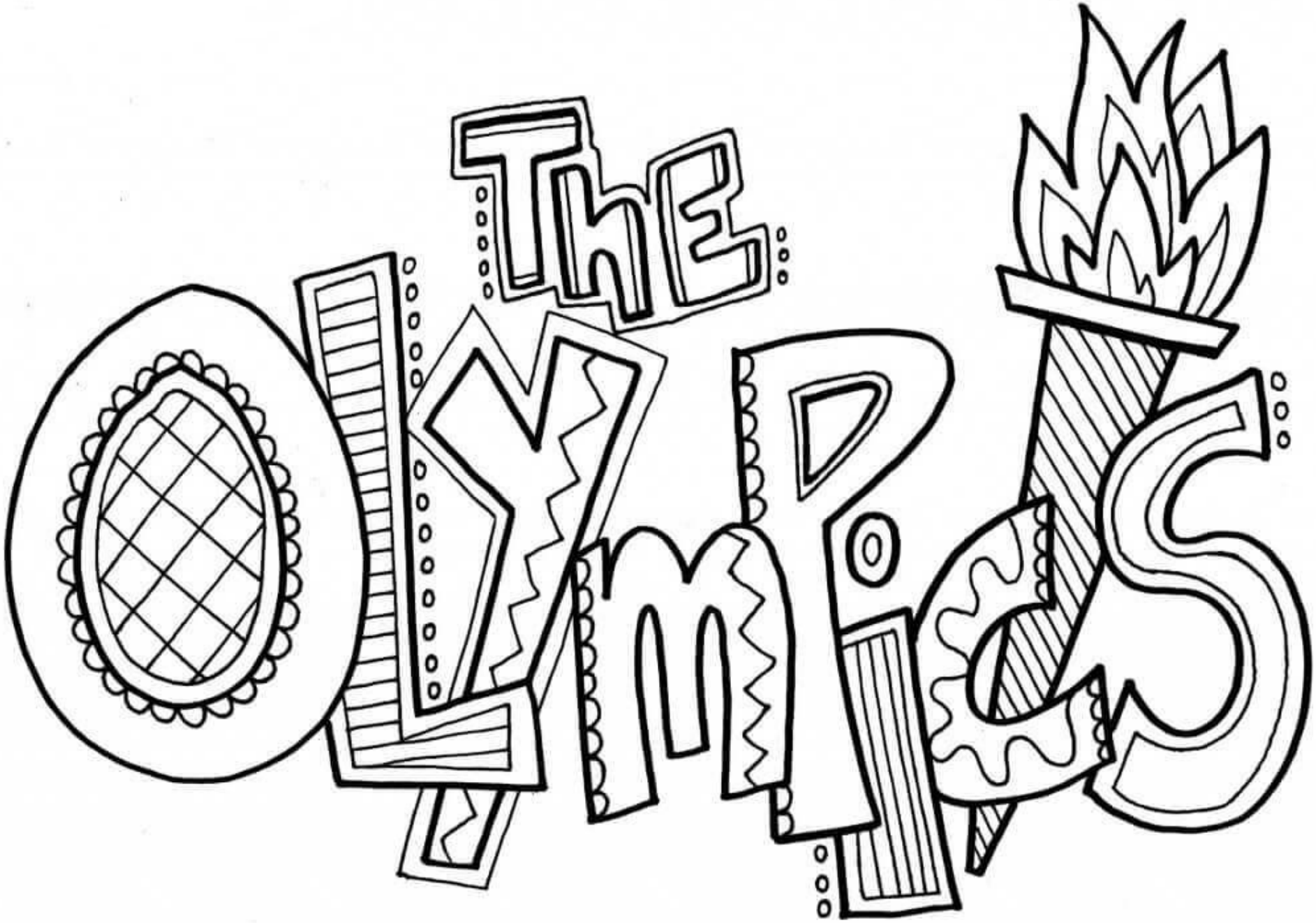
The
Olympics

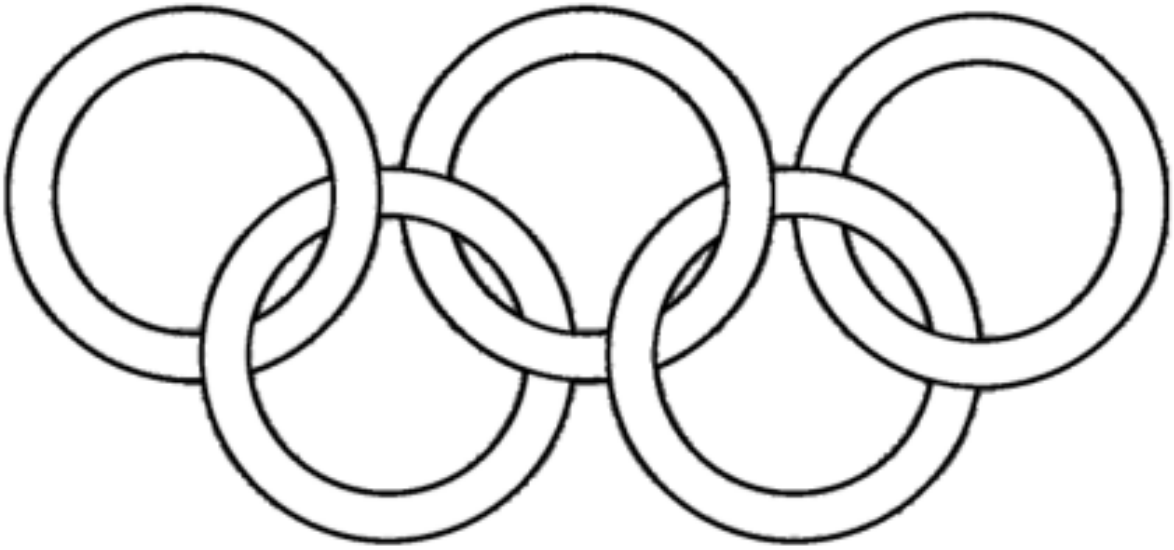

TOKYO 2020
OLYMPIC GAMES

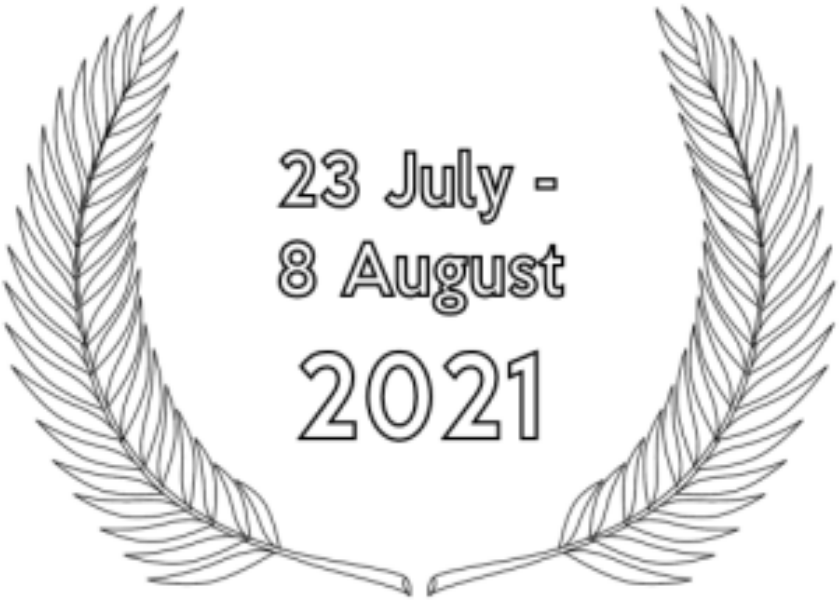

©eParenting.co.uk

Connect the dots and Color!

Smiling Lion

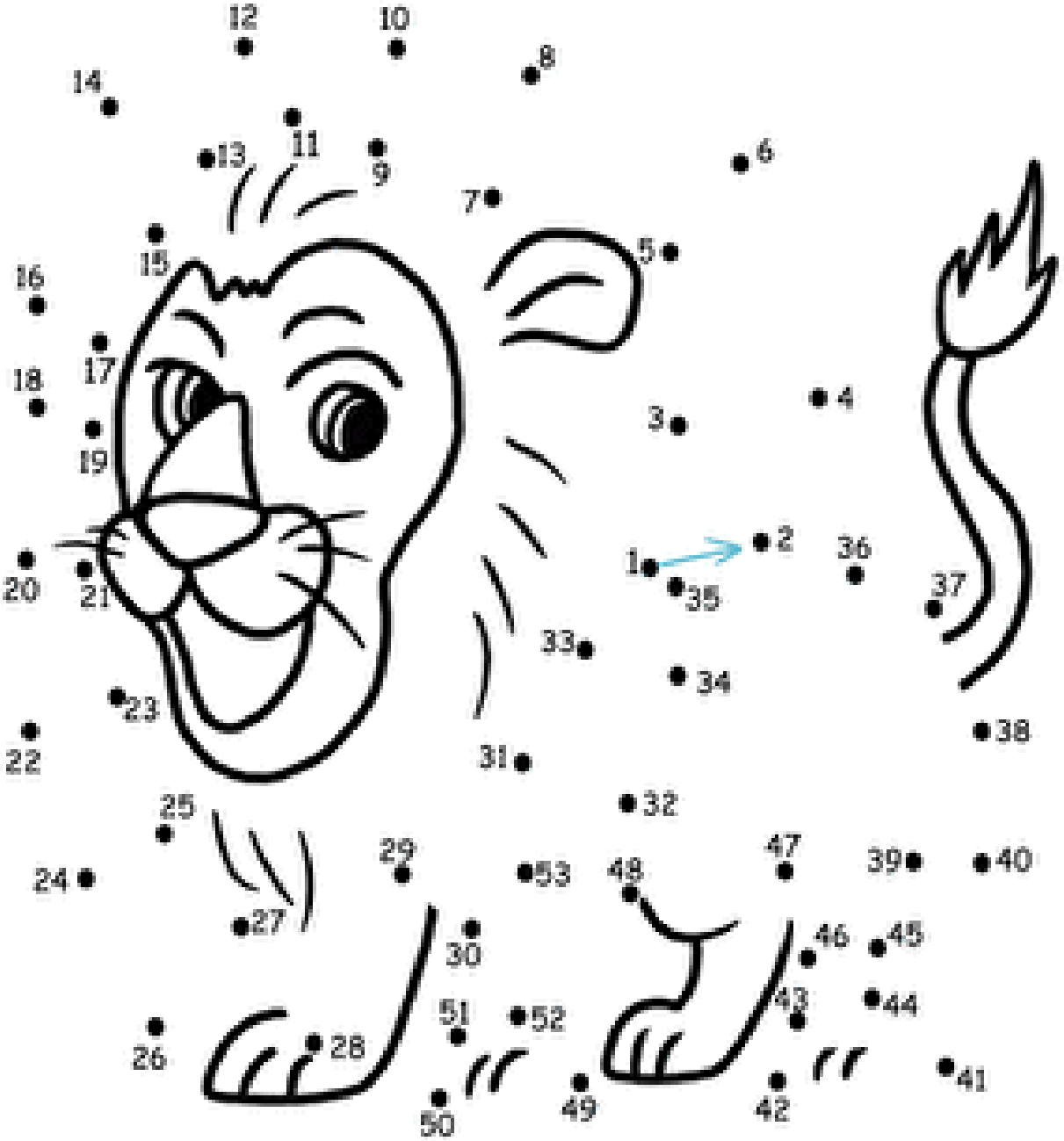

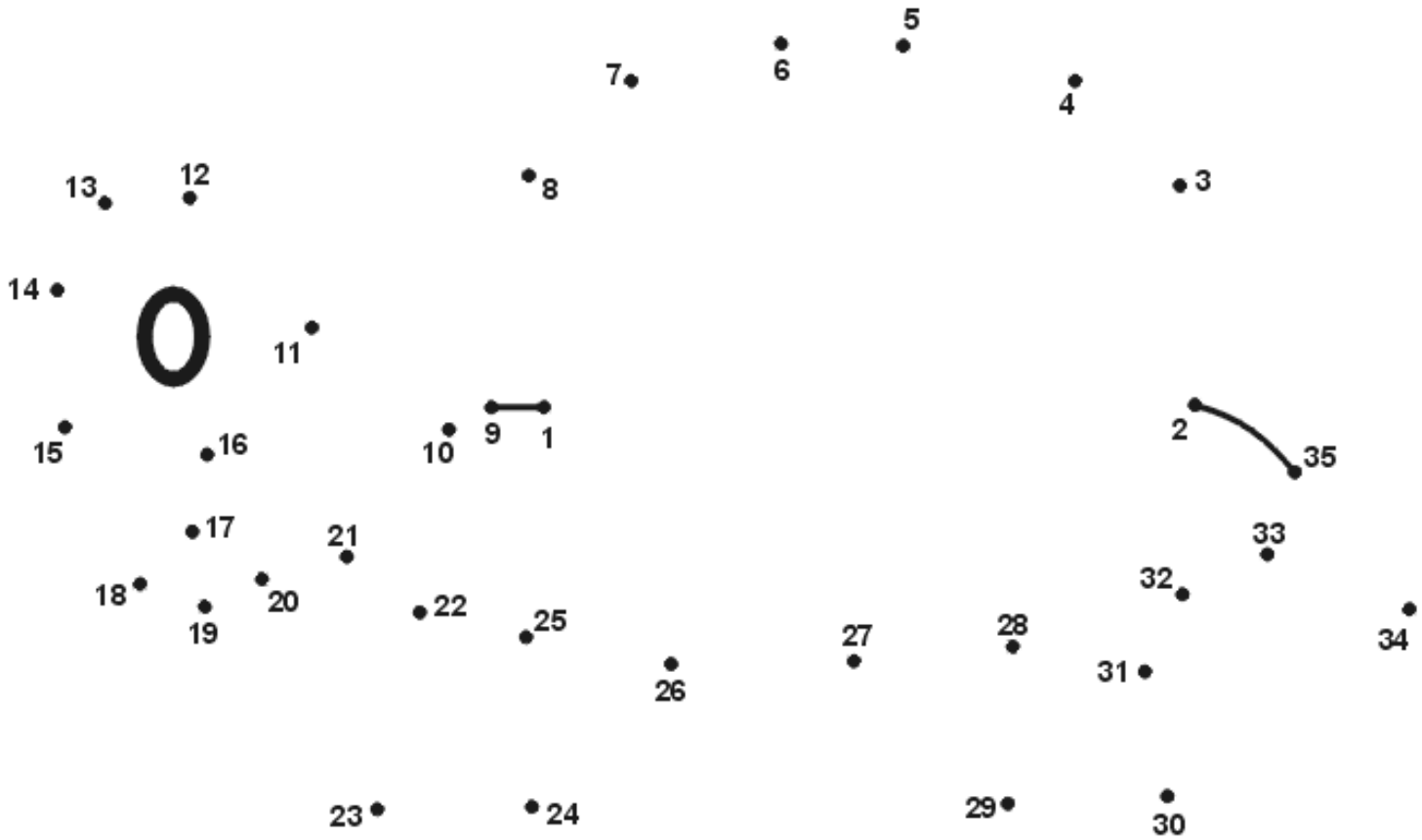
5
7
6
4
13
12
8
3
14
11
9
1
2
35
15
16
10
17
21
33
18
20
32
19
22
25
27
28
34
26
31
23
24
29
30