3-6 Green
Remote learning pack
Term 3 Week 10, 2021

Dear families,

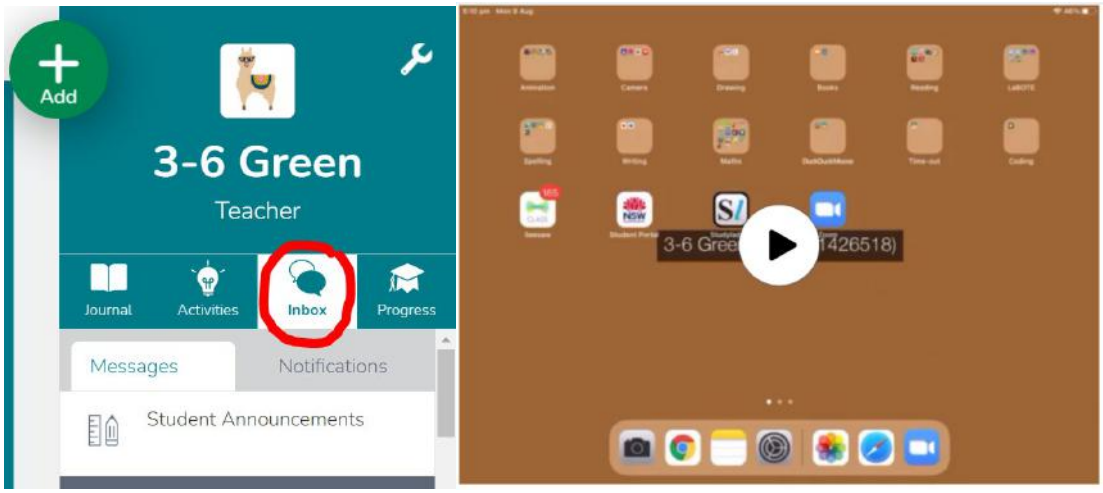

We will be engaging with our teachers and friends in 3–6 Green **once a week** via **Zoom**. The instructions on how to sign into the Zoom app on your child's school iPad have been sent to all students as a video on **Seesaw**. The video can be found in the inbox section of Seesaw.

Your child requires their Department of Education username and password to sign into Zoom. These were included in the week 2 work pack. It is a small laminated card with usernames including Wushka, Mathletics and Literacy Planet.

If you have misplaced your child's logins, please message me on Seesaw or email me on daniella.lamas1@det.nsw.edu.au and I will get back to you with the usernames and passwords.

Kind regards,

Miss Lamas

Our week 10 Zoom meeting is scheduled for
Tuesday 14th September at **11:00am.**

Theme: bring your favourite toy or soft plushie along

Meeting ID: 660 8102 5523
Passcode: 089645

Mrs Moon and I look forward to seeing you!

3-6 Green remote learning timetable – Term 3, Week 10

TERM 3 WEEK 10	Monday 13th August	Tuesday 14th August	Wednesday 15th September	Thursday 16th September	Friday 17th September
Morning routine 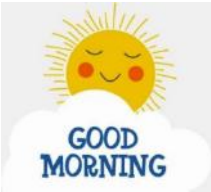 **Remember:** **Links to songs and videos are on the 3-6 Green remote learning page on the school website** **https://lethbridpk-p.schools.nsw.gov.au/**	Good morning 3-6 Green! **- Sing the songs:** * Good Morning Song for Kids * Phonics Song 2 **- What zone are you in today?** Are you in the green, blue, yellow or red zone? **- What is the date today?** Look at the calendar (go to the page with the **September** calendar). What is the day? ____ What is the date? ____ What is the month? ____ What is the year? ____ Say aloud: today is ___ (name of day), the ___ (date) of ___ (month) ___ (year). **- What is the weather today?** Is it sunny, cloudy, rainy, foggy, stormy, hot or cold? - **Sight words practise:** * Oxford Sight Words – Pink Words 91-100 * Oxford Sight Words – Red Words 1-10	Good morning 3-6 Green! **- Sing the songs:** * Good Morning Song for Kids * Opposites Song **- What zone are you in today?** Are you in the green, blue, yellow or red zone? **- What is the date today?** Look at the calendar (go to the page with the **September** calendar). What is the day? ____ What is the date? ____ What is the month? ____ What is the year? ____ Say aloud: today is ___ (name of day), the ___ (date) of ___ (month) ___ (year). **- What is the weather today?** Is it sunny, cloudy, rainy, foggy, stormy, hot or cold? - **Sight words practise:** * Oxford Sight Words – Pink Words 91-100 * Oxford Sight Words – Red Words 1-10	Good morning 3-6 Green! **- Sing the songs:** * Good Morning Song for Kids * Phonics Song 2 **- What zone are you in today?** Are you in the green, blue, yellow or red zone? **- What is the date today?** Look at the calendar (go to the page with the **September** calendar). What is the day? ____ What is the date? ____ What is the month? ____ What is the year? ____ Say aloud: today is ___ (name of day), the ___ (date) of ___ (month) ___ (year). **- What is the weather today?** Is it sunny, cloudy, rainy, foggy, stormy, hot or cold? - **Sight words practise:** * Oxford Sight Words – Pink Words 91-100 * Oxford Sight Words – Red Words 1-10	Good morning 3-6 Green! **- Sing the songs:** * Good Morning Song for Kids * Opposites Song **- What zone are you in today?** Are you in the green, blue, yellow or red zone? **- What is the date today?** Look at the calendar (go to the page with the **September** calendar). What is the day? ____ What is the date? ____ What is the month? ____ What is the year? ____ Say aloud: today is ___ (name of day), the ___ (date) of ___ (month) ___ (year). **- What is the weather today?** Is it sunny, cloudy, rainy, foggy, stormy, hot or cold? - **Sight words practise:** * Oxford Sight Words – Pink Words 91-100 * Oxford Sight Words – Red Words 1-10	Good morning 3-6 Green! **- Sing the songs:** * Good Morning Song for Kids * Phonics Song 2 **- What zone are you in today?** Are you in the green, blue, yellow or red zone? **- What is the date today?** Look at the calendar (go to the page with the **September** calendar). What is the day? ____ What is the date? ____ What is the month? ____ What is the year? ____ Say aloud: today is ___ (name of day), the ___ (date) of ___ (month) ___ (year). **- What is the weather today?** Is it sunny, cloudy, rainy, foggy, stormy, hot or cold? - **Sight words practise:** * Oxford Sight Words – Pink Words 91-100 * Oxford Sight Words – Red Words 1-10
English – reading 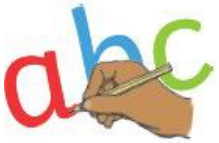	**Wushka:** Click the Wushka app on your iPad or sign into the Wushka website on your device. Go to **https://wushka.com.au** Choose and read **ONE (1)** of the books assigned to you.	**EpicBooks:** Sign into the EpicBooks website on your device. Go to **www.getepic.com/students** The class code to sign in is **ric1039**. Read your choice of book for 10 minutes.	**Wushka:** Sign into the Wushka website on your device or click the Wushka app on your iPad. Go to **https://wushka.com.au** Choose **ONE (1)** of the books allocated to you.	**EpicBooks:** Sign into the EpicBooks website on your device. Go to **www.getepic.com/students** The class code to sign in is **ric1039**. Read your choice of book for 10 minutes.	**Wushka:** Sign into the Wushka website on your device or click the Wushka app on your iPad. Go to **https://wushka.com.au** Choose **ONE (1)** of the books allocated to you.

English – spelling	Spelling words:	Boggle:	Spelling words:	Boggle:	Spelling words:
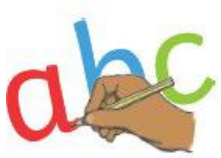	Go to the page called **spelling review.** Find the **word sorts** with your name on it. Find the **spelling lists** with your name on it. Go to the **school website** and find your **word work video** from Mrs Moon: * Word work – Hunter * Word work – Sarah * Word work – April * Word work – Alex, Caitlynn, Stanley, Mia, Ben, Kaelum and Ethan * Word work – Jonathan, Shayleigh and Daniel * Word work – Chloe * Word work – TJ and Scott Listen to Mrs Moon read the words. Watch Mrs Moon cut up her words and sort them. **Your turn –** 1) Cut up your words 2) Say your words 3) Sort your words like Mrs Moon and take a photo for Seesaw	Go to the **Boggle** activity on Seesaw. How many words can you make? Type them. 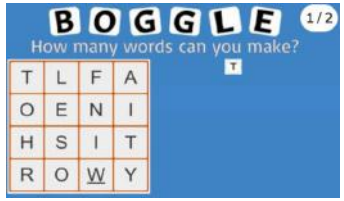	Get your **word sorts** from your pack. Get your **spelling lists**. Go to the **school website** and find your **word work video** from Mrs Moon: * Word work – Hunter * Word work – Sarah * Word work – April * Word work – Alex, Caitlynn, Stanley, Mia, Ben, Kaelum and Ethan * Word work – Jonathan, Shayleigh and Daniel * Word work – Chloe * Word work – TJ and Scott Listen to Mrs Moon read the words. Watch Mrs Moon cut up her words and sort them. **Your turn –** 1) Sort your words and take a photo 2) Write your words on Seesaw – Glow Spelling 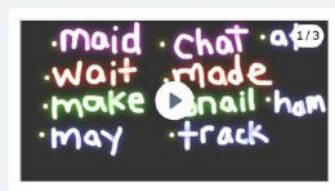 3) Read your words	Go to the **Boggle** activity on Seesaw. How many words can you make? Type them. 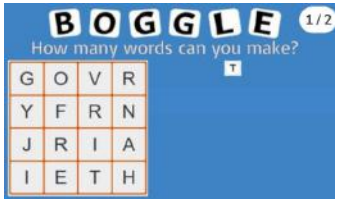	Get your **word sorts** from your pack. Get your **spelling lists**. Go to the **school website** and find your **word work video** from Mrs Moon: * Word work – Hunter * Word work – Sarah * Word work – April * Word work – Alex, Caitlynn, Stanley, Mia, Ben, Kaelum and Ethan * Word work – Jonathan, Shayleigh and Daniel * Word work – Chloe * Word work – TJ and Scott Listen to Mrs Moon read the words. Watch Mrs Moon cut up her words and sort them. **Your turn –** 1) Sort your words and take a photo 2) Write your words on Seesaw – Rainbow Spelling 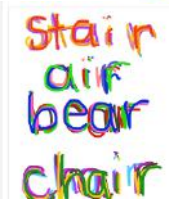 3) Read your words

English – handwriting 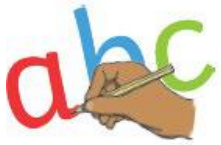	**Fun fact handwriting:** You have now practised all letters in lowercase and uppercase form, as well as all 10 numbers. ** Watch Miss Lamas' teaching videos on the school website if you need a refresher on how to form the letters correctly. Go to the **fun fact handwriting – Monday** page. Practise your handwriting. Take a and post it on Seesaw. 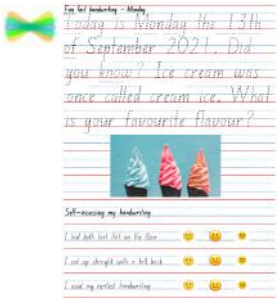	**Fun fact handwriting:** You have now practised all letters in lowercase and uppercase form, as well as all 10 numbers. ** Watch Miss Lamas' teaching videos on the school website if you need a refresher on how to form the letters correctly. Go to the **fun fact handwriting – Tuesday** page. Practise your handwriting. Take a and post it on Seesaw. 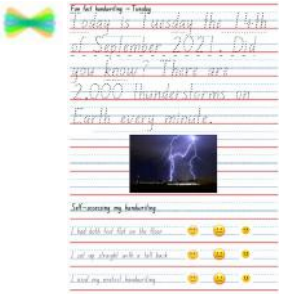	**Fun fact handwriting:** You have now practised all letters in lowercase and uppercase form, as well as all 10 numbers. ** Watch Miss Lamas' teaching videos on the school website if you need a refresher on how to form the letters correctly. Go to the **fun fact handwriting – Wednesday** page. Practise your handwriting. Take a and post it on Seesaw. 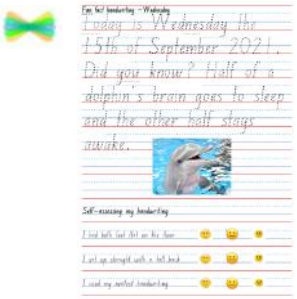	**Fun fact handwriting:** You have now practised all letters in lowercase and uppercase form, as well as all 10 numbers. ** Watch Miss Lamas' teaching videos on the school website if you need a refresher on how to form the letters correctly. Go to the **fun fact handwriting – Thursday** page. Practise your handwriting. Take a and post it on Seesaw. 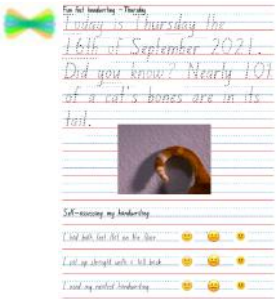	**Fun fact handwriting:** You have now practised all letters in lowercase and uppercase form, as well as all 10 numbers. ** Watch Miss Lamas' teaching videos on the school website if you need a refresher on how to form the letters correctly. Go to the **fun fact handwriting – Friday** page. Practise your handwriting. Take a and post it on Seesaw. 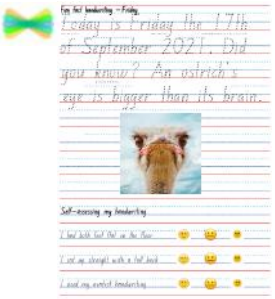
Brain break 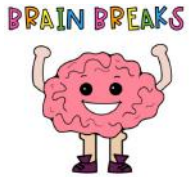	Go to the **school website**. Choose **TWO (2)** Go Noodle videos to get your heart pumping! GoNoodle	Go to the **school website**. Choose **TWO (2)** Go Noodle videos to get your heart pumping! GoNoodle	Go to the **school website**. Choose **TWO (2)** Go Noodle videos to get your heart pumping! GoNoodle	Go to the **school website**. Choose **TWO (2)** Go Noodle videos to get your heart pumping! GoNoodle	Go to the **school website**. Choose **TWO (2)** Go Noodle videos to get your heart pumping! GoNoodle
English – writing 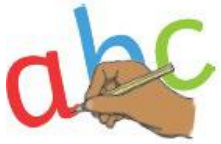	**Roll a silly sentence:** Go to the **school website**. Watch the video called **roll a silly sentence**. Watch how Mrs Moon builds her sentence.	**Independent writing:** Go to the **school website**. Watch the video called **how to use voice to text**.	**Roll a silly sentence:** Go to the **school website**. Watch the video called **roll a silly sentence**. Watch how Mrs Moon builds her sentence.	**Independent writing:** Go to the **school website**. Watch the video called **how to use voice to text**.	**Roll a silly sentence:** Go to the **school website**. Watch the video called **roll a silly sentence**. Watch how Mrs Moon builds her sentence.

	Go to the page called **Roll a Silly Sentence**. Roll the dice in your pack and use the numbers to help you build your sentence. Write 5 sentences on the lined paper. E.g. I rolled the numbers 1, 6 and 1. My sentence is: The tiny brown bunny was munching on some popcorn in my teacher's water bottle. Take a and post it on Seesaw. 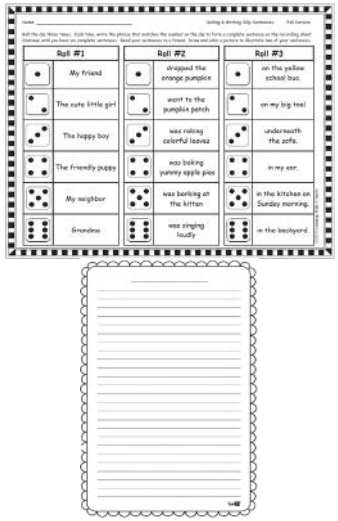	1. Use **voice to text** on your iPad to record your sentence. 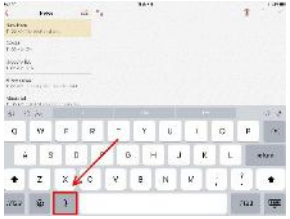 2. Copy your sentence and write it on the lined paper. 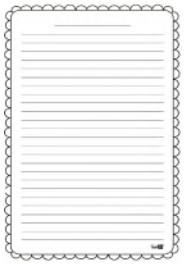 Hunter, Sarah, April, Alex: **What are you going to do in your school holidays?** Record and write **2 sentences.** Chloe, Stanley, Mia, Ethan, Ben, Kaelum, Shayleigh, Scott and Caitlynn: **What are you going to do in your school holidays?** Record and write **3 sentences.** TJ, Jonathan and Daniel: **What are you going to do in your school holidays?** Record and write **4 sentences.** Use joining words like 'and' and 'because'. Go to the **school website**. Watch the video called **self-assessing my writing**. Check your work just like Miss	Go to the page called **Roll a Silly Sentence**. Roll the dice in your pack and use the numbers to help you build your sentence. Write 5 sentences on the lined paper. E.g. I rolled the numbers 1, 6 and 1. My sentence is: The tiny brown bunny was munching on some popcorn in my teacher's water bottle. Take a and post it on Seesaw. 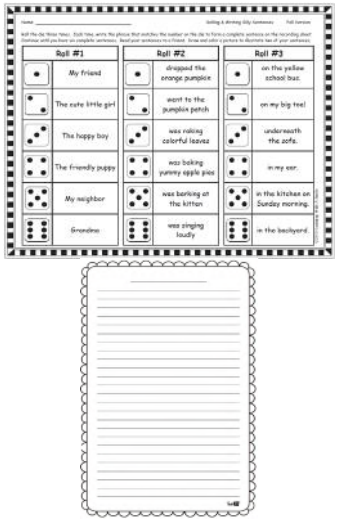	1. Look at the picture. What can you see? What is happening? Think about who, what, when and where to describe the picture. 2. Use **voice to text** on your iPad to record your sentence. 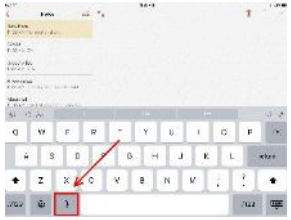 3. Copy your sentence and write it on the lines. 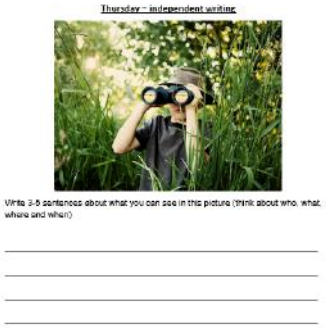 Hunter, Sarah, April, Alex: Record and write **2 sentences.** Chloe, Stanley, Mia, Ethan, Ben, Kaelum, Shayleigh, Scott and Caitlynn: Record and write **3 sentences.** TJ, Jonathan and Daniel: Record and write **4 sentences.** Go to the **school website**. Watch the video called **self-assessing my writing**. Check your work just like Miss	Go to the page called **Roll a Silly Sentence**. Roll the dice in your pack and use the numbers to help you build your sentence. Write 5 sentences on the lined paper. E.g. I rolled the numbers 1, 6 and 1. My sentence is: The tiny brown bunny was munching on some popcorn in my teacher's water bottle. Take a and post it on Seesaw. 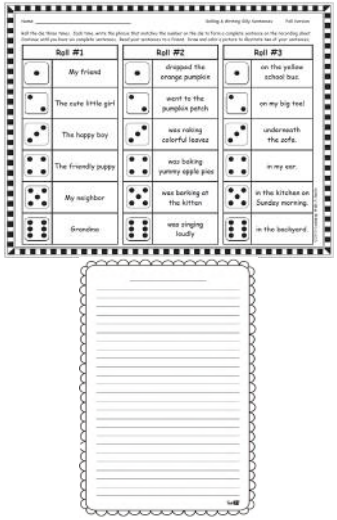

		Lamas. Do you have a capital letter, finger space and full stop? Take a and post it on Seesaw.		Lamas. Do you have a capital letter, finger space and full stop? Take a and post it on Seesaw.	
English – sight words 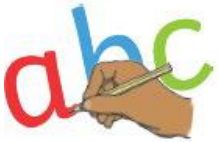	**Sight words:** Go to the page called **sight words review.** Find your **sight word list**. Go to the **school website** and find your **sight words video** from Mrs Moon. Listen to Mrs Moon reading the words and say them with her. **Build it, write it, say it** 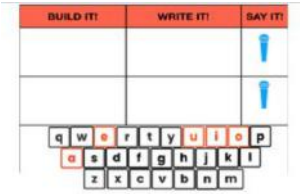 1) Build your words with the letters 2) Write your words 3) Read your words	**Chick sight word race:** Click on the **chick sight word race** activity in Seesaw. 1. Watch Miss Lamas' video and listen to her explain the game and read the sight words. 2. Decide who will be the blue counter. Decide who will play as the pink counter. 3. Player 1 rolls the dice and moves their counter. 4. Read the sight word. 5. Player 2 has their turn at rolling, moving and reading the sight word. 6. Take turns until someone reaches the end and is declared the winner. 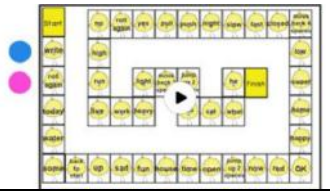	**Sight words:** Go to the page called **sight words review.** Find your **sight word list**. Go to the **school website** and find your **sight words video** from Mrs Moon. Listen to Mrs Moon reading the words and say them with her. **Read it, build it, write it** 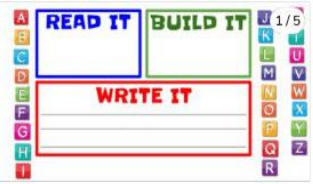 1) Build your words with the letters 2) Write your words 3) Read your words	**Chick sight word race:** Click on the **chick sight word race** activity in Seesaw. 1. Watch Miss Lamas' video and listen to her explain the game and read the sight words. 2. Decide who will be the blue counter. Decide who will play as the pink counter. 3. Player 1 rolls the dice and moves their counter. 4. Read the sight word. 5. Player 2 has their turn at rolling, moving and reading the sight word. 6. Take turns until someone reaches the end and is declared the winner. 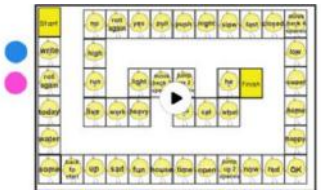	**Sight words:** Go to the page called **sight words review.** Find your **sight word list**. Go to the **school website** and find your **sight words video** from Mrs Moon. Listen to Mrs Moon reading the words and say them with her. **Write, type and read** 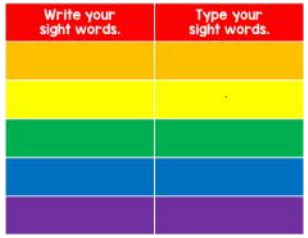 1) Write your sight words 2) Type your words T 3) Read your words
Crunch and Sip 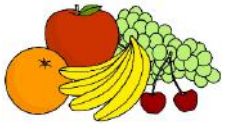	Eat fruit or vegetables. Drink a cup of water. Go to Seesaw and find your BTN activity. Listen to the news story.	Eat fruit or vegetables. Drink a cup of water. Listen to Mrs Moon read a story on Seesaw.	Eat fruit or vegetables. Drink a cup of water. Go to Seesaw and find your BTN activity. Listen to the news story.	Eat fruit or vegetables. Drink a cup of water. Listen to Mrs Moon read a story on Seesaw.	Eat fruit or vegetables. Drink a cup of water. Go to Seesaw and find your BTN activity. Listen to the news story.

Mathematics - number

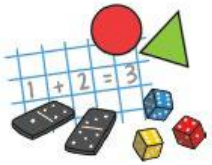

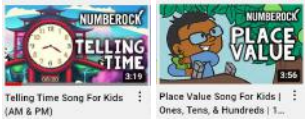

Go to the **school website**.
Choose **ONE (1) Numberock video** to sing along to:
Telling time (AM & PM) song or **place value song**

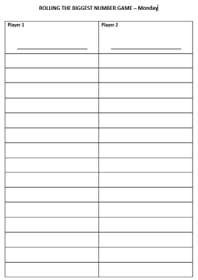

Whole number:
Go to the **school website**.
Watch the video called **rolling the smallest number**. Watch Miss Lamas play the game before you play with someone.

Grab your **two dice** from your pack. Choose someone to play with. Roll the dice and arrange the numbers to make the smallest number possible. Record your number on the paper called **rolling the smallest number game**. It is your partner's turn now. Who made the smallest number? Circle it. That player gets a point.

Take a and post it on Seesaw.

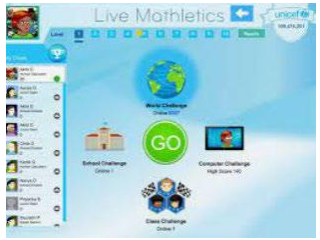

Number warm up:
Log onto **Mathletics** and play Live Mathletics. Practise your friends of ten by racing other people. **Play for 10 minutes.**

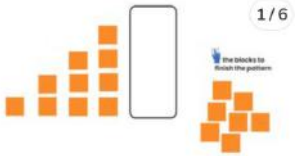

Patterns and algebra:

All students:

Click on the **growing patterns** activity in Seesaw.

Use the blocks to finish the growing patterns. Then practise your skip counting to complete the patterns.

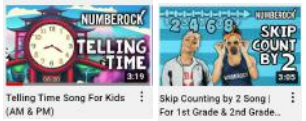

Go to the **school website**.
Choose **ONE (1) Numberock video** to sing along to:
Telling time (AM & PM) song or **skip counting by 2 song**

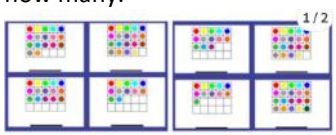

Whole number:
Hunter, April, Mia, Ethan, Shayleigh, Caitlynn, Sarah, Stanley:

Click on the **teen number count and write** activity in Seesaw.

Count the dots and blocks. Type the numbers to show how many.

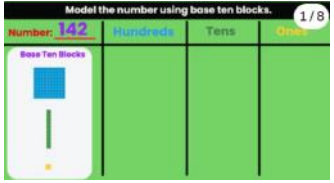

Whole number:
Alex, Daniel, Chloe, Ben, Kaelum, Scott, TJ, Jonathan:

Click on the **3-digit numbers** activity in Seesaw.

Use the blocks to represent the 3-digit numbers.

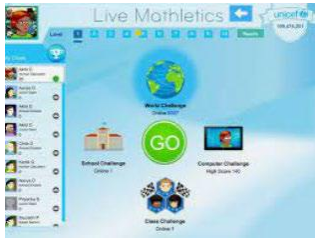

Number warm up:
Log onto **Mathletics** and play Live Mathletics. Practise your friends of ten by racing other people. **Play for 10 minutes.**

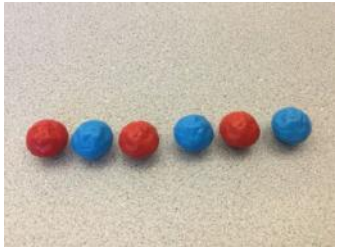

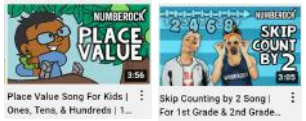

Patterns and algebra:

All students:

Click on the **patterns at home** activity in Seesaw.

Look for materials around your home to make a pattern. Make 4 patterns. Take and post them on Seesaw.

Go to the **school website**.
Choose **ONE (1) Numberock video** to sing along to:
Place value song or **skip counting by 2 song**

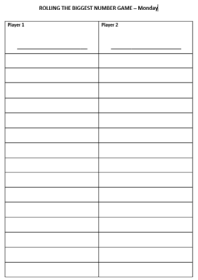

Whole number:
Go to the **school website**.
Watch the video called **rolling the biggest number**. Watch Miss Lamas play the game before you play with someone.

Grab your **two dice** from your pack. Choose someone to play with. Roll the dice and arrange the numbers to make the smallest number possible. Record your number on the paper called **rolling the biggest number game**. It is your partner's turn now. Who made the smallest number? Circle it. That player gets a point.

Take a and post it on Seesaw.

Brain break 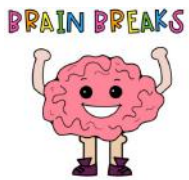 	Go to the **school website**. Choose **TWO (2)** Go Noodle videos to get your heart pumping! GoNoodle	Go to the **school website**. Choose **TWO (2)** Go Noodle videos to get your heart pumping! GoNoodle	Go to the **school website**. Choose **TWO (2)** Go Noodle videos to get your heart pumping! GoNoodle	Go to the **school website**. Choose **TWO (2)** Go Noodle videos to get your heart pumping! GoNoodle	Go to the **school website**. Choose **TWO (2)** Go Noodle videos to get your heart pumping! GoNoodle
Mathematics – Measurement 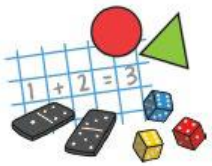	**Time:** Hunter, April, Mia, Ethan, Shayleigh, Caitlynn, Sarah, Alex, Ben, Kaelum, Stanley: **Telling time Seesaw activity** Practise reading o'clock and half past times. Then practise drawing times on an analogue clock. 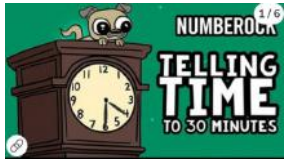 Daniel, Chloe, Scott, TJ, Jonathan: **Half and quarter hour times Seesaw activity** Click on the link to watch the video. Then practise matching the digital times with the analog times. 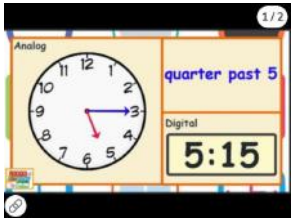 	**Chance:** All students: **What are the chances? Seesaw activity** Complete the activities by circling the most likely outcome. Then, think of one event that is certain to happen, one event that sometimes happens and one event that is impossible. Draw a picture to show those events. 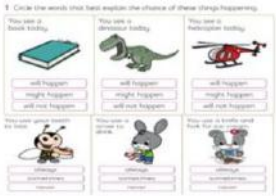	**Time:** Hunter, April, Mia, Ethan, Shayleigh, Caitlynn, Sarah, Alex, Ben, Kaelum, Stanley: **What's the time? Seesaw activity** Practise reading o'clock and half past times. Match the digital times to the clock faces. 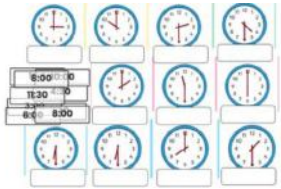 Daniel, Chloe, Scott, TJ, Jonathan: **Telling time dominoes to the quarter hour Seesaw activity** Move the dominoes into the correct spot. Match the clock to the time on the next domino. 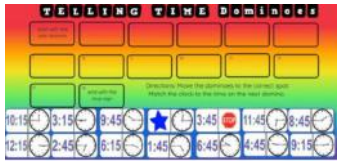 	**Chance:** All students: **Everyday events Seesaw activity** Move the events into the column that best suits you – impossible, maybe or certain. 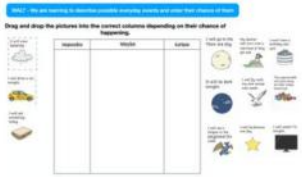 All students: **Probability sort (will, might, won't) Seesaw activity** Move the events into the column that best suits you – will happen, might happen, won't happen. 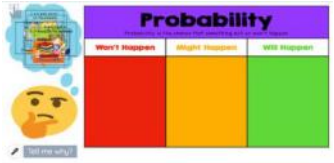 	**Time:** All students: **Sequencing time Seesaw activity** What do you do at particular times of the day? Draw pictures to show what your day usually looks like. 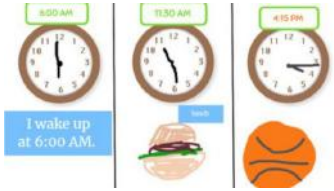 Great Job! **You have finished all your work for this week and for the term. Well done on being such a fantastic home learner! Enjoy your school holidays and get lots of rest. Stay safe!**

Geography with Ms Dalton 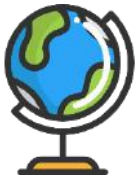	N/A	N/A	Go to the Seesaw activity called **lesson 6: How and why do Aboriginal and Torres Strait Islander Peoples value their environment?** 1. Watch Ms Dalton's video. 2. Complete the Seesaw activity or worksheet. 3. Upload your work to Seesaw. 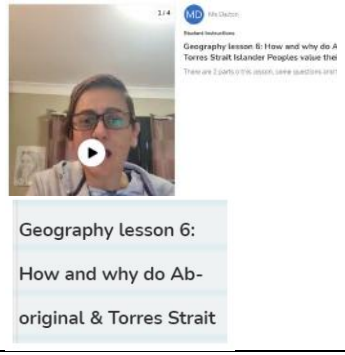	N/A	N/A
Mindfulness 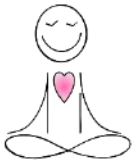	**Extras**: mindfulness booklet. Attached to back of your work pack are calm, mindfulness activities you may wish to do as a break or once you have finished your work. These are an option. 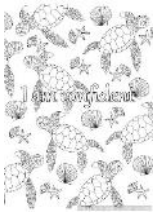 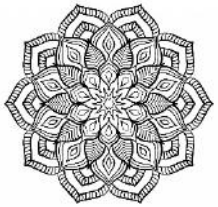 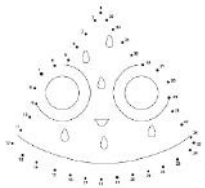				

September 2021

Sunday	Monday	Tuesday	Wednesday	Thursday	Friday	Saturday
			1	2	3	4 Weekend
5 Weekend	6	7	8	9	10	11 Weekend Chloe's birthday
12 Weekend	13	14	15	16	17	18 Weekend
19 Weekend	20	21	22	23	24	25 Weekend
26 Weekend	27	28	29	30		

Spelling review: term 3 week 4–7 – word sorts

Word sorts – Hunter

SORT 5 Beginning Consonants

Yy	Zz	Vv	

SORT 6 AT Word Families

cat	mat	bat

Word sorts – Sarah

SORT 10 *ET, EG,* and *EN* Word Families

net	peg	jet	hen
pen	pet	beg	wet
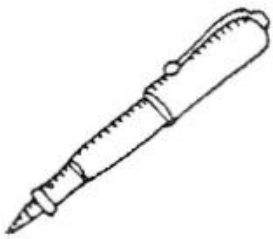	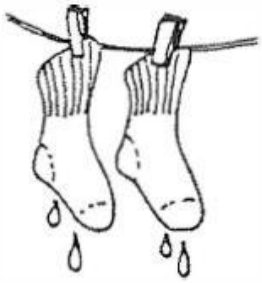	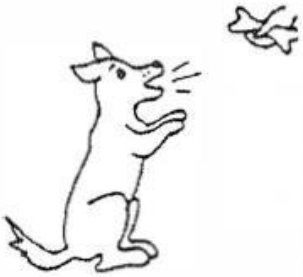	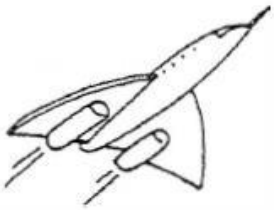
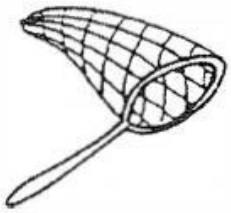	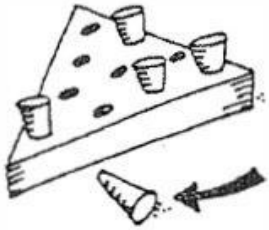	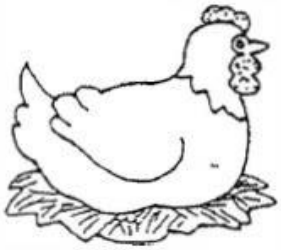	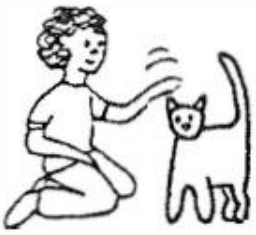

SORT 11 *UG, UT* and *UN* Word Families

run	cut	mug	jug
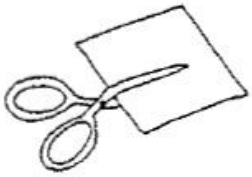	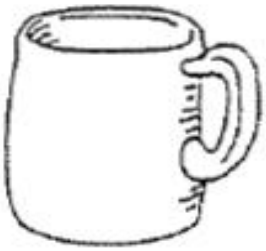	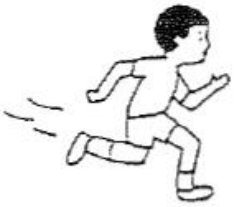	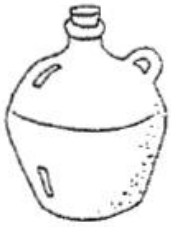

Word sorts – April

SORT 11 *UG, UT* and *UN* Word Families

run	cut	mug	jug
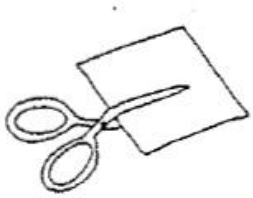	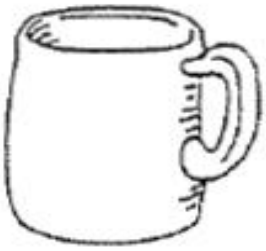	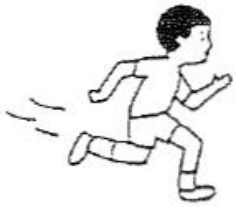	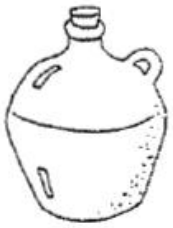

SORT 12 *IG, IP,* and *ILL* Word Families

pig	pill	wig
lip	mill	hill
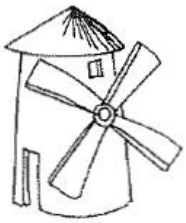	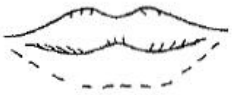	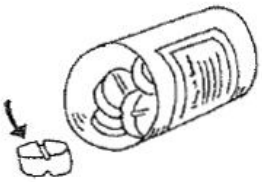
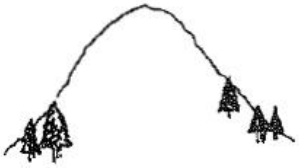	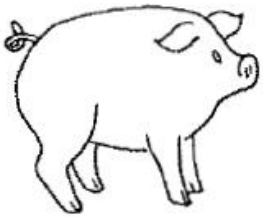	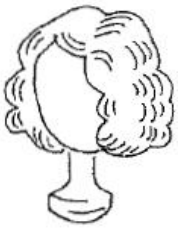

Word sorts – Alex, Caitlynn, Stanley, Mia, Ben, Kaelum, Ethan

SORT 14 *C, H,* and *CH* Digraph

c	h	ch

SORT 15 *H, SH,* and *CH* Digraphs

h	sh	ch

Word sorts – Jonathan, Shayleigh, Daniel

SORT 17 *SH, CH, TH,* and *WH* Digraphs

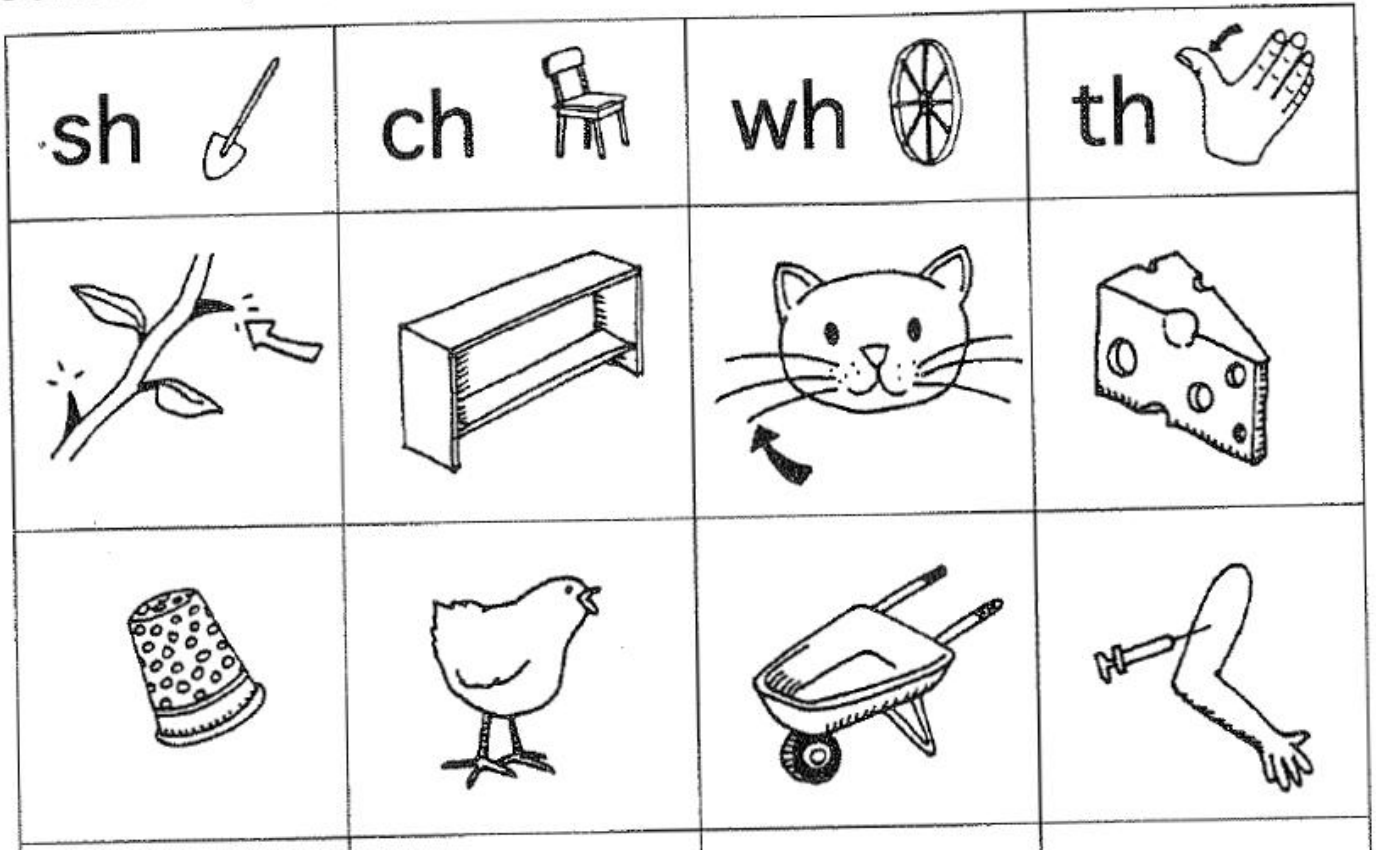

SORT 18 *S, T,* and *ST* Blend

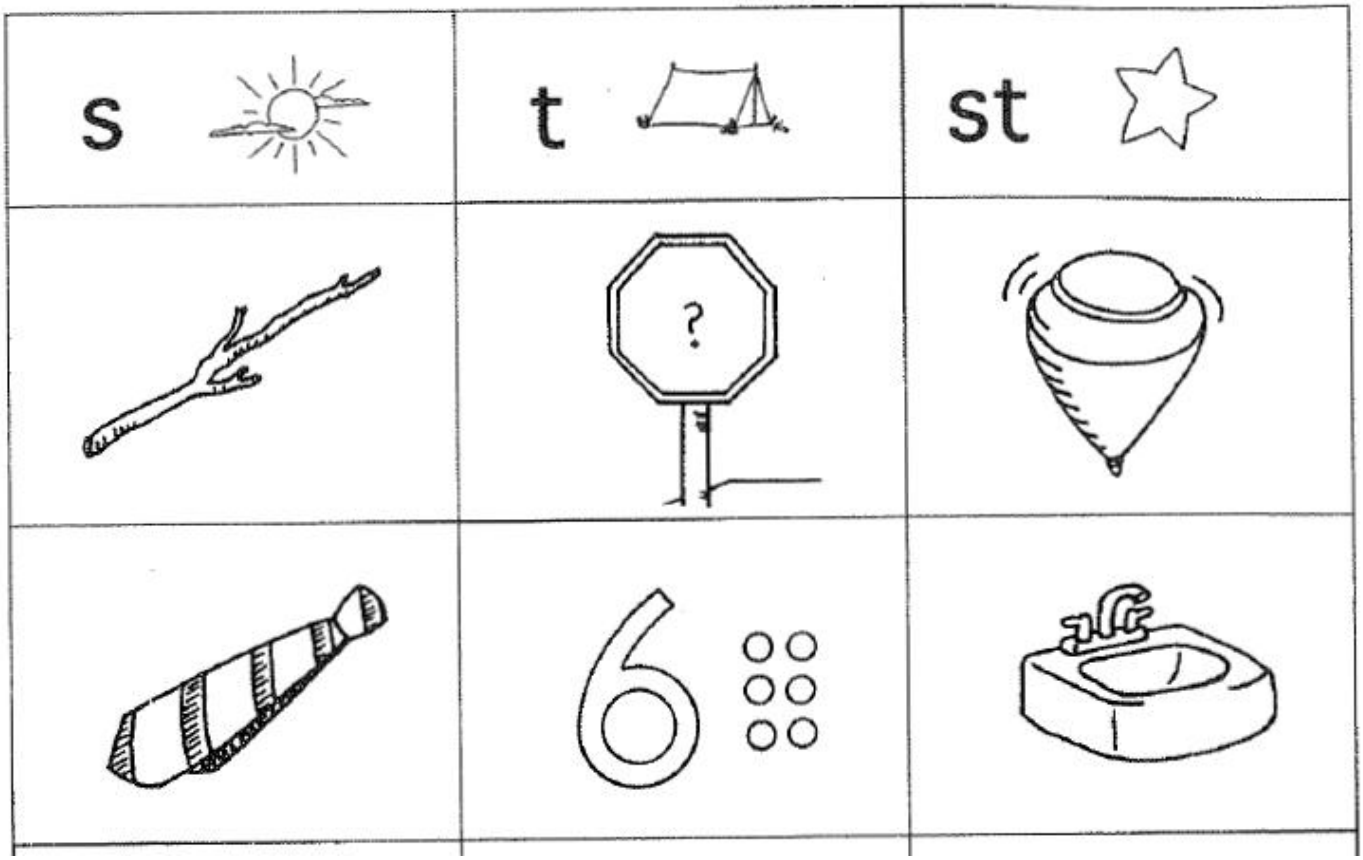

Word sorts – Chloe

SORT 19 *SP, SK,* and *SM* Blends

sp	sk	sm

SORT 20 *SC, SN,* and *SW* Blends

sc	sn	sw

Word sorts – TJ, Scott

SORT 24 *BL, BR, GR,* and *GL* Blends

br	bl	gr	gl

SORT 25 *PR, TR,* and *DR* Blends

pr	dr	tr

Spelling list - Hunter

Yy	Zz	Vv	at
Yoyo	Zebra	Vest	Cat
Yoghurt	Zoo	Vase	Mat
	Zap	Vacuum	Bat

Spelling list - Sarah

et	en	eg	ug	ut	un
Net	Hen	Peg	Mug	Cut	Run
Jet	Pen	Beg	Jug		
Pet					
Wet					

Spelling list - April

ug	ut	un	ig	ip	ill
Mug	Cut	Run	Pig	Lip	Pill
Jug			Wig		Mill
					Hill

Spelling list - Alex, Caitlynn, Stanley, Mia, Ben, Kaeulm, Ethan

c	h	ch	h	sh	ch
Cake	Heart	Cherries	Hose	Shed	Cheese
Comb	Hat	Chin	Ham	Sheep	Chop

Spelling list - Jonathan, Shayleigh, Daniel

sh	ch	wh	th	s	t	st
Shelf	Cheese	Whiskers	Thorn	Six	Top	Stick
Shot	Chicken	Wheelbarrow	Thimble	Sink	Tie	Stop

Spelling list - Chloe

sp	sk	sm	sc	sn	sw
Sponge	Skeleton	Smell	Scale	Snow	Switch
Spill	Ski	Smile	Scout	Snail	Swan

Spelling list - TJ, Scott

br	bl	gr	gl	pr	dr	tr
Bride	Blouse	Grass	Globe	Price	Drill	Trap
Bridge	Blocks	Groceries	Glasses	Pray	Dress	Track

Fun fact handwriting – Monday

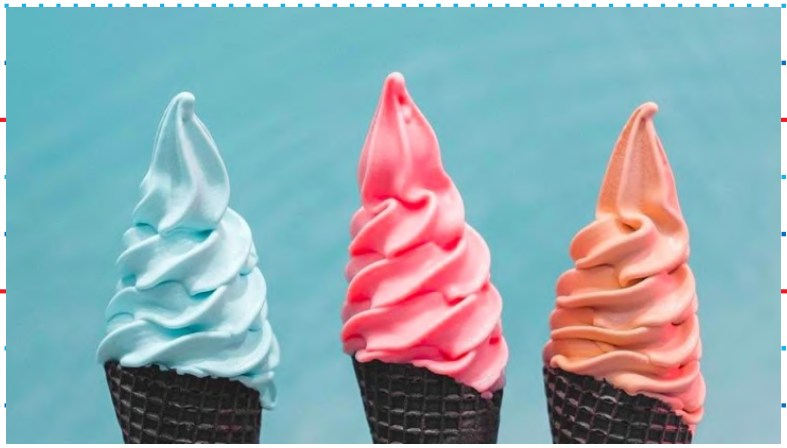

Today is Monday the 13th of September 2021. Did you know? Ice cream was once called cream ice. What is your favourite flavour?

Self-assessing my handwriting

I had both feet flat on the floor 🙂 😐 ☹️

I sat up straight with a tall back 🙂 😐 ☹️

I used my neatest handwriting 🙂 😐 ☹️

JEM'S Bright BUTTONS

Fun fact handwriting – Tuesday

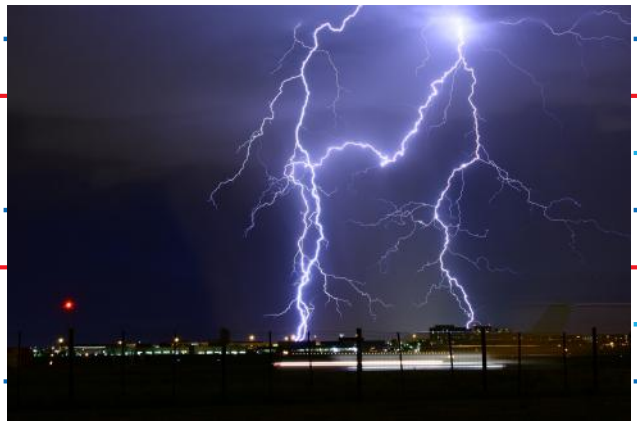

Today is Tuesday the 14th of September 2021. Did you know? There are 2,000 thunderstorms on Earth every minute.

Self-assessing my handwriting

I had both feet flat on the floor

I sat up straight with a tall back

I used my neatest handwriting

JEM'S Bright BUTTONS

Fun fact handwriting – Wednesday

Today is Wednesday the 15th of September 2021.

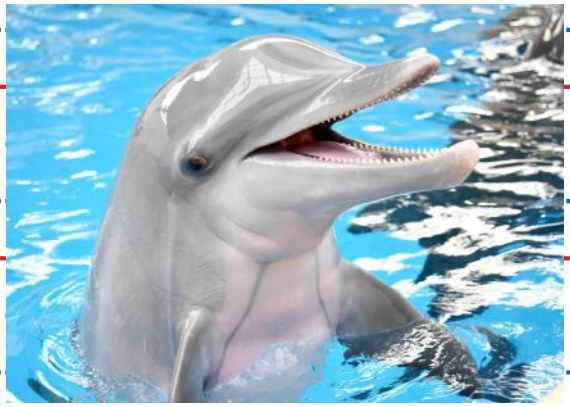

Did you know? Half of a dolphin's brain goes to sleep and the other half stays awake.

Self-assessing my handwriting

I had both feet flat on the floor

I sat up straight with a tall back

I used my neatest handwriting

JEM'S Bright BUTTONS

Fun fact handwriting – Thursday

Today is Thursday the 16th of September 2021.

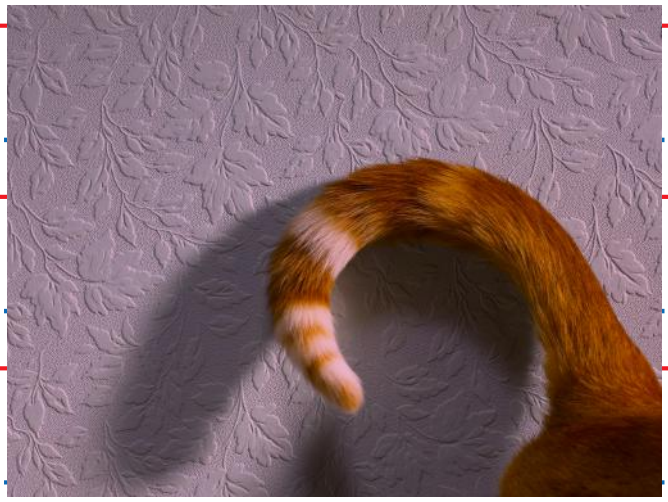

Did you know? Nearly 10% of a cat's bones are in its tail.

Self-assessing my handwriting

I had both feet flat on the floor

I sat up straight with a tall back

I used my neatest handwriting

JEM'S Bright BUTTONS

Fun fact handwriting – Friday

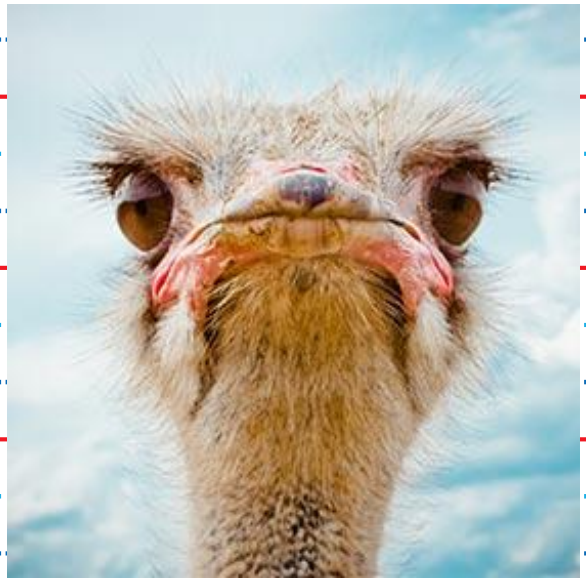

Today is Friday the 17th of September 2021. Did you know? An ostrich's eye is bigger than its brain.

Self-assessing my handwriting

I had both feet flat on the floor

I sat up straight with a tall back

I used my neatest handwriting

JEM'S Bright BUTTONS

Name: _____ Rolling & Writing Silly Sentences Fall Version

Roll the die three times. Each time, write the phrase that matches the number on the die to form a complete sentence on the recording sheet. Continue until you have six complete sentences. Read your sentences to a friend. Draw and color a picture to illustrate two of your sentences.

Roll #1		Roll #2		Roll #3	
●	My friend	●	dropped the orange pumpkin	●	on the yellow school bus.
● ●	The cute little girl	● ●	went to the pumpkin patch	● ●	on my big toe!
● ● ●	The happy boy	● ● ●	was raking colorful leaves	● ● ●	underneath the sofa.
● ● ● ●	The friendly puppy	● ● ● ●	was baking yummy apple pies	● ● ● ●	in my ear.
● ● ● ● ●	My neighbor	● ● ● ● ●	was barking at the kitten	● ● ● ● ●	in the kitchen on Sunday morning.
● ● ● ● ● ●	Grandma	● ● ● ● ● ●	was singing loudly	● ● ● ● ● ●	in the backyard.

©2015 Learning With A Smile

Teach THIS

Teach THIS

Teach THIS

Thursday – independent writing

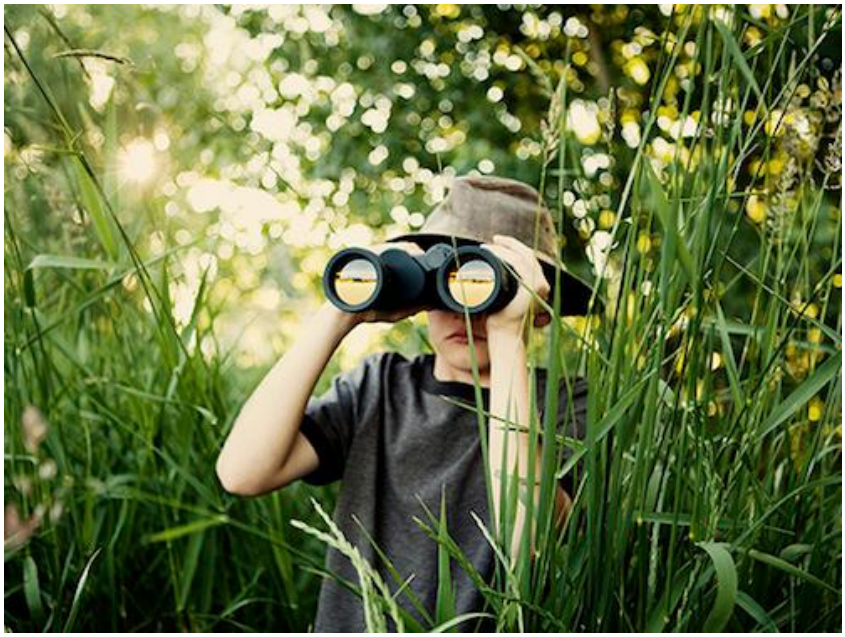

Write 3-5 sentences about what you can see in this picture (think about who, what, where and when)

_____

_____

_____

_____

_____

_____

_____

_____

_____

_____

Sight words review

Daniel - sight words
Week 4–7

individual	places
community	connection
culture	statistics
country	immigrant
heritage	nation

Shayleigh - sight words
Week 4–7

could	played
about	found
people	down
would	were
came	ran

Ethan - sight words
Week 4–7

said	of
there	on
when	that
so	got
had	were

April - sight words
Week 4–7

there	out
were	have
her	then
day	with
his	for

Kaelum - sight words
Week 4–7

called	back
after	going
saw	because
came	out
with	said

Hunter - sight words
Week 4–7

went	there
said	and
was	he
the	she
that	is

Mia - sight words
Week 4–7

there	out
her	are
they	for
with	time
what	back

Chloe - sight words
Week 4–7

there	that
with	found
were	know
one	said
when	shouted

Ben - sight words
Week 4–7

could	do
of	ran
other	from
found	can
asked	played

Stanley - sight words
Week 4–7

were	went
was	with
found	because
came	all
asked	are

Scott - sight words
Week 4–7

other	found
were	really
want	know
where	other
shouted	lived

Sarah - sight words
Week 4–7

was	were
went	for
then	day
there	with
that	me

TJ - sight words
Week 4–7

hours	felt
quickly	cousin
scary	excited
should	arrived
comfortable	happily

Caitlynn - sight words
Week 4–7

their	didn't
were	if
could	found
should	I'm
quickly	started

Jonathan - sight words
Week 4–7

scary	island
community	mountain
indigenous	Torres Strait
creation	subtract
resources	sum

Alex - sight words
Week 4–7

other	I'm
shouted	it's
country	later
quickly	don't
person	ok

ROLLING THE SMALLEST NUMBER GAME

Player 1 _____	**Player 2** _____

ROLLING THE BIGGEST NUMBER GAME

Player 1 _____	**Player 2** _____

Geography lesson 6:

How and why do Aboriginal & Torres Strait Islander Peoples value the environment?

Watch this video and match the words to the meaning.

https://www.inquisitive.com/video/70-elder-bob-randall-video

Kanyini	Caring with unconditional love, with responsibility.
The Granny Law	Taking most of the things from the land you are on.
Bush Living	The land handed down to you by your ancestors.

Colour the Aboriginal and Torres Strait Islander flags in their correct colours.

Aboriginal Flag

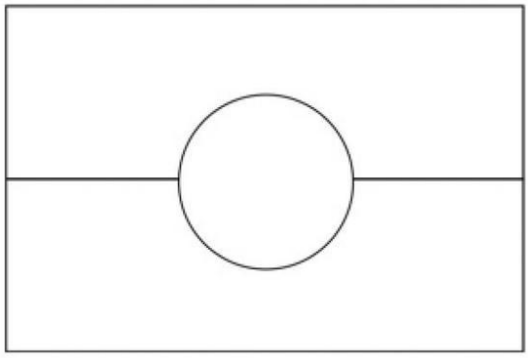

Torres Strait Islander Flag

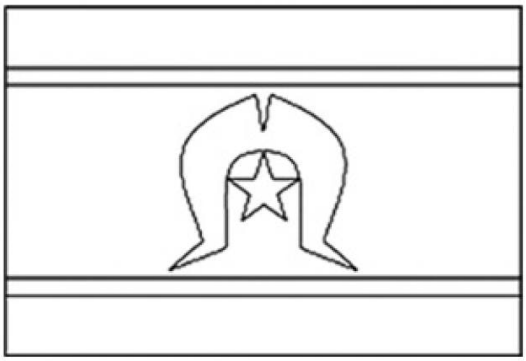

What the colours and symbols mean on the flags?

_____

_____

_____

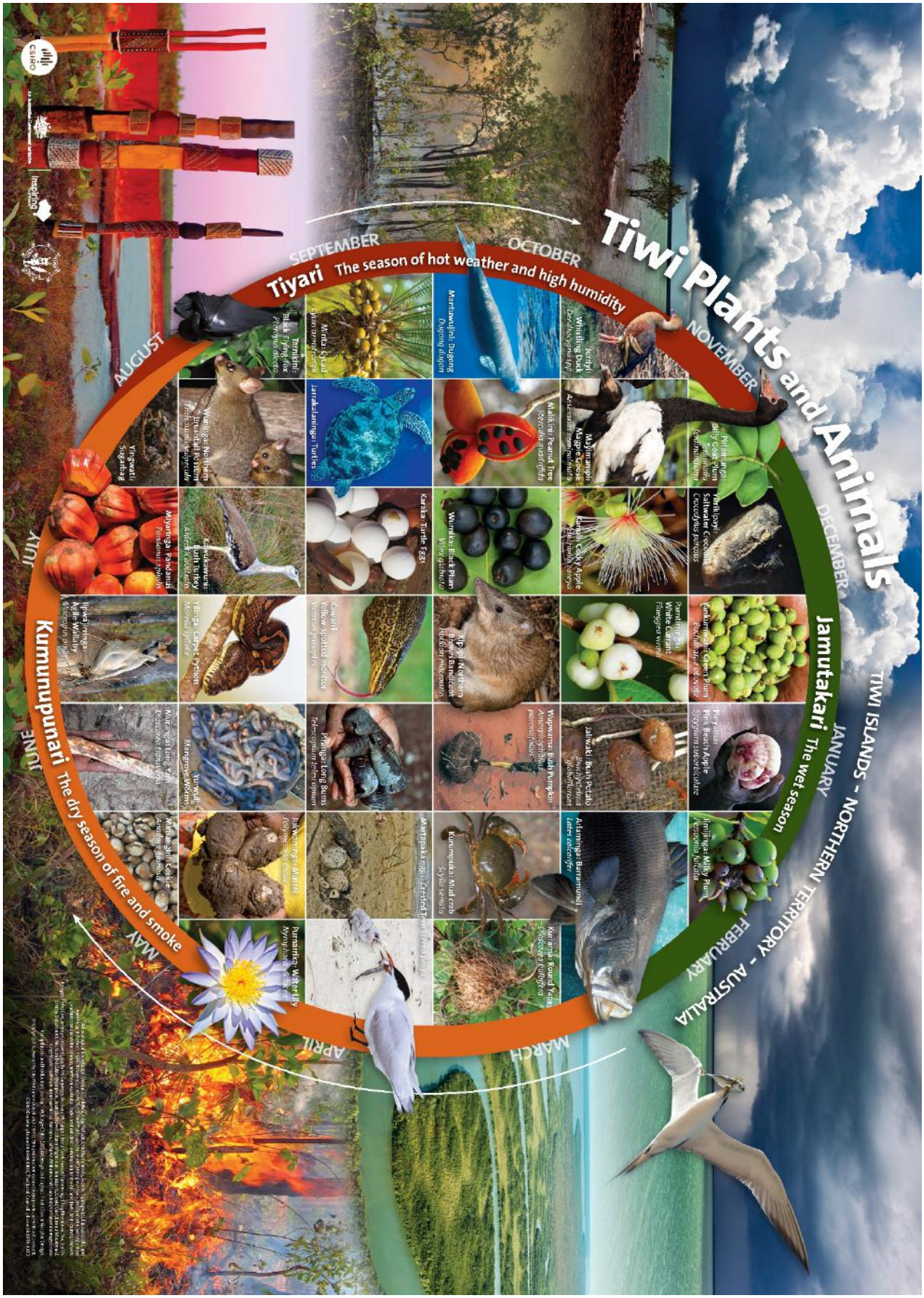

Have a look at the Tiwi plants and animals calendar and answer the following questions.

1. How many seasons are on the Aboriginal calendar? _____

2. What the seasons called?

   _____

   _____

   _____

3. When is the best time for the following items:

   A: Mangrove worms _____

   B: Pink peach apples _____

   C: Peanut tree _____

   D: Northern Brown bandicoot _____