3-6 Green
Remote learning pack
Term 3 Week 3, 2021

Dear 3-6 Green families,

I sincerely appreciate your ongoing efforts to work with your child during remote learning. Once again, the timetable and activities for Week 3 are attached.

iPads have been distributed and most learning activities are to be completed via Seesaw and on internet websites. I kindly ask that you send me photos of your child's work by taking a **photo on Seesaw** and uploading it. Your child knows how to do this so they will be able to post their work independently.

Please ensure you check the school website for updates as the situation unfolds. The school website is https://lethbridpk-p.schools.nsw.gov.au/

Also ensure you visit the **3-6 Green remote learning class page** on the school website to view videos of me teaching the content before your child completes set work. Links to other resources and YouTube videos will be posted on here too. Some activities will also be posted directly on Seesaw.

In your child's learning pack you will have maths resources to assist in completing work. You will also find logins to various accounts such as Wushka and Mathletics.

Attached below is the Seesaw QR code to access Seesaw on your device. Also attached are the instructions for how to sign into the school iPad.

As always, feel free to contact me on Seesaw or via email at daniella.lamas1@det.nsw.edu.au if you have any questions or need further clarification.

Kind regards,

Daniella Lamas

How to log into the Seesaw app

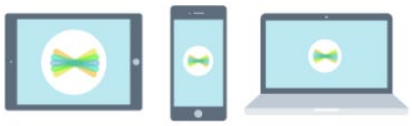

1.

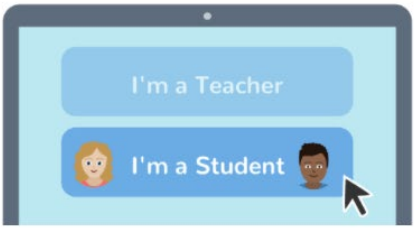

Open the Seesaw Class app on iOS or Android. Or go to app.seesaw.me on any computer in Chrome or Firefox browser.

2. Choose I'm a Student.

3.

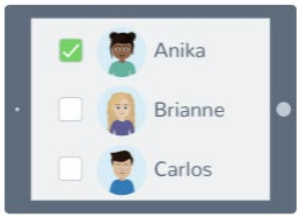

Scan this code using Seesaw's QR code reader or type in the text code.

4. Pick your name

How to connect your iPad to student login at home

1. Find the ‘settings’ application 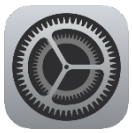

2.

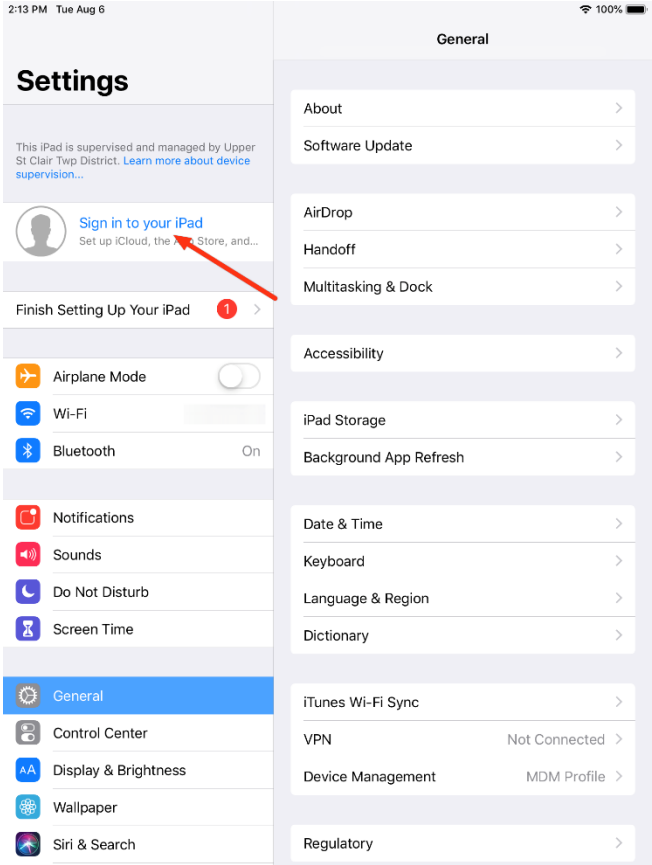

Click ‘sign into your iPad’

3. Sign in with username and password
   (You need your log in details. They have been included in your pack.)

   E.g. Username: iron.man@detnsw
   Password: 36g

3-6 Green remote learning timetable – Term 3, Week 3

TERM 3 WEEK 3	Monday 26th July	Tuesday 27th July	Wednesday 28th July	Thursday 29th July	Friday 30th July
Morning routine 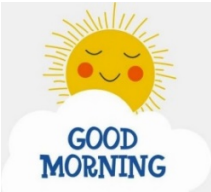 **Remember:** **Links to songs and videos are on the 3-6 Green remote learning page on the school website** **https://lethbridpk-p.schools.nsw.gov.au/**	Good morning 3-6 Green! **- Sing the songs:** * Good Morning Song for Kids * Phonics Song 2 **- What zone are you in today?** Are you in the green, blue, yellow or red zone? **- What is the date today?** Look at the calendar (go to the page with the **July** calendar). What is the day? ____ What is the date? ____ What is the month? ____ What is the year? ____ Say aloud: today is ___ (name of day), the ___ (date) of ___ (month) ___ (year). **- What is the weather today?** Is it sunny, cloudy, rainy, foggy, stormy, hot or cold? - **Sight words practise:** * Oxford Sight Words – Yellow Words 21-30 * Oxford Sight Words – Lime Words 31-40	Good morning 3-6 Green! **- Sing the songs:** * Good Morning Song for Kids * Opposites Song **- What zone are you in today?** Are you in the green, blue, yellow or red zone? **- What is the date today?** Look at the calendar (go to the page with the **July** calendar). What is the day? ____ What is the date? ____ What is the month? ____ What is the year? ____ Say aloud: today is ___ (name of day), the ___ (date) of ___ (month) ___ (year). **- What is the weather today?** Is it sunny, cloudy, rainy, foggy, stormy, hot or cold? - **Sight words practise:** * Oxford Sight Words – Yellow Words 21-30 * Oxford Sight Words – Lime Words 31-40	Good morning 3-6 Green! **- Sing the songs:** * Good Morning Song for Kids * Phonics Song 2 **- What zone are you in today?** Are you in the green, blue, yellow or red zone? **- What is the date today?** Look at the calendar (go to the page with the **July** calendar). What is the day? ____ What is the date? ____ What is the month? ____ What is the year? ____ Say aloud: today is ___ (name of day), the ___ (date) of ___ (month) ___ (year). **- What is the weather today?** Is it sunny, cloudy, rainy, foggy, stormy, hot or cold? - **Sight words practise:** * Oxford Sight Words – Yellow Words 21-30 * Oxford Sight Words – Lime Words 31-40	Good morning 3-6 Green! **- Sing the songs:** * Good Morning Song for Kids * Opposites Song **- What zone are you in today?** Are you in the green, blue, yellow or red zone? **- What is the date today?** Look at the calendar (go to the page with the **July** calendar). What is the day? ____ What is the date? ____ What is the month? ____ What is the year? ____ Say aloud: today is ___ (name of day), the ___ (date) of ___ (month) ___ (year). **- What is the weather today?** Is it sunny, cloudy, rainy, foggy, stormy, hot or cold? - **Sight words practise:** * Oxford Sight Words – Yellow Words 21-30 * Oxford Sight Words – Lime Words 31-40	Good morning 3-6 Green! **- Sing the songs:** * Good Morning Song for Kids * Phonics Song 2 **- What zone are you in today?** Are you in the green, blue, yellow or red zone? **- What is the date today?** Look at the calendar (go to the page with the **July** calendar). What is the day? ____ What is the date? ____ What is the month? ____ What is the year? ____ Say aloud: today is ___ (name of day), the ___ (date) of ___ (month) ___ (year). **- What is the weather today?** Is it sunny, cloudy, rainy, foggy, stormy, hot or cold? - **Sight words practise:** * Oxford Sight Words – Yellow Words 21-30 * Oxford Sight Words – Lime Words 31-40
English – reading 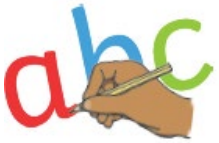 	**Wushka:** Click the Wushka app on your iPad or sign into the Wushka website on your device. Go to **https://wushka.com.au** Choose and read **ONE (1)** of the books assigned to you. wushka	**EpicBooks:** Sign into the EpicBooks website on your device. Go to **www.getepic.com/students** The class code to sign in is **ric1039**. Read your choice of book for 10 minutes. epic!	**Wushka:** Sign into the Wushka website on your device or click the Wushka app on your iPad. Go to **https://wushka.com.au** Choose **ONE (1)** of the books allocated to you. wushka	**EpicBooks:** Sign into the EpicBooks website on your device. Go to **www.getepic.com/students** The class code to sign in is **ric1039**. Read your choice of book for 10 minutes. epic!	**Wushka:** Sign into the Wushka website on your device or click the Wushka app on your iPad. Go to **https://wushka.com.au** Choose **ONE (1)** of the books allocated to you. wushka

English – spelling

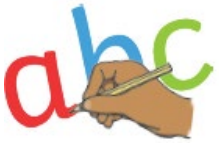

Spelling words:
Get your **word sort** from your pack.

Go to the **school website** and find your **word work video** from Mrs Moon:
* Word work – Hunter
* Word work – Sarah
* Word work – April
* Word work – Alex, Caitlynn, Stanley, Mia, Ben, Kaelum and Ethan
* Word work – Shayleigh and Daniel
* Word work – Jonathan
* Word work – Chloe
* Word work – Scott and TJ

Listen to Mrs Moon read the words. Watch Mrs Moon cut up her words and sort them.

Your turn –

1) Sort your words and take a photo for Seesaw

2)

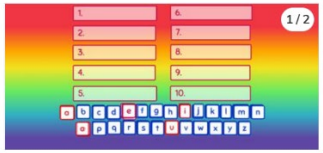

Use the letter tiles to build your words – Magnetic Spelling

3) Read your words

Boggle:
Go to the page called **BOGGLE – Tuesday.** How many words can you make? Write them. Take a and post it on Seesaw.

T	Y	E	O
U	Y	S	P
M	P	A	N
G	J	I	I

Spelling words:
Get your **word sort** from your pack.

Go to the **school website** and find your **word work video** from Mrs Moon:
* Word work – Hunter
* Word work – Sarah
* Word work – April
* Word work – Alex, Caitlynn, Stanley, Mia, Ben, Kaelum and Ethan
* Word work – Shayleigh and Daniel
* Word work – Jonathan
* Word work – Chloe
* Word work – Scott and TJ

Listen to Mrs Moon read the words. Watch Mrs Moon cut up her words and sort them.

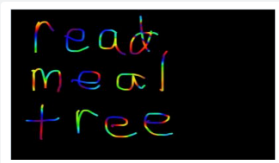

Your turn –

1) Sort your words and take a photo for Seesaw

2) Write your words on Seesaw – Scratch Art Spelling

3) Read your words

Boggle:
Go to the page called **BOGGLE – Thursday.** How many words can you make? Write them. Take a and post it on Seesaw.

S	H	A	L
H	E	W	I
N	T	R	L
A	H	G	E

Spelling words:
Get your **word sort** from your pack.

Go to the **school website** and find your **word work video** from Mrs Moon:
* Word work – Hunter
* Word work – Sarah
* Word work – April
* Word work – Alex, Caitlynn, Stanley, Mia, Ben, Kaelum and Ethan
* Word work – Shayleigh and Daniel
* Word work – Jonathan
* Word work – Chloe
* Word work – Scott and TJ

Listen to Mrs Moon read the words. Watch Mrs Moon cut up her words and sort them.

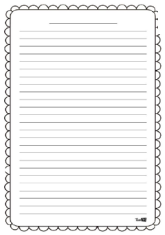

Your turn –

1) Read your words

2) Sort your words like Mrs Moon and take a photo for Seesaw

3) Write your words on the lined paper and take a photo for Seesaw

English – handwriting 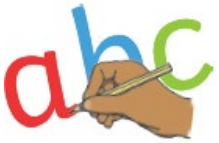	**Letter i and h handwriting:** Go to the **school website**. Find the video called **handwriting - letters i and h**. Watch Miss Lamas carefully trace and write the letters. Go to the **i and h handwriting** page. Practise tracing and writing the letters i and h. Then move onto the sentence and number 4. Remember to sit straight, keep your flat feet on the floor and take a break when your hand is feeling tired. Take a and post it on Seesaw. 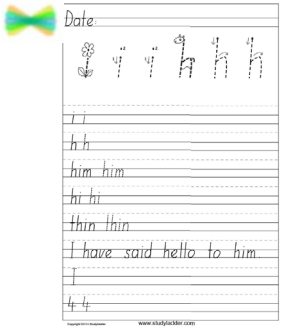 Date: i i i h h h i i h h him him hi hi thin thin I have said hello to him I 4 4	**Letter k and i handwriting:** Go to the **school website**. Find the video called **handwriting - letters k and i**. Watch Miss Lamas carefully trace and write the letters. Go to the **k and i handwriting** page. Practise tracing and writing the letters k and i. Then move onto the sentence and number 5. Remember to sit straight, keep your flat feet on the floor and take a break when your hand is feeling tired. Take a and post it on Seesaw. 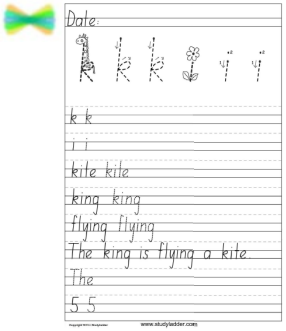 Date: k k k i i i k k i i kite kite king king flying flying The king is flying a kite The 5 5	**Letter l and t handwriting:** Go to the **school website**. Find the video called **handwriting - letters l and t**. Watch Miss Lamas carefully trace and write the letters. Go to the **l and t handwriting** page. Practise tracing and writing the letters l and t. Then move onto the sentence and numbers 1 and 7. Sit straight, keep your flat feet on the floor and take a break when your hand is feeling tired. Take a and post it on Seesaw. 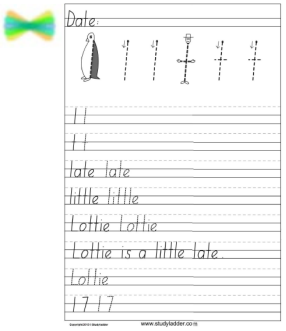 Date: l l l t t t l l t t late late little little Lottie Lottie Lottie is a little late Lottie 1 7 1 7	**Letter n, h and k handwriting:** Go to the **school website**. Find the video called **handwriting - letters n, h and k**. Watch Miss Lamas carefully trace and write the letters. Go to the **n, h and k handwriting** page. Practise tracing and writing the letters n, h and k. Then move onto the sentence and number 3. Sit straight, keep your flat feet on the floor and take a break when your hand is feeling tired. Take a and post it on Seesaw. 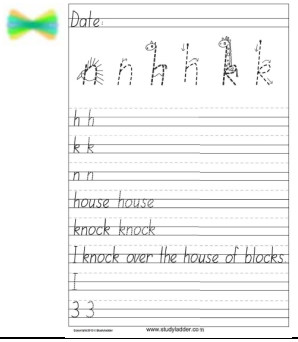 Date: n n h h k k h h k k n n house house knock knock I knock over the house of blocks. I 3 3	**Letter r and n handwriting:** Go to the **school website**. Find the video called **handwriting - letters r and n**. Watch Miss Lamas carefully trace and write the letters. Go to the **r and n handwriting** page. Practise tracing and writing the letters r and n. Then move onto the sentence and number 2. Remember to sit straight, keep your flat feet on the floor and take a break when your hand is feeling tired. Take a and post it on Seesaw. 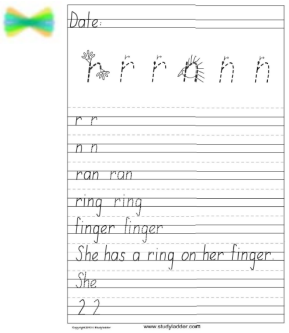 Date: r r r n n n r r n n ran ran ring ring finger finger She has a ring on her finger She 2 2
Brain break 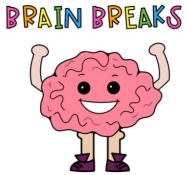 	Go to the **school website**. Choose **TWO (2)** Go Noodle videos to get your heart pumping! GoNoodle	Go to the **school website**. Choose **TWO (2)** Go Noodle videos to get your heart pumping! GoNoodle	Go to the **school website**. Choose **TWO (2)** Go Noodle videos to get your heart pumping! GoNoodle	Go to the **school website**. Choose **TWO (2)** Go Noodle videos to get your heart pumping! GoNoodle	Go to the **school website**. Choose **TWO (2)** Go Noodle videos to get your heart pumping! GoNoodle
English – writing	**Roll a silly sentence:** Go to the **school website**. Watch the video called **roll a silly sentence**. Watch how Mrs Moon builds her sentence.	**Independent writing:** Go to the **school website**. Watch the video called **how to use voice to text**. 1. Use **voice to text** on your iPad to record your sentence.	**Roll a silly sentence:** Go to the **school website**. Watch the video called **roll a silly sentence**. Watch how Mrs Moon builds her sentence.	**Independent writing:** Go to the **school website**. Watch the video called **how to use voice to text**. 1. Use **voice to text** on your iPad to record your sentence.	**Roll a silly sentence:** Go to the **school website**. Watch the video called **roll a silly sentence**. Watch how Mrs Moon builds her sentence.

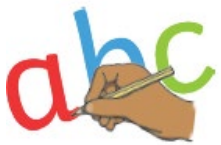

Go to the page called **Roll a Silly Sentence**. Roll the dice in your pack and use the numbers to help you build your sentence. Write 5 sentences on the lined paper. E.g. I rolled the numbers 1, 6, 6 and 3. My sentence is: My teacher popped a balloon in the car at lunch time.
Take a and post it on Seesaw.

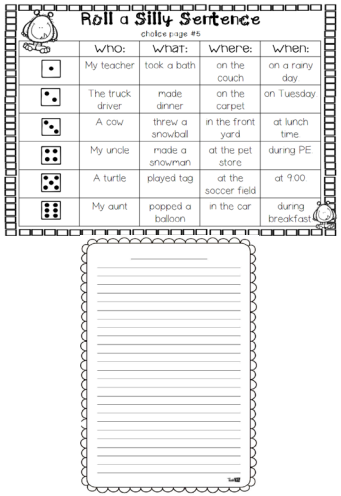

Roll a Silly Sentence
choice page #5

	who:	what:	where:	when:
⚀	My teacher	took a bath	on the couch	on a rainy day
⚁	The truck driver	made dinner	on the carpet	on Tuesday
⚂	A cow	threw a snowball	in the front yard	at lunch time
⚃	My uncle	made a snowman	at the pet store	during PE
⚄	A turtle	played tag	at the soccer field	at 9:00
⚅	My aunt	popped a balloon	in the car	during breakfast

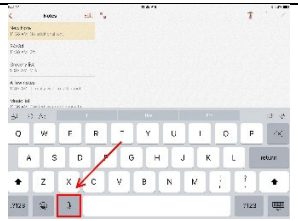

2. Copy your sentence and write it on the lined paper.

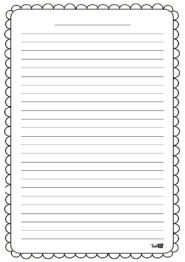

Hunter, Sarah, April:
What did you do on the weekend?
Record and write 2 sentences.

Chloe, Stanley, Mia, Ethan, Ben, Kaelum, Shayleigh, Alex, Scott and Caitlynn:
What did you do on the weekend?
Record and write 3 sentences.

TJ, Jonathan and Daniel:
What did you do on the weekend?
Record and write 4 sentences. Use joining words like 'and' and 'because'.

Go to the **school website**. Watch the video called **self-assessing my writing**. Check your work just like Miss Lamas. Do you have a capital

Go to the page called **Roll a Silly Sentence**. Roll the dice in your pack and use the numbers to help you build your sentence. Write 5 sentences on the lined paper. E.g. I rolled the numbers 1, 6, 6 and 3. My sentence is: My teacher popped a balloon in the car at lunch time.
Take a and post it on Seesaw.

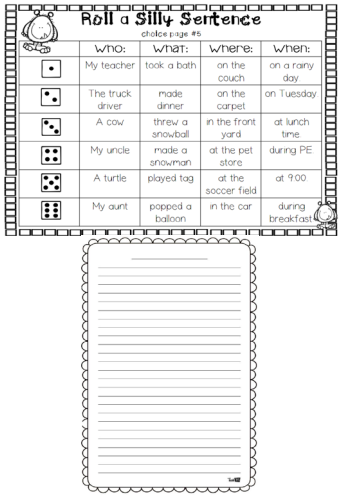

Roll a Silly Sentence
choice page #5

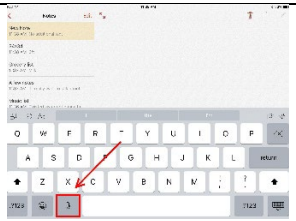

	who:	what:	where:	when:
⚀	My teacher	took a bath	on the couch	on a rainy day
⚁	The truck driver	made dinner	on the carpet	on Tuesday
⚂	A cow	threw a snowball	in the front yard	at lunch time
⚃	My uncle	made a snowman	at the pet store	during PE
⚄	A turtle	played tag	at the soccer field	at 9:00
⚅	My aunt	popped a balloon	in the car	during breakfast

2.

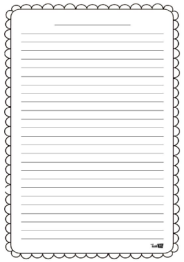

Copy your sentence and write it on the lined paper.

Hunter, Sarah, April:
What is your favourite game/ toy? Describe it. Why do you like it?
Record and write 2 sentences.

Chloe, Stanley, Mia, Ethan, Ben, Kaelum, Shayleigh, Alex, Scott and Caitlynn:
What is your favourite game/ toy? Describe it. Why do you like it?
Record and write 3 sentences.

TJ, Jonathan and Daniel:
What is your favourite game/ toy? Describe it. Why do you like it?
Record and write 4 sentences. Use joining words like 'and' and 'because'.

Go to the **school website**. Watch the video called **self-assessing my writing**. Check

Go to the page called **Roll a Silly Sentence**. Roll the dice in your pack and use the numbers to help you build your sentence. Write 5 sentences on the lined paper. E.g. I rolled the numbers 1, 6, 6 and 3. My sentence is: My teacher popped a balloon in the car at lunch time.
Take a and post it on Seesaw.

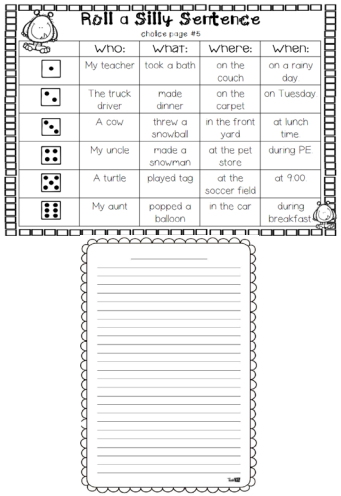

Roll a Silly Sentence
choice page #5

	who:	what:	where:	when:
⚀	My teacher	took a bath	on the couch	on a rainy day
⚁	The truck driver	made dinner	on the carpet	on Tuesday
⚂	A cow	threw a snowball	in the front yard	at lunch time
⚃	My uncle	made a snowman	at the pet store	during PE
⚄	A turtle	played tag	at the soccer field	at 9:00
⚅	My aunt	popped a balloon	in the car	during breakfast

		letter, finger space and full stop? Take a and post it on Seesaw.		your work just like Miss Lamas. Do you have a capital letter, finger space and full stop? Take a and post it on Seesaw.	
English – sight words 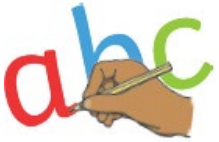	**Board game:** Go to the **school website**. Watch the video called **unicorn race**. Listen to Mrs Moon reading the words before you play the game. Go to the page called **Unicorn Race**. Use the dice in your pack. Roll the dice, move the spaces, read the word, spell the word, write the word on the unicorn race sheet. Take a and post it on Seesaw. 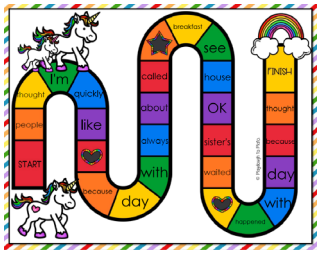	**Online sight word game:** Click on your **sight word game** link in Seesaw. Hunter, Sarah, April, Chloe, Stanley, Mia, Ethan, Ben, Kaelum and Shayleigh: **Matching sight words** 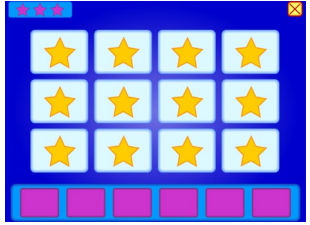 Scott, Alex, Caitlynn, TJ, Jonathan and Daniel: **Kitten Hop** 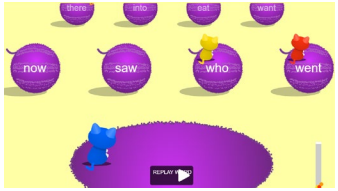	**Board game:** Go to the **school website**. Watch the video called **unicorn race**. Listen to Mrs Moon reading the words before you play the game. Go to the page called **Unicorn Race**. Use the dice in your pack. Roll the dice, move the spaces, read the word, spell the word, write the word on the unicorn race sheet. Take a and post it on Seesaw. 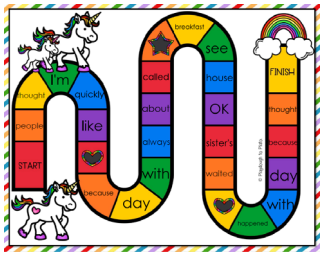	**Online sight word game:** Click on your **sight word game** link in Seesaw. Hunter, Sarah, April, Chloe, Stanley, Mia, Ethan, Ben, Kaelum and Shayleigh: **Matching sight words** 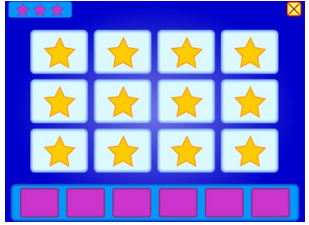 Scott, Alex, Caitlynn, TJ, Jonathan and Daniel: **Kitten Hop** 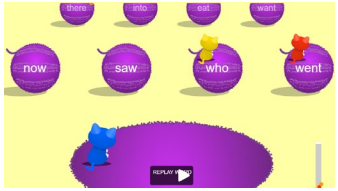	**Board game:** Go to the **school website**. Watch the video called **unicorn race**. Listen to Mrs Moon reading the words before you play the game. Go to the page called **Unicorn Race**. Use the dice in your pack. Roll the dice, move the spaces, read the word, spell the word, write the word on the unicorn race sheet. Take a and post it on Seesaw. 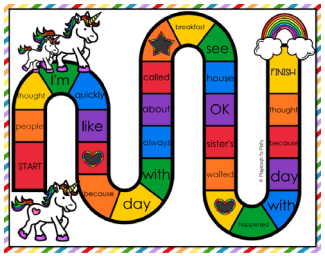
Crunch and Sip 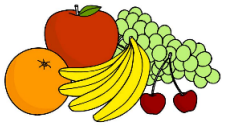	Eat fruit or vegetables. Drink a cup of water. Choose a story from Storyline Online to listen to as you eat. Storyline Online	Eat fruit or vegetables. Drink a cup of water. Listen to Mrs Moon read the story **Great Galloping Galoot** on Seesaw. Seesaw	Eat fruit or vegetables. Drink a cup of water. Choose a story from Storyline Online to listen to as you eat. Storyline Online	Eat fruit or vegetables. Drink a cup of water. Listen to Mrs Moon read the story **I Wish I Had a Dinosaur** on Seesaw. Seesaw	Eat fruit or vegetables. Drink a cup of water. Choose a story from Storyline Online to listen to as you eat. Storyline Online

Mathematics - number					
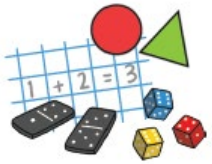	Go to the **school website**. Choose **ONE (1) Numberock video** to sing along to: **Skip counting by 2s** or **Skip counting by 3s** 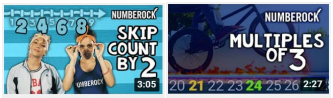 Skip Counting by 2 Song | For 1st Grade & 2nd Grade... Skip Counting By 3 Song | The 3 Times Tables Song... **Number game:** Go to the **school website**. Watch the video called **rolling the biggest number**. Watch Miss Lamas play the game before you play with someone. Grab your **two dice** 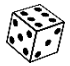 from your pack. Choose someone to play with. Roll the dice and arrange the numbers to make the biggest number possible. Record your number on the paper called **rolling the biggest number game - Monday**. It is your partner's turn now. Who made the biggest number? Circle it. That player gets a point. 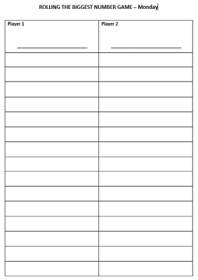 Take a 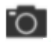 and post it on Seesaw. 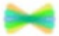	**Number warm up:** Hunter, April, Mia, Ethan, Shayleigh, Caitlynn, Sarah: **Number find and match game.** Grab your **1-20 number cards** from your pack. Go to the **school website**. Watch the video called **number find and match**. Watch Miss Lamas play the game before you play with someone. Remember: 1. Spread the numbers 1-20 on the table. 2. Ask someone to call out a number. 3. Find the number and match it with that many counters. E.g. 6 is called out. Find the number 6. Put 6 counters on the card. Repeat. Take a 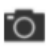 and post it on Seesaw. 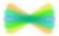 Alex, Daniel, Chloe, Ben, Kaelum, Stanley, Scott, TJ, Jonathan: **Number sequence game.** Grab your **1-30 number cards** from your pack. Go to the **school website**. Watch the video called **number sequence**. Watch	Go to the **school website**. Choose **ONE (1) Numberock video** to sing along to: **Skip counting by 2s** or **7 times tables song** 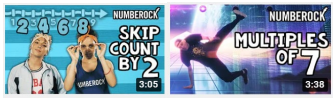 Skip Counting by 2 Song | For 1st Grade & 2nd Grade... 7 Times Table Song | Skip Counting by 7 Song with... **Number game:** Go to the **school website**. Watch the video called **rolling the biggest number**. Watch Miss Lamas play the game before you play with someone. Grab your **two dice** 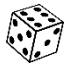 from your pack. Choose someone to play with. Roll the dice and arrange the numbers to make the biggest number possible. Record your number on the paper called **rolling the biggest number game - Wednesday**. It is your partner's turn now. Who made the biggest number? Circle it. That player gets a point. 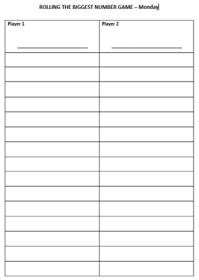 Take a 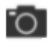 and post it on Seesaw. 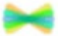	**Number warm up:** Hunter, April, Mia, Ethan, Shayleigh, Caitlynn, Sarah: **Number find and match game.** Grab your **1-20 number cards** from your pack. Go to the **school website**. Watch the video called **number find and match**. Watch Miss Lamas play the game before you play with someone. Remember: 1. Spread the numbers 1-20 on the table. 2. Ask someone to call out a number. 3. Find the number and match it with that many counters. E.g. 14 is called out. Find the number 14. Put 14 counters on the card. Repeat. Take a 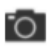 and post it on Seesaw. 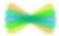 Alex, Daniel, Chloe, Ben, Kaelum, Stanley, Scott, TJ, Jonathan: **Number sequence game.** Grab your **1-30 number cards** from your pack. Go to the **school website**. Watch the video called **number sequence**. Watch	Go to the **school website**. Choose **ONE (1) Numberock video** to sing along to: **7 times tables song** or **Skip counting by 3s** 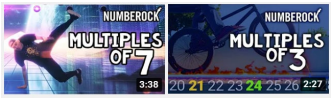 7 Times Table Song | Skip Counting by 7 Song with... Skip Counting By 3 Song | The 3 Times Tables Song... **Number game:** Go to the **school website**. Watch the video called **rolling the biggest number**. Watch Miss Lamas play the game before you play with someone. Grab your **two dice** 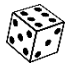 from your pack. Choose someone to play with. Roll the dice and arrange the numbers to make the biggest number possible. Record your number on the paper called **rolling the biggest number game - Friday**. It is your partner's turn now. Who made the biggest number? Circle it. That player gets a point. 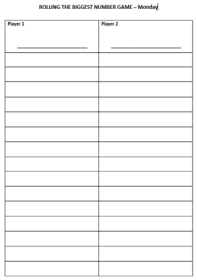 Take a 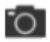 and post it on Seesaw. 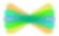

		Miss Lamas play before you have a turn. **Your turn –** Start at 10. Count up by 5s. Start at 30. Count down by 5s. Start at 12. Count up by 2s. Start at 26. Count down by 2s. Take a and post it on Seesaw. **Addition:** Hunter, April, Mia, Ethan, Shayleigh, Caitlynn, Sarah, Alex: **Around the world dice game.** Go to the **school website**. Watch the video called **around the world**. Watch Miss Lamas use the dots on her dice to count on. **Your turn –** Grab your **two dice** from your pack. Roll the dice. Count on from the face with the most amount of dots. How many dots are there altogether? E.g. I rolled 6 dots and 4 dots. I hold up 4 fingers and count on from 6... 7, 8, 9, 10. I have 10 dots altogether. **Addition using a number line:** Daniel, Chloe, Ben, Kaelum, Stanley, Scott, TJ, Jonathan:		Miss Lamas play before you have a turn. **Your turn –** Start at 4. Count up by 5s. Start at 21. Count down by 5s. Start at 13. Count up by 2s. Start at 23. Count down by 2s. Take a and post it on Seesaw. **Addition:** Hunter, April, Mia, Ethan, Shayleigh, Caitlynn, Sarah, Alex: **Around the world dice game.** Go to the **school website**. Watch the video called **around the world**. Watch Miss Lamas use the dots on her dice to count on. **Your turn –** Grab your **two dice** from your pack. Roll the dice. Count on from the face with the most amount of dots. How many dots are there altogether? E.g. I rolled 6 dots and 4 dots. I hold up 4 fingers and count on from 6... 7, 8, 9, 10. I have 10 dots altogether. **Subtraction using a number line:** Daniel, Chloe, Ben, Kaelum, Stanley, Scott, TJ, Jonathan:	

		Number line addition. Go to the **school website**. Watch the video called **addition using a number line**. Watch Miss Lamas use a number line to add numbers together. **Your turn –** Go to the worksheet called **adding on number lines (E).** Use the number lines to help you jump up by 5s to the answer. 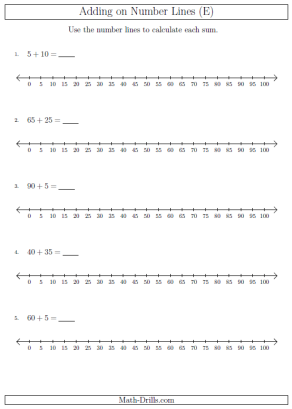 Adding on Number Lines (E) Use the number lines to calculate each sum. 1. 5 + 10 = ___ 2. 65 + 25 = ___ 3. 90 + 5 = ___ 4. 40 + 35 = ___ 5. 60 + 5 = ___ Math-Drills.com Take a and post it on Seesaw.		**Number line subtraction.** Go to the **school website**. Watch the video called **subtraction using a number line**. Watch Miss Lamas use a number line to take away a small number from a big number. **Your turn –** Go to the worksheet called **subtracting on number lines (D).** Use the number lines to help you jump down by 10s to the answer. 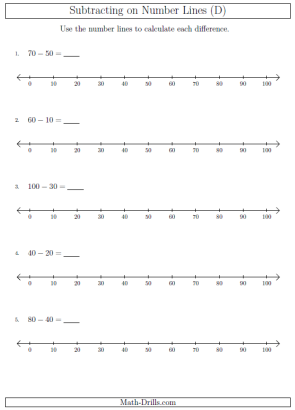 Subtracting on Number Lines (D) Use the number lines to calculate each difference. 1. 70 – 50 = ___ 2. 60 – 10 = ___ 3. 100 – 30 = ___ 4. 40 – 20 = ___ 5. 80 – 40 = ___ Math-Drills.com Take a and post it on Seesaw.	
Brain break 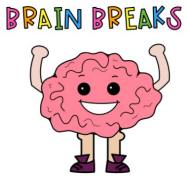 	Go to the **school website**. Choose **TWO (2)** Go Noodle videos to get your heart pumping! GoNoodle	Go to the **school website**. Choose **TWO (2)** Go Noodle videos to get your heart pumping! GoNoodle	Go to the **school website**. Choose **TWO (2)** Go Noodle videos to get your heart pumping! GoNoodle	Go to the **school website**. Choose **TWO (2)** Go Noodle videos to get your heart pumping! GoNoodle	Go to the **school website**. Choose **TWO (2)** Go Noodle videos to get your heart pumping! GoNoodle

Mathematics – measurement	2D shapes:	Data:	2D shapes:	Data:	2D shapes:
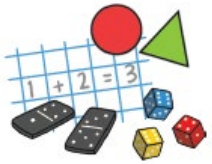	Hunter, April, Mia, Ethan, Shayleigh, Caitlynn, Sarah, Alex: Complete the **2-D shapes** worksheet. 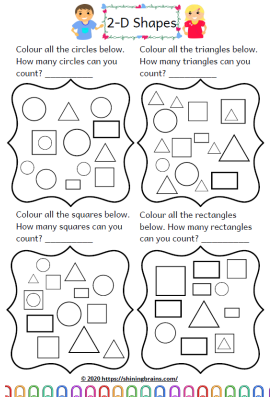 Take a and post it on Seesaw. Daniel, Chloe, Ben, Kaelum, Stanley, Scott, TJ, Jonathan: Complete the **identifying and describing shapes** worksheet. 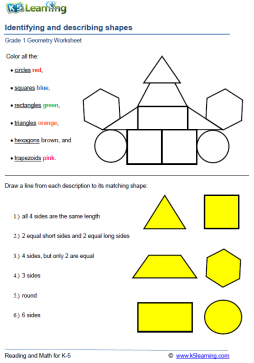 Take a and post it on Seesaw.	Go to the **school website**. Watch the video called **representing data on a graph**. Ask the people in your family what their favourite animal is. They can choose between three animals only: 1. Fish 2. Lion 3. Shark Record their answers as a tally. Draw a graph to show this information on the **grid paper**. Remember your title and labels. Remember to put one circle in each box. 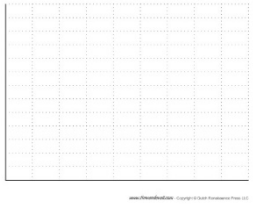 Take a and post it on Seesaw.	Play the online game **Adventure Man Dungeon Dash – 2D shapes**. Find matching shapes to progress through the levels. Make sure you choose the **2D shape** challenge. 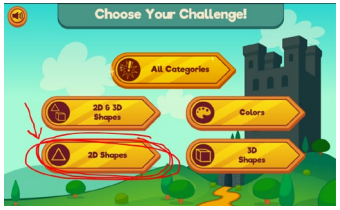 Take a screenshot and post it on Seesaw.	Go to the **school website**. Watch the video called **representing data on a graph**. Ask the people in your family what their favourite food is. They can choose between three options only: 1. Sandwich 2. Hot dog 3. Nachos Record their answers as a tally. Draw a graph to show this information on the **grid paper**. Remember your title and labels. Remember to put one circle in each box. 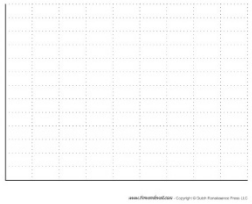 Take a and post it on Seesaw.	Make your own **shape monster.** See the example of a shape monster below. Make your monster however you like. 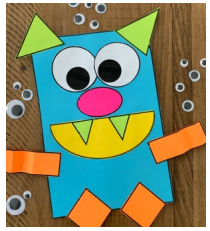 1. Cut out the shapes on the shapes page. 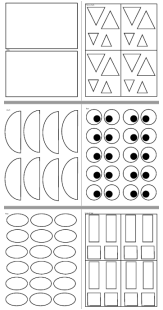 2. Build your shape monster. 3. Count your shapes. 4. Write how many shapes you used to make your monster on the **my shape monster** page. E.g. I used 3 triangles. 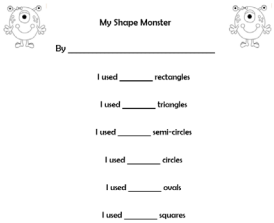 Take and post it on Seesaw.

JULY

SUNDAY	MONDAY	TUESDAY	WEDNESDAY	THURSDAY	FRIDAY	SATURDAY
				1	2	3
4	5	6	7	8	9	10
11	12	13	14	15	16	17
18	19	20	21	22	23	24
25	26	27	28	29	30	31

©WooJr.com 2020, All Rights Reserved

BOGGLE – Tuesday

T	Y	E	O
U	Y	S	P
M	P	A	N
G	J	I	I

_____ _____ _____

_____ _____ _____

_____ _____ _____

_____ _____ _____

_____ _____ _____

_____ _____ _____

_____ _____ _____

_____ _____ _____

BOGGLE – Thursday

S	H	A	L
H	E	W	I
N	T	R	L
A	H	G	E

_____ _____ _____

_____ _____ _____

_____ _____ _____

_____ _____ _____

_____ _____ _____

_____ _____ _____

_____ _____ _____

_____ _____ _____

Teach THIS

Date:

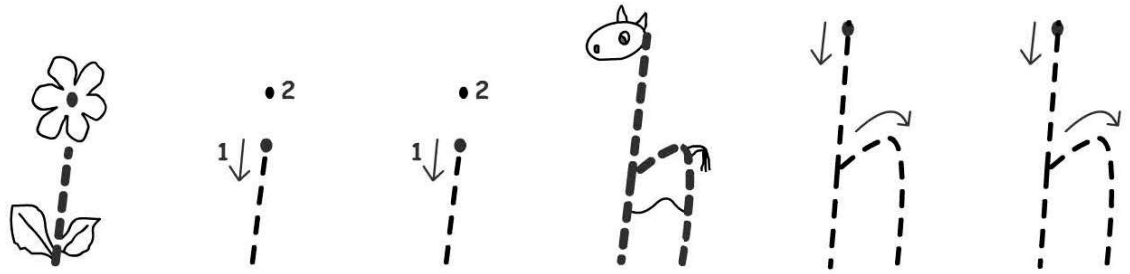

i i

h h

him him

hi hi

thin thin

I have said hello to him.

I

4 4

Copyright 2013 © Studyladder

Date:

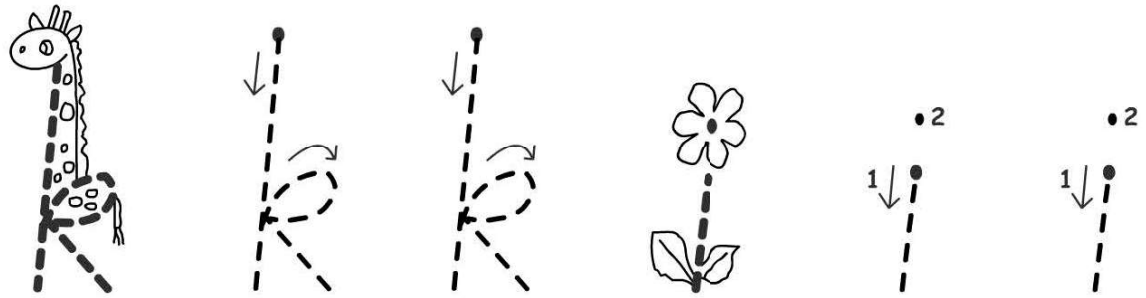

k k

i i

kite kite

king king

flying flying

The king is flying a kite.

The

5 5

Copyright 2013 © Studyladder

Date:

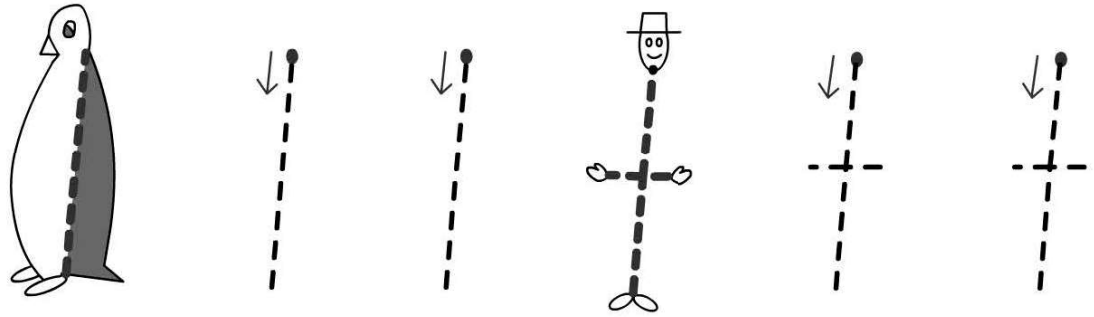

l l

t t

late late

little little

Lottie Lottie

Lottie is a little late.

Lottie

17 17

Copyright 2013 © Studyladder

Date:

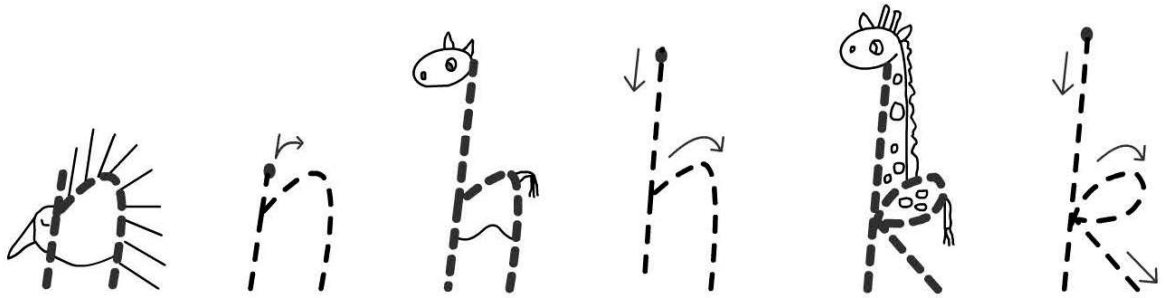

h h

k k

n n

house house

knock knock

I knock over the house of blocks.

I

3 3

Copyright 2013 © Studyladder

Date:

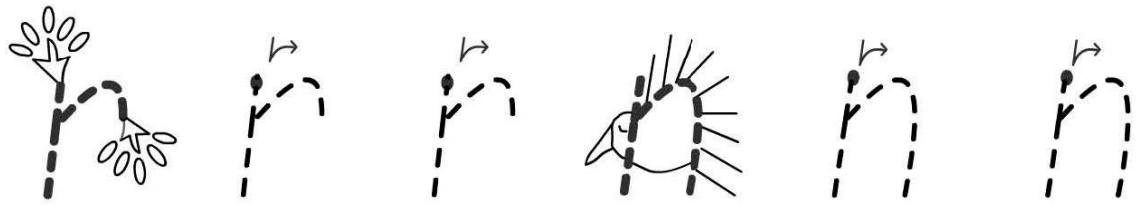

r r

n n

ran ran

ring ring

finger finger

She has a ring on her finger.

She

22

Copyright 2013 © Studyladder

Roll a Silly Sentence

choice page #5

	Who:	What:	Where:	When:
●	My teacher	took a bath	on the couch	on a rainy day.
● ●	The truck driver	made dinner	on the carpet	on Tuesday.
● ● ●	A cow	threw a snowball	in the front yard	at lunch time.
● ● ● ●	My uncle	made a snowman	at the pet store	during PE.
● ● ● ● ●	A turtle	played tag	at the soccer field	at 9:00.
● ● ● ● ● ●	My aunt	popped a balloon	in the car	during breakfast.

Teach THIS

Teach THIS

Teach THIS

Teach THIS

Teach THIS

unicorn race

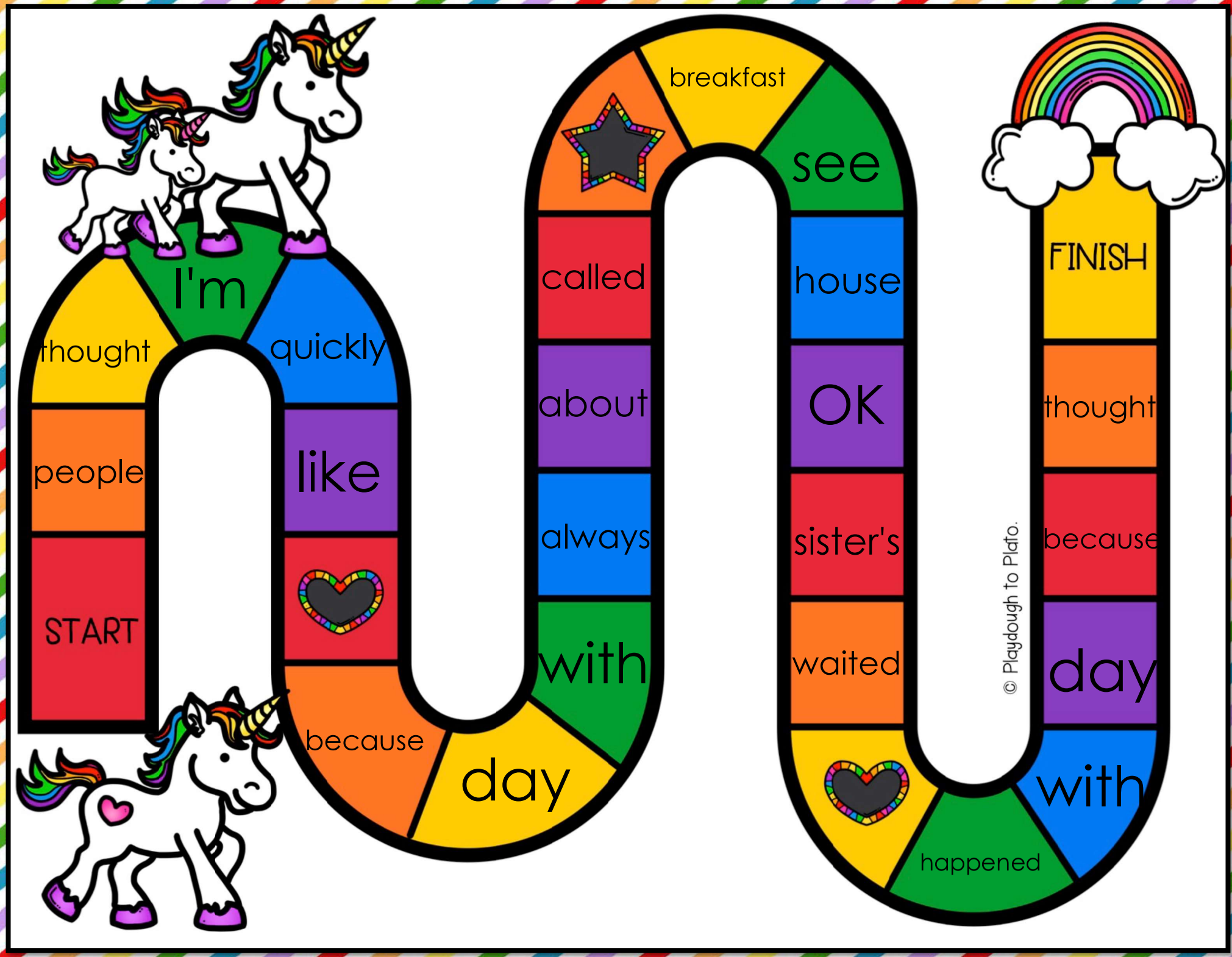

Directions: Print the game on cardstock and laminate if you'll be using it in a classroom.

Give every pair of students a board and a die.

Give each player a record sheet and a playing piece (a LEGO, coin, pom pom, gumdrop...anything).

The first player rolls the die and moves that many spaces on the board. If she lands on a word, she reads it out loud, then spells it out loud, and writes it on her record sheet. (Her partner writes it on his sheet too.)

If Player One lands on a heart or star, she loses her next turn.

Players take turns rolling, reading, spelling and writing words until someone reaches the rainbow and is declared the winner.

Students clear the game board and play again. They continue until all of the spots on their record sheets are filled.

START
people
thought
I'm
quickly
like
because
day
with
always
about
called
breakfast
see
house
OK
sister's
waited
happened
with
day
because
thought
FINISH
© Playdough to Plato.

Name _____

unicorn race

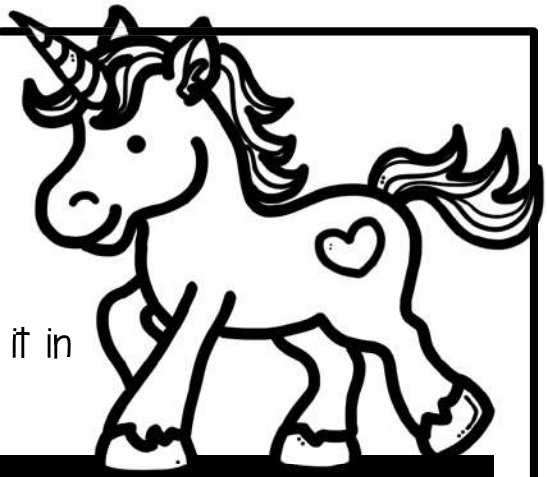

Each time you and your partner land on a word, write it in the correct column below.

PLAYER ONE	PLAYER TWO

© Playdough to Plato.

Name _____

unicorn race

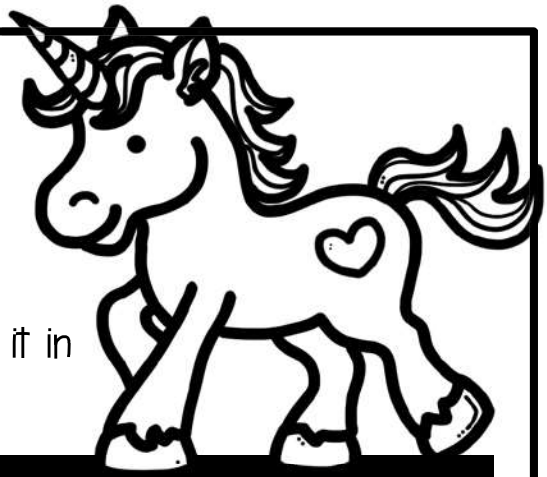

Each time you and your partner land on a word, write it in the correct column below.

PLAYER ONE	PLAYER TWO

© Playdough to Plato.

Name _____

unicorn race

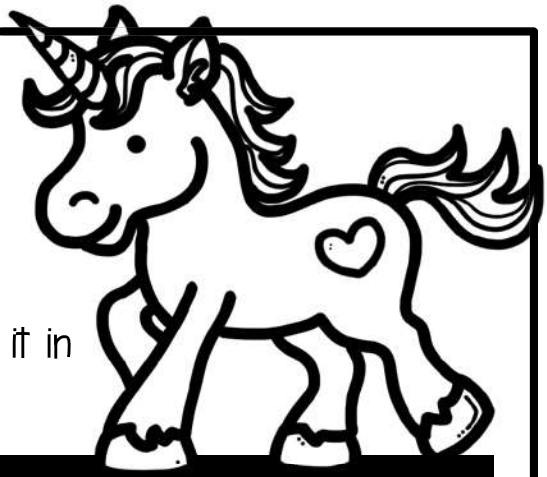

Each time you and your partner land on a word, write it in the correct column below.

PLAYER ONE	PLAYER TWO

© Playdough to Plato.

ROLLING THE BIGGEST NUMBER GAME – Monday

Player 1 _____	**Player 2** _____

ROLLING THE BIGGEST NUMBER GAME – Wednesday

Player 1 _____	Player 2 _____

ROLLING THE BIGGEST NUMBER GAME – Friday

Player 1 _____	Player 2 _____

Adding on Number Lines (E)

Use the number lines to calculate each sum.

1.

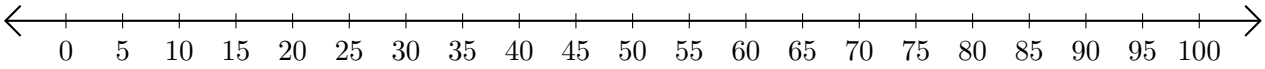

$5 + 10 =$ ____

2.

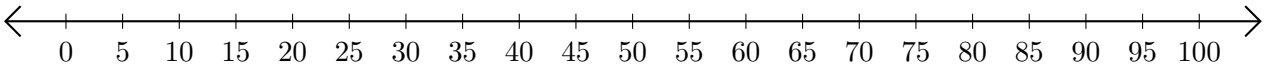

$65 + 25 =$ ____

3.

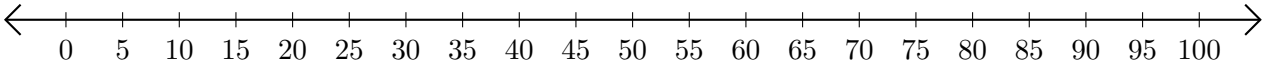

$90 + 5 =$ ____

4.

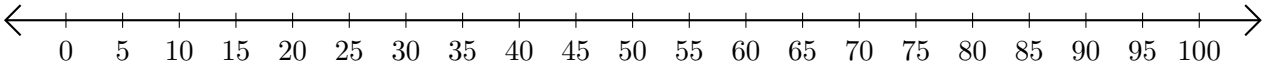

$40 + 35 =$ ____

5.

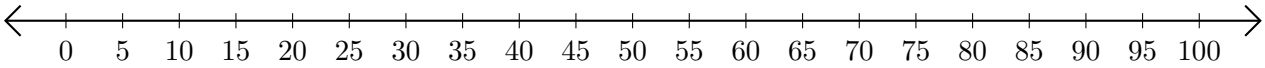

$60 + 5 =$ ____

Subtracting on Number Lines (D)

Use the number lines to calculate each difference.

1.

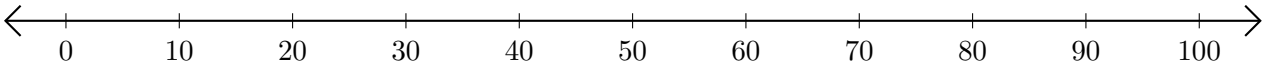

$70 - 50 =$ ____

2.

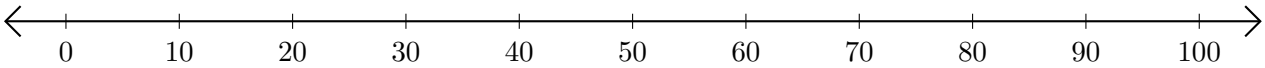

$60 - 10 =$ ____

3.

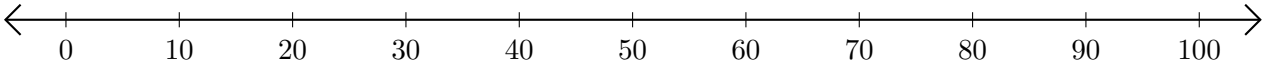

$100 - 30 =$ ____

4.

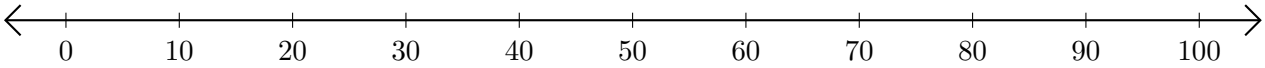

$40 - 20 =$ ____

5.

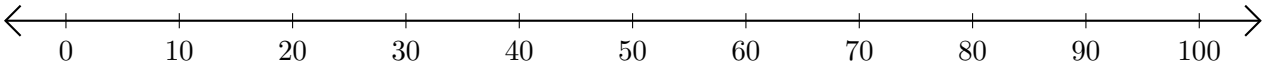

$80 - 40 =$ ____

2-D Shapes

Colour all the circles below. How many circles can you count? _____

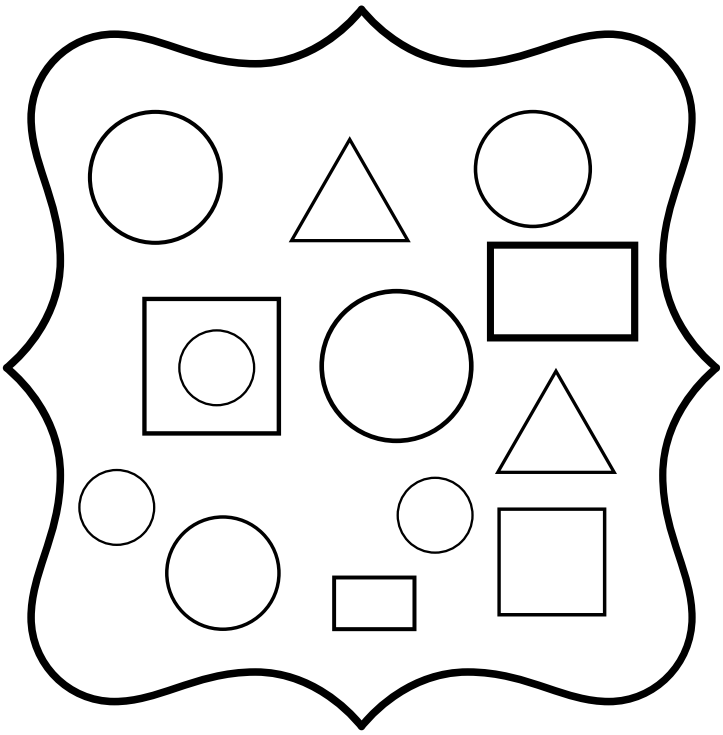

Colour all the triangles below. How many triangles can you count? _____

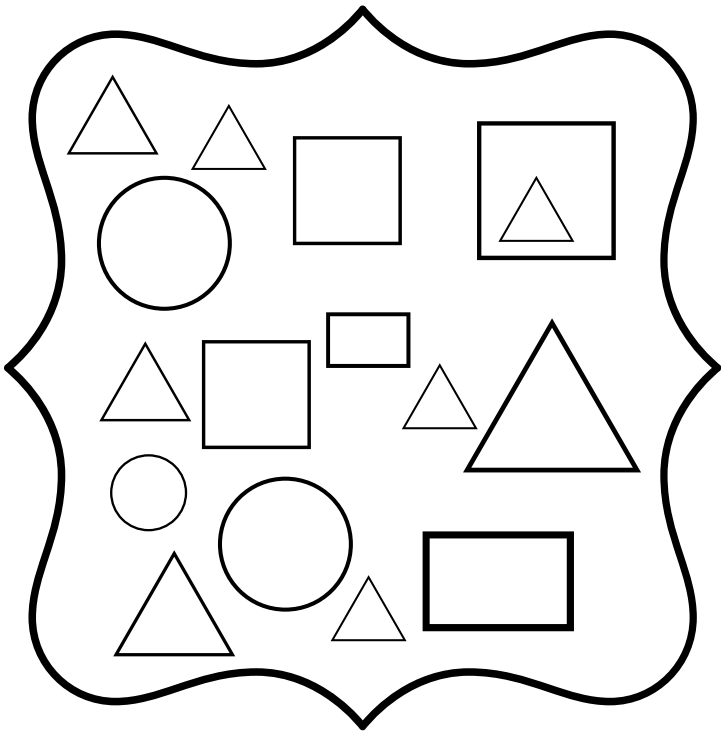

Colour all the squares below. How many squares can you count? _____

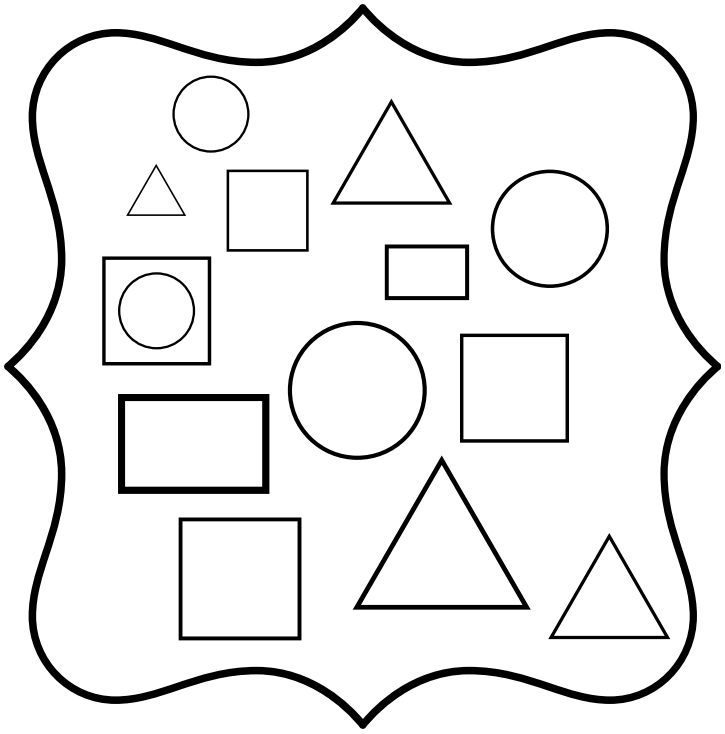

Colour all the rectangles below. How many rectangles can you count? _____

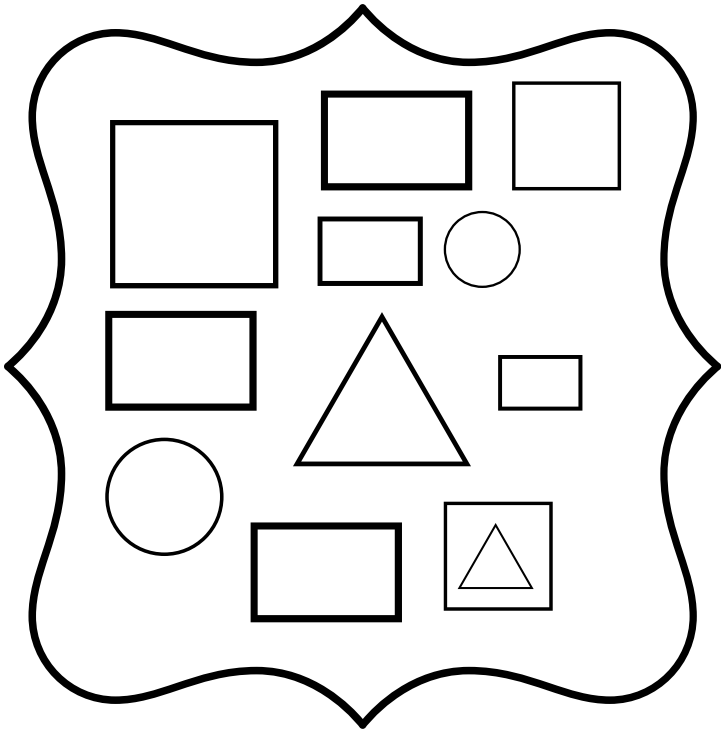

© 2020 https://shiningbrains.com/

Identifying and describing shapes

Grade 1 Geometry Worksheet

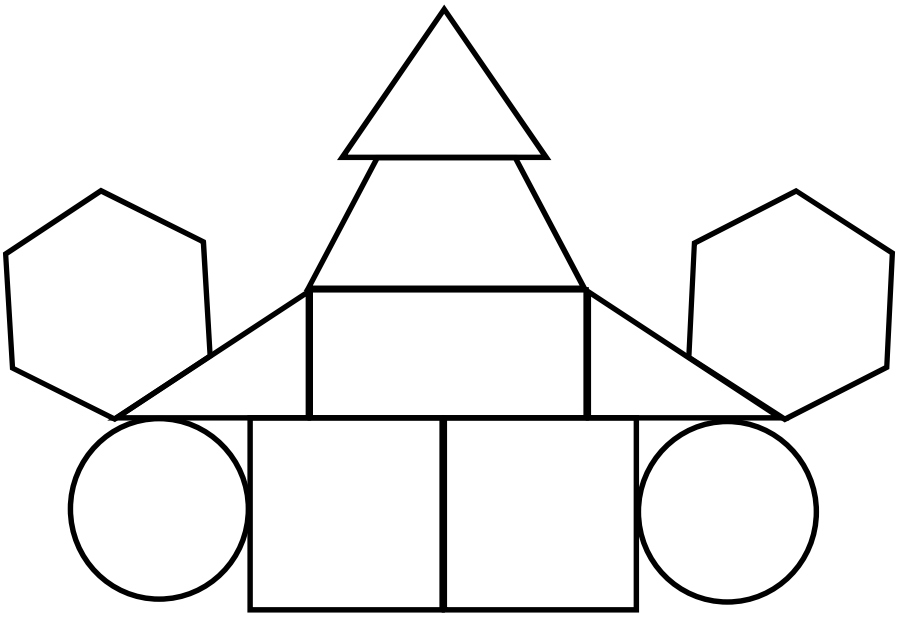

Color all the:

- circles **red**,
- squares **blue**,
- rectangles **green**,
- triangles **orange**,
- hexagons **brown**, and
- trapezoids **pink**.

Draw a line from each description to its matching shape:

1.) all 4 sides are the same length

2.) 2 equal short sides and 2 equal long sides

3.) 4 sides, but only 2 are equal

4.) 3 sides

5.) round

6.) 6 sides

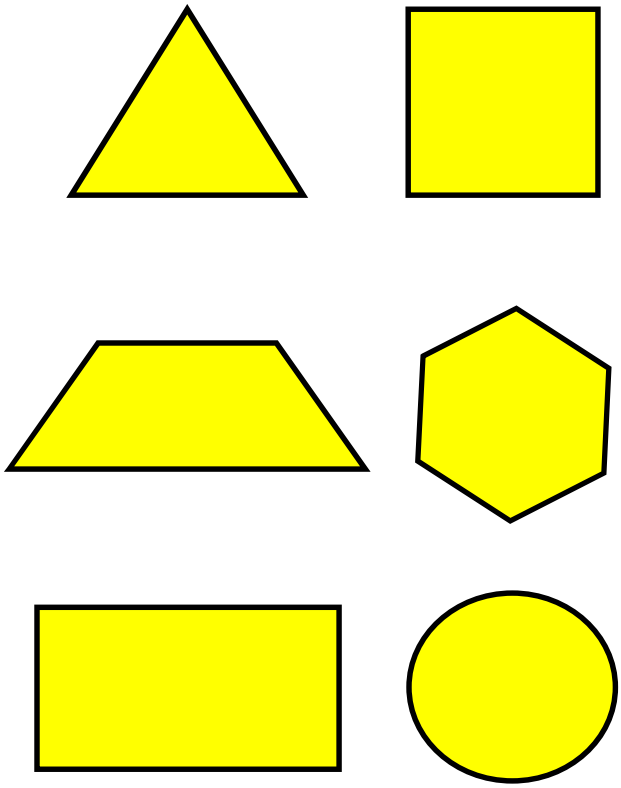

© www.k5learning.com

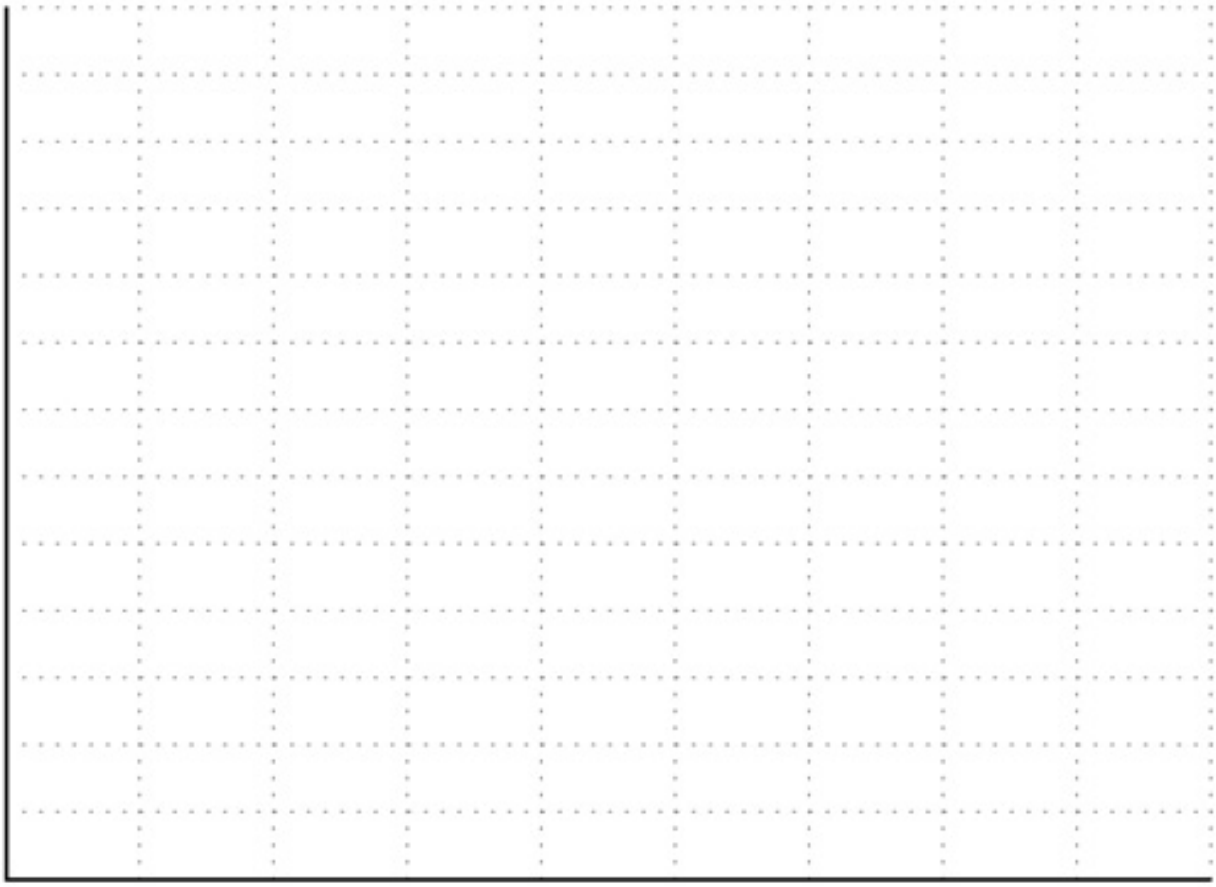

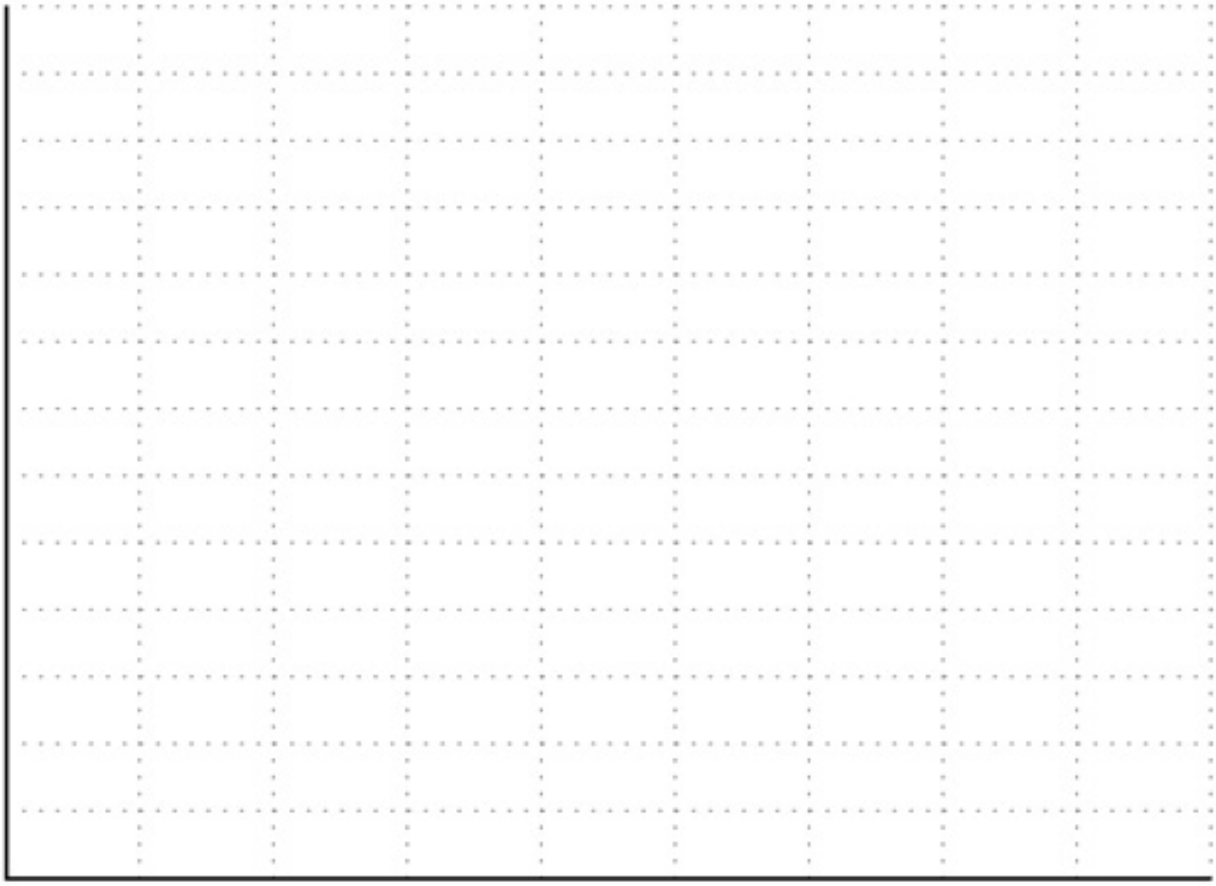

Body

Ears & Teeth

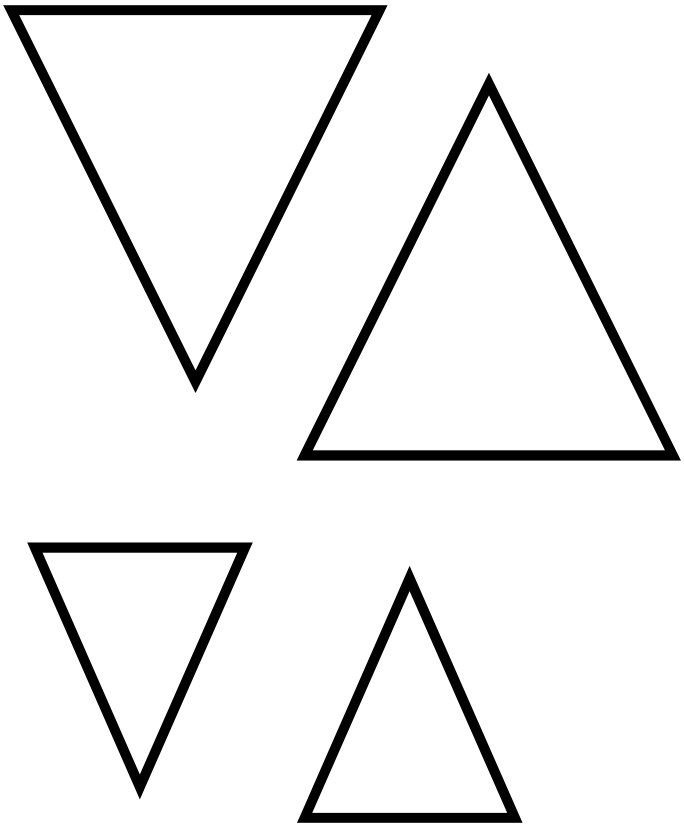

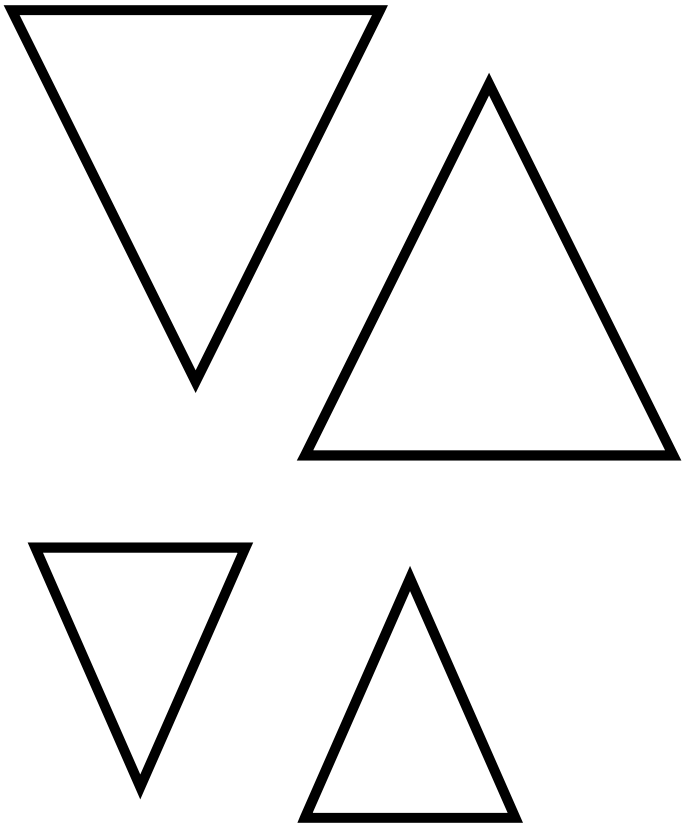

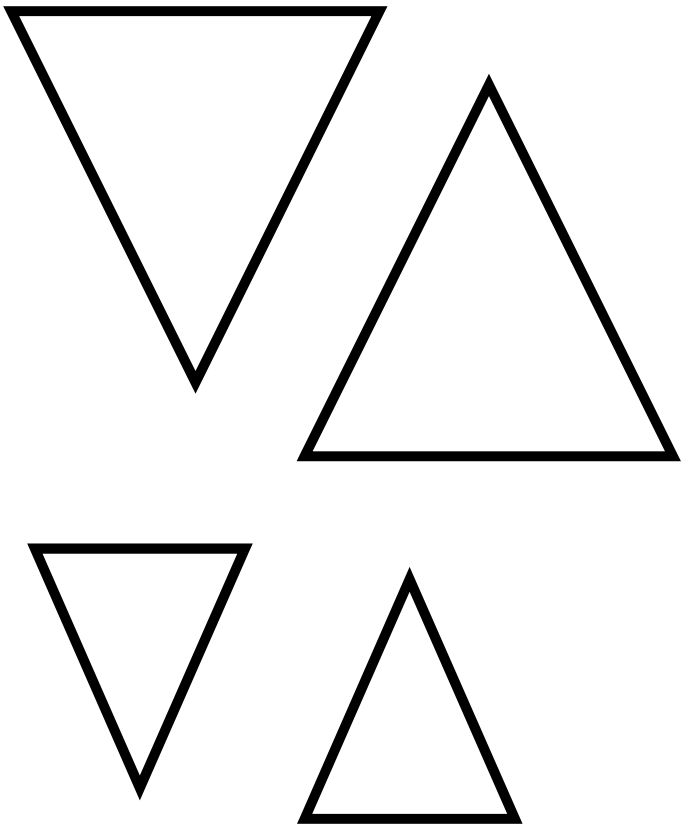

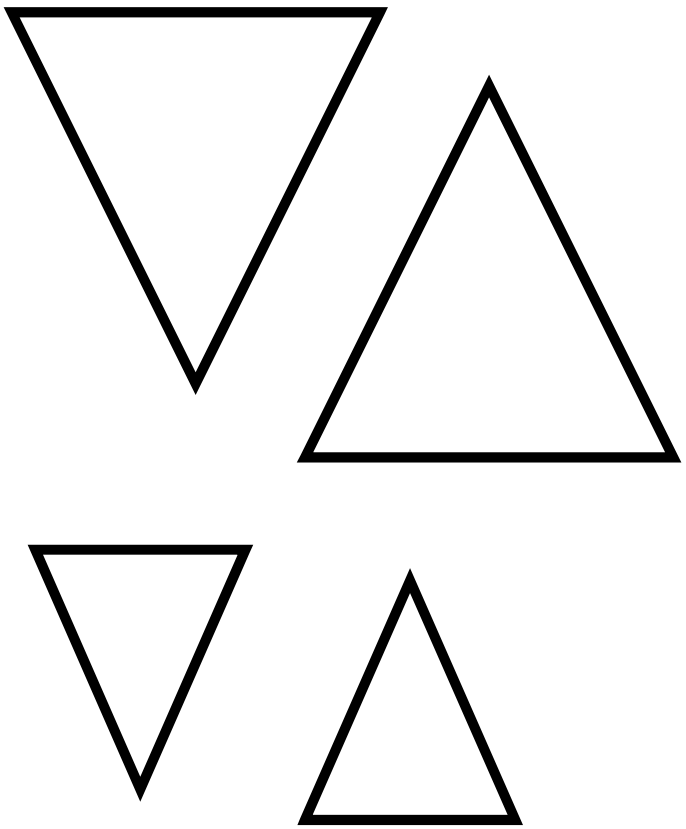

Mouth

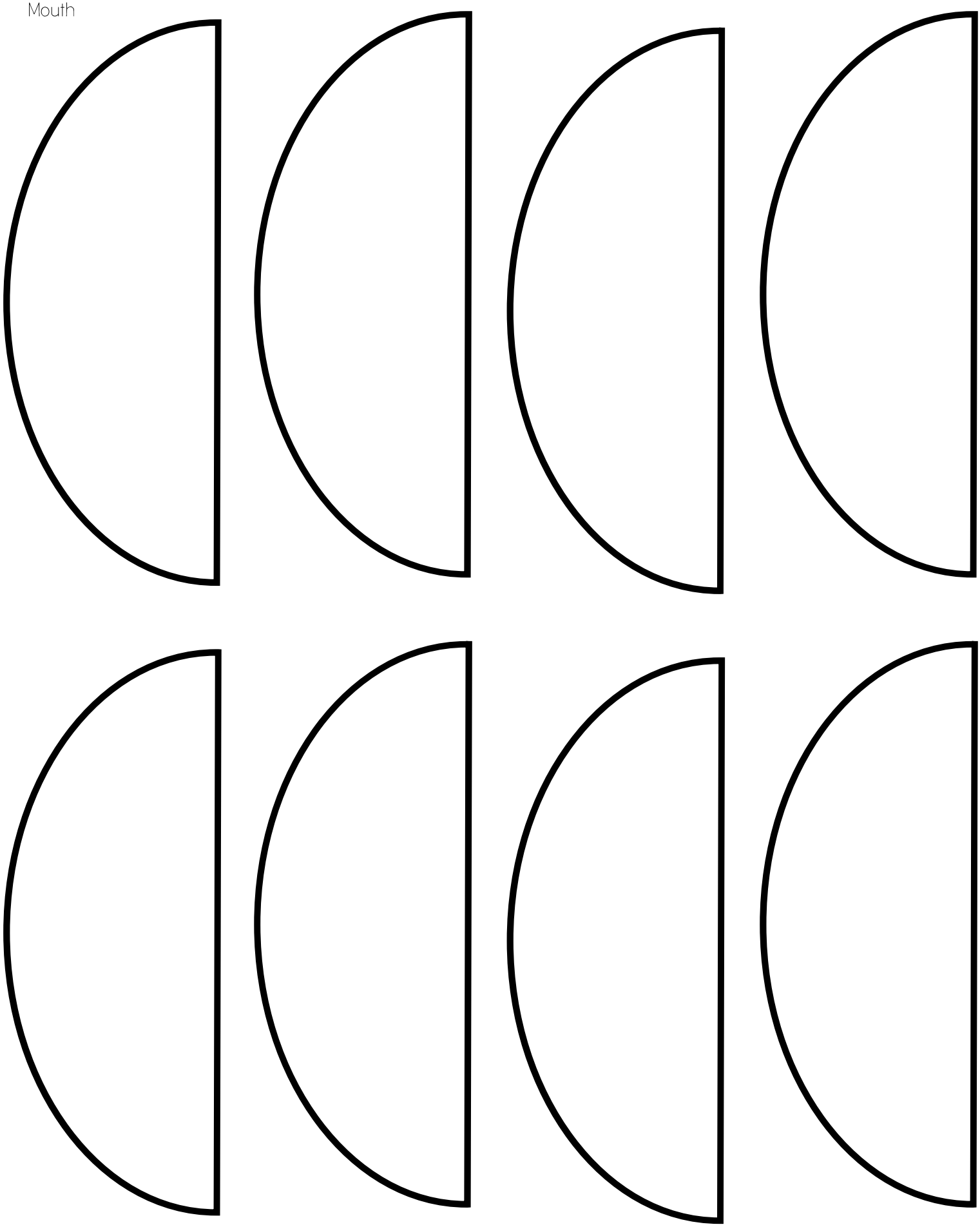

Eyes

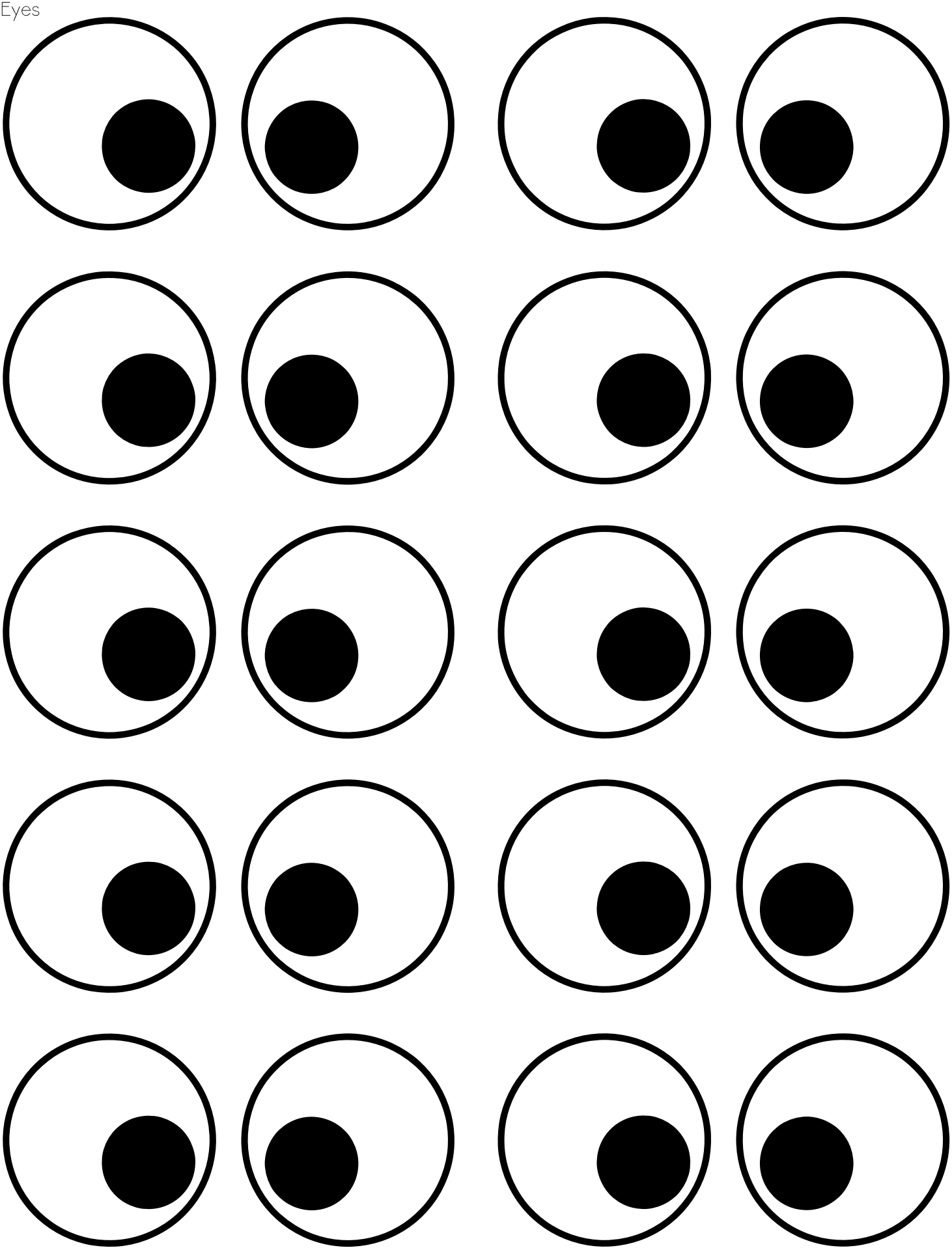

Nose

Hands & Feet

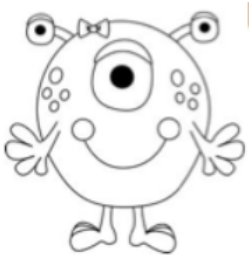

My Shape Monster

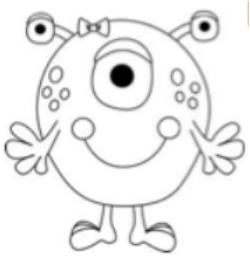

By _____

I used _____ rectangles

I used _____ triangles

I used _____ semi-circles

I used _____ circles

I used _____ ovals

I used _____ squares